Name Date

CHRISTMAS SQUARE ADDING PUZZLE 2B

Each picture below has a value shown in the boxes below.

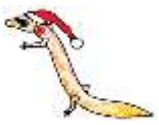 3

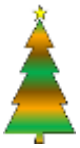 7

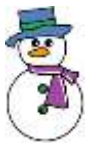 5

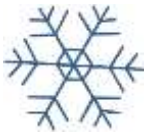 6

Work out the total of each horizontal and vertical line of the puzzle.

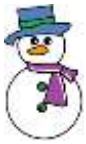	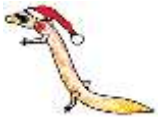	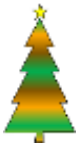	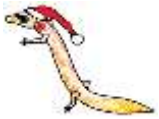	= 18
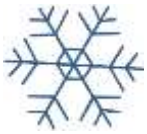	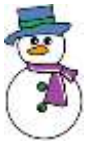	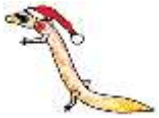	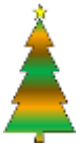	= _____
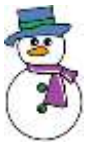	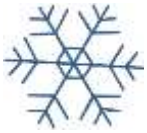	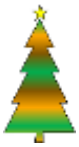	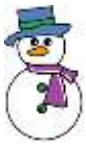	= _____
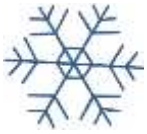	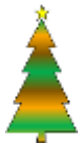	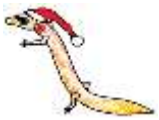	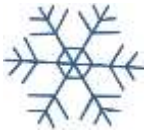	= _____

= _____ = _____ = _____ = _____

Name Date

CHRISTMAS SQUARE ADDING PUZZLE 2B ANSWERS

Each picture below has a value shown in the boxes below.

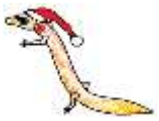 3

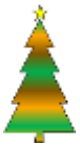 7

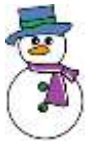 5

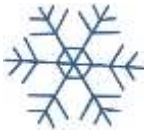 6

Work out the total of each horizontal and vertical line of the puzzle.

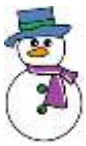	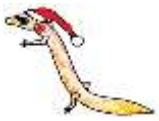	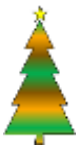	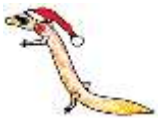	= 18
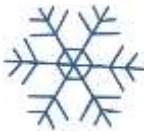	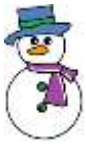	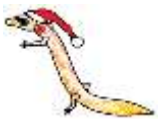	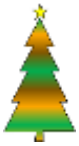	= 21
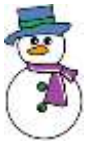	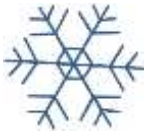	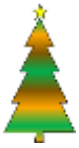	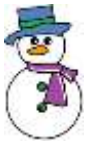	= 23
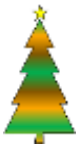	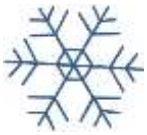	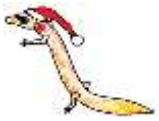	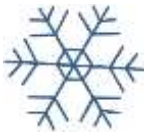	= 22
= 22	= 21	= 20	= 21	