Name Date

CHRISTMAS SQUARE ADDING PUZZLE 2D

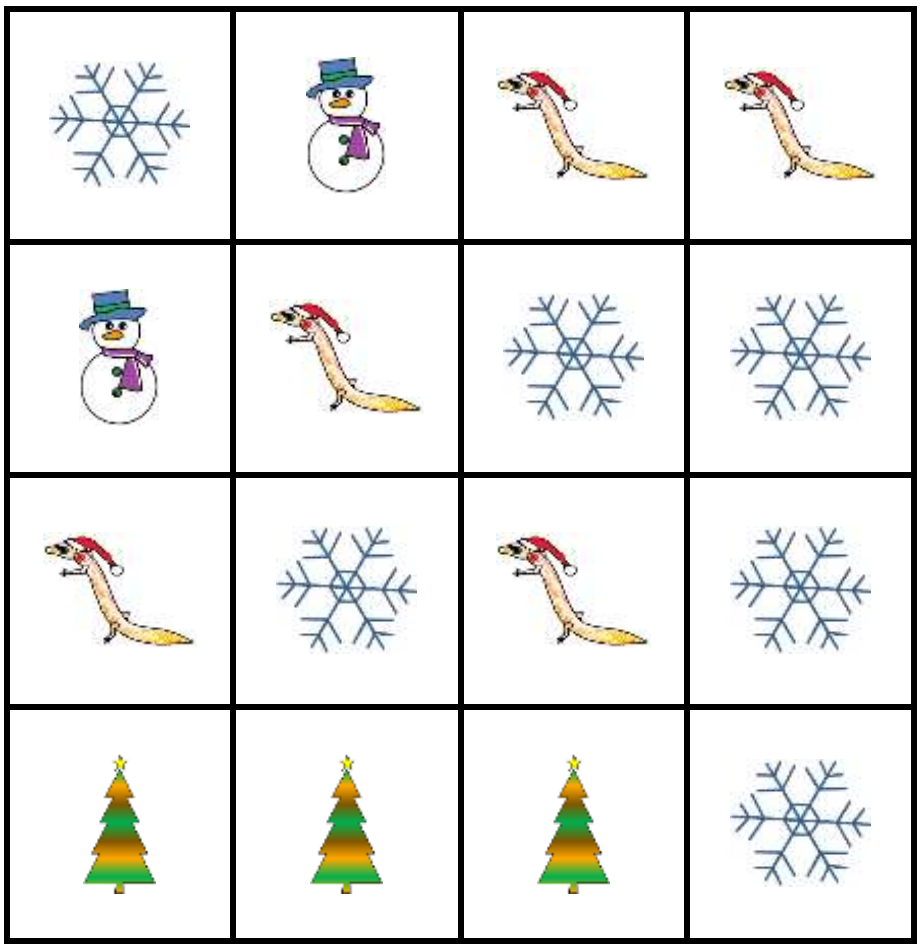

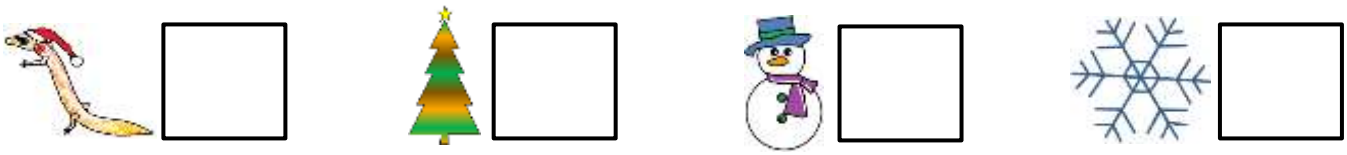

Each picture below is worth a *different* value from 1 to 4.

Use the totals in each row to work out the value of each of the pictures.

= 7

= 9

= 8

= 15

The values of each picture are:

Free Math sheets, Math games and Math help
MATH-SALAMANDERS.COM

Name Date

CHRISTMAS SQUARE ADDING PUZZLE 2D ANSWERS

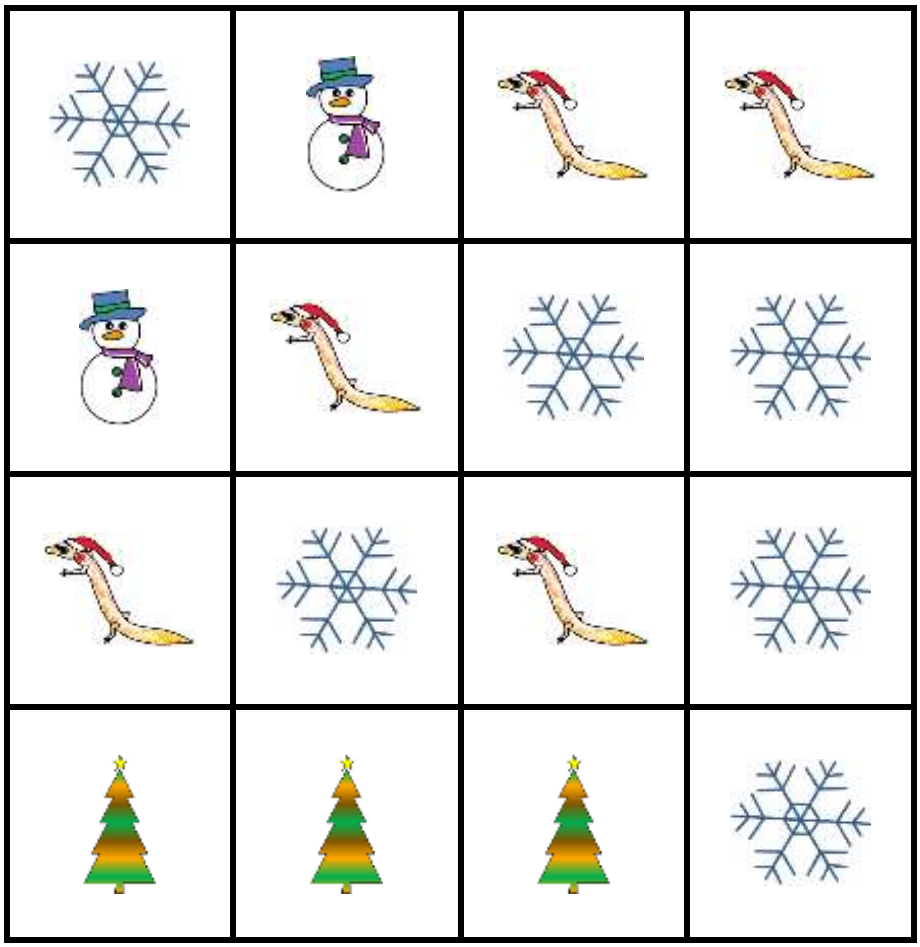

Each picture below is worth a *different* value from 1 to 4.

Use the totals in each row to work out the value of each of the pictures.

= 7

= 9

= 8

= 15

The values of each picture are:

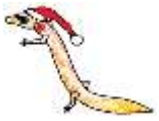 1

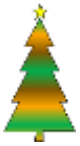 4

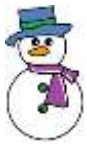 2

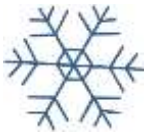 3

Free Math sheets, Math games and Math help
MATH-SALAMANDERS.COM