Name Date

CHRISTMAS SQUARE ADDING PUZZLE 4C

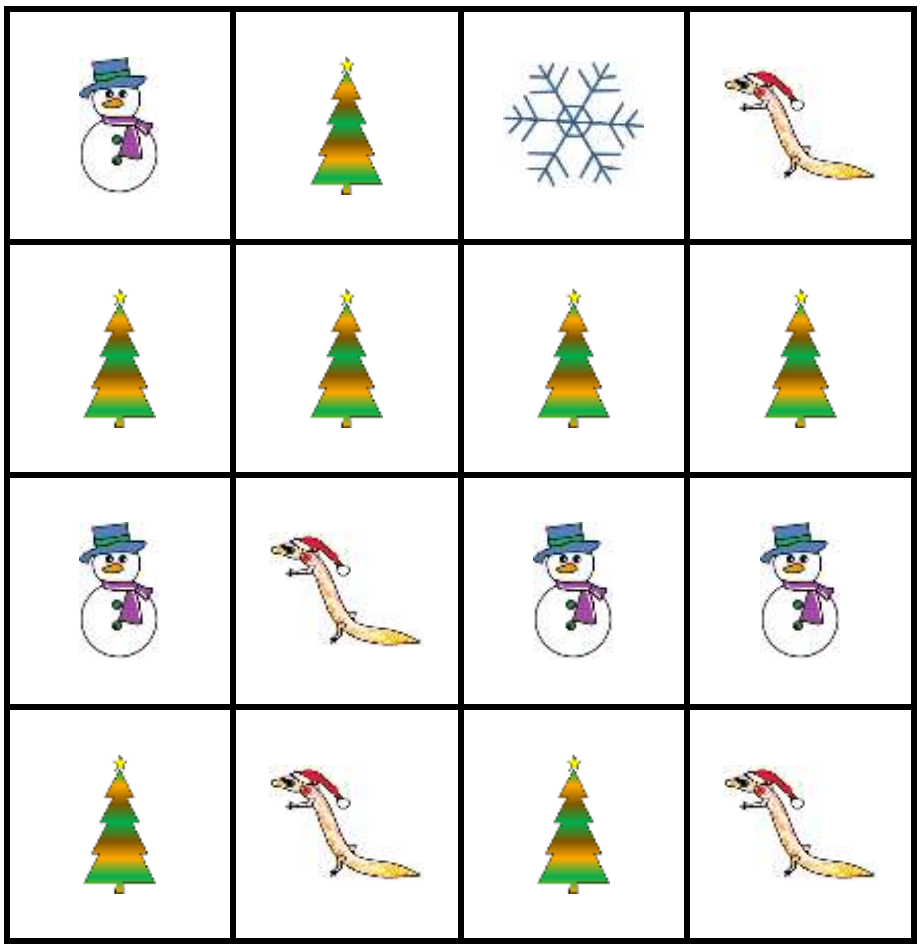

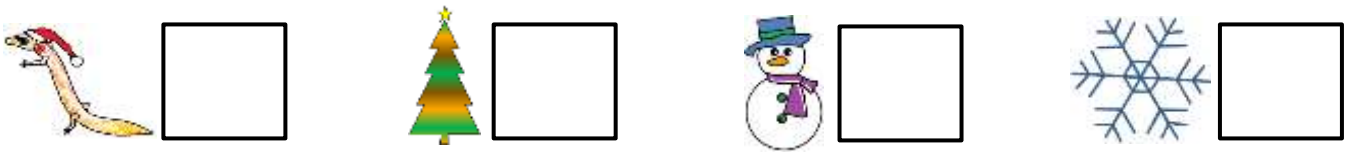

Each picture below is worth a *different* single-digit value.

Use the totals in each row to work out the value of each of the pictures.

= 25

= 36

= 16

= 32

The values of each picture are:

Name Date

CHRISTMAS SQUARE ADDING PUZZLE 4C

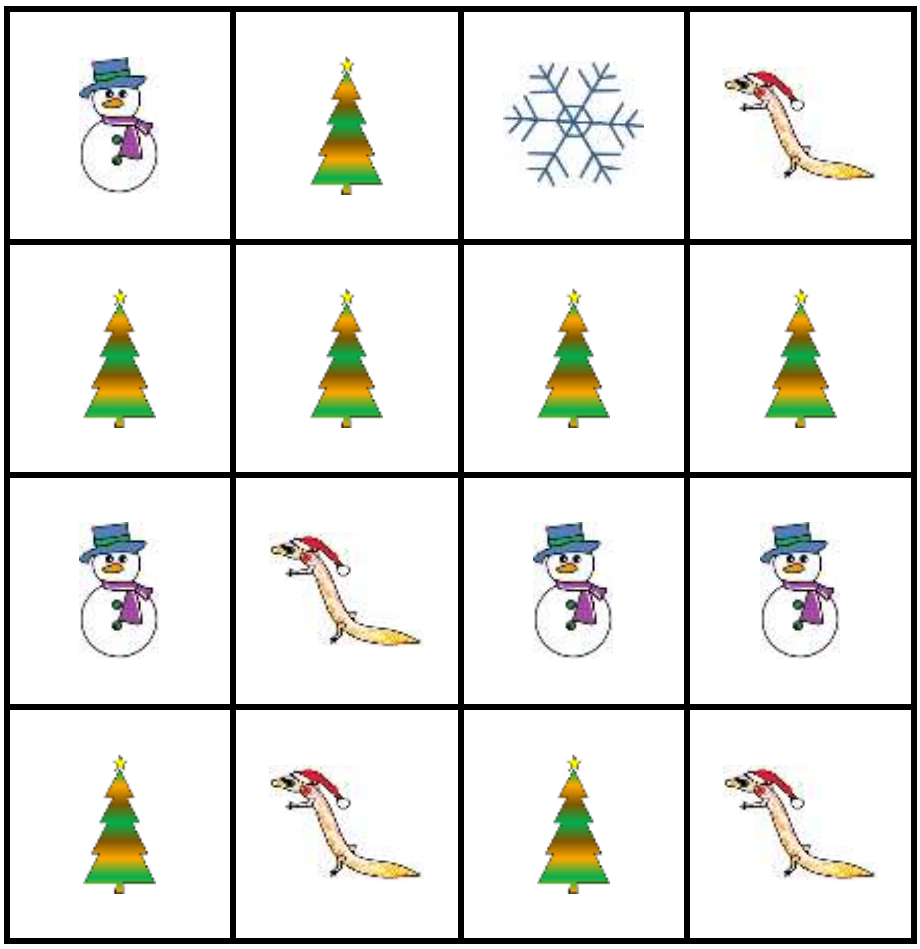

Each picture below is worth a *different* single-digit value.

Use the totals in each row to work out the value of each of the pictures.

= 25

= 36

= 16

= 32

The values of each picture are:

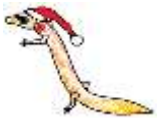 7

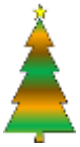 9

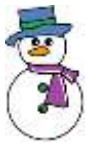 3

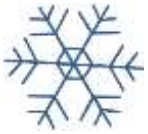 6