Name Date

CHRISTMAS SQUARE ADDING PUZZLE 5B

Each picture below has a value shown in the box beside it.

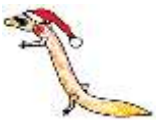 2 ¼ 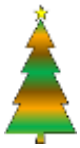 1 ½ 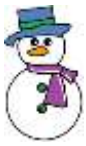 1 ¾ 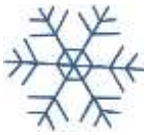 3 ½

Work out the total of each horizontal and vertical line of the puzzle.

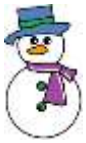	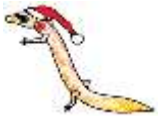	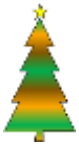	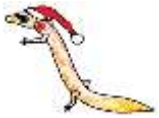	= 9
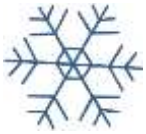	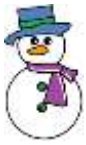	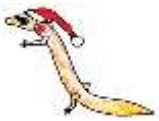	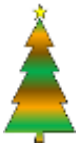	= _____
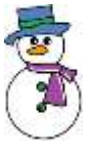	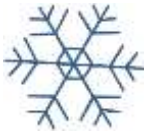	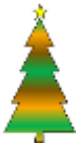	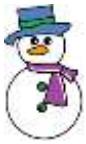	= _____
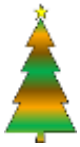	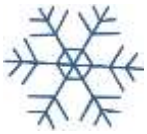	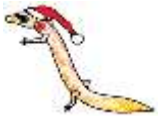	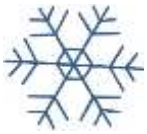	= _____

= _____ = _____ = _____ = _____

Name Date

CHRISTMAS SQUARE ADDING PUZZLE 5B ANSWERS

Each picture below has a value shown in the box beside it.

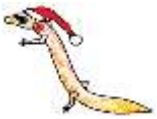 2 ¼ 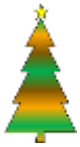 1 ½ 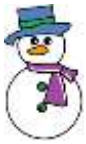 1 ¾ 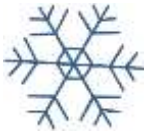 3 ½

Work out the total of each horizontal and vertical line of the puzzle.

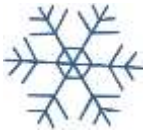	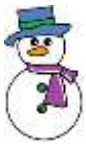	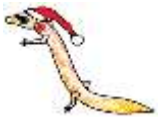	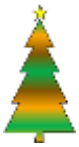	= 9
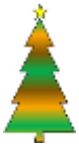	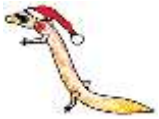	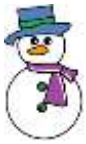	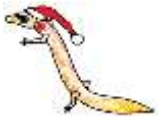	= 7 ¾
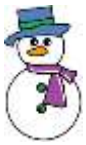	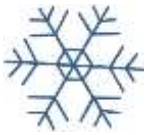	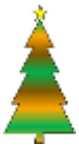	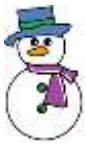	= 8 ½
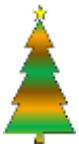	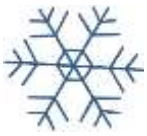	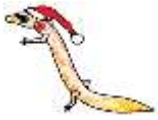	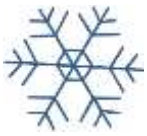	= 10 ¾

= 8 ¼ = 11 = 7 ¾ = 9