Name Date

CHRISTMAS SQUARE ADDING PUZZLE 5D

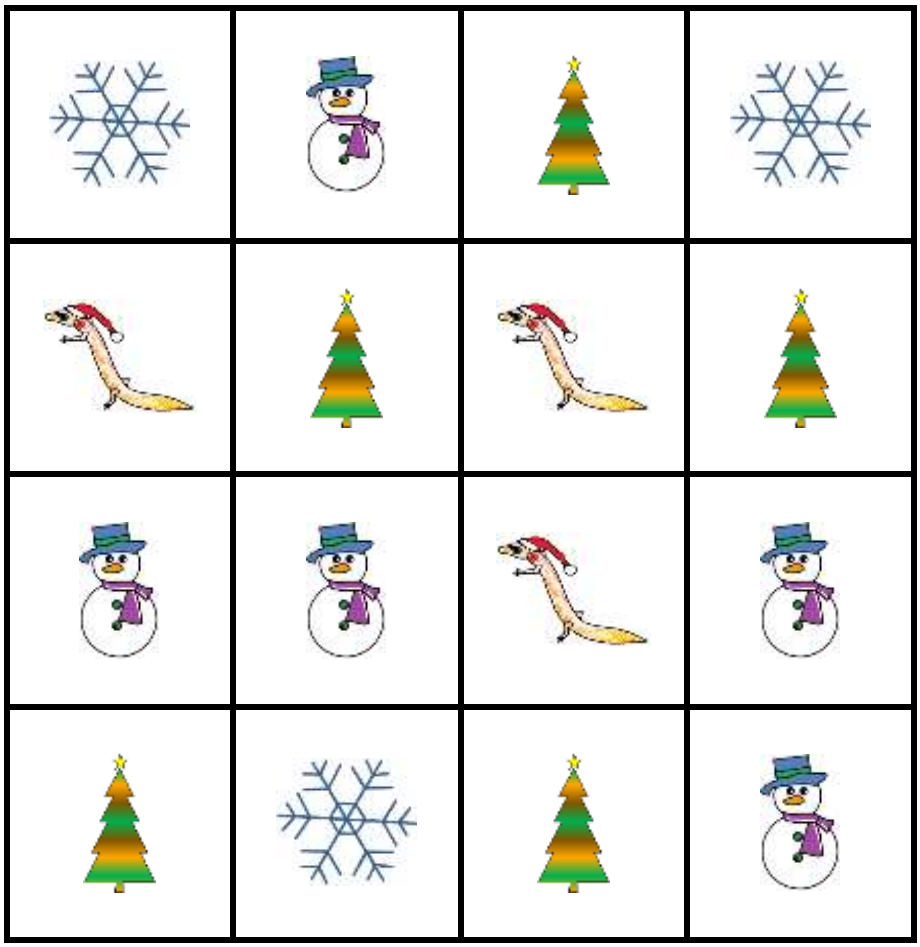

Each picture below is worth a *different* **multiple of one-half** greater than 0 but less than 4.

Use the totals in each row to work out the value of each of the pictures.

= 10

= 7

= 12 ½

= 9

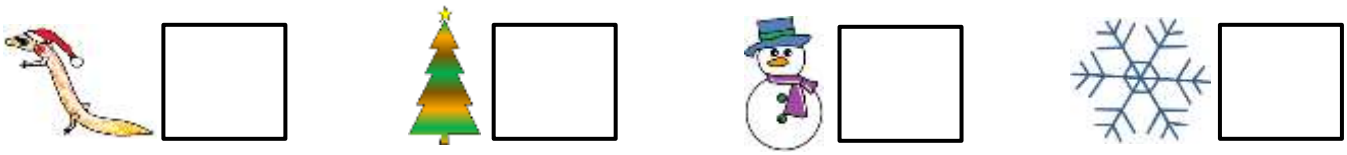

The values of each picture are:

Name Date

CHRISTMAS SQUARE ADDING PUZZLE 5D ANSWERS

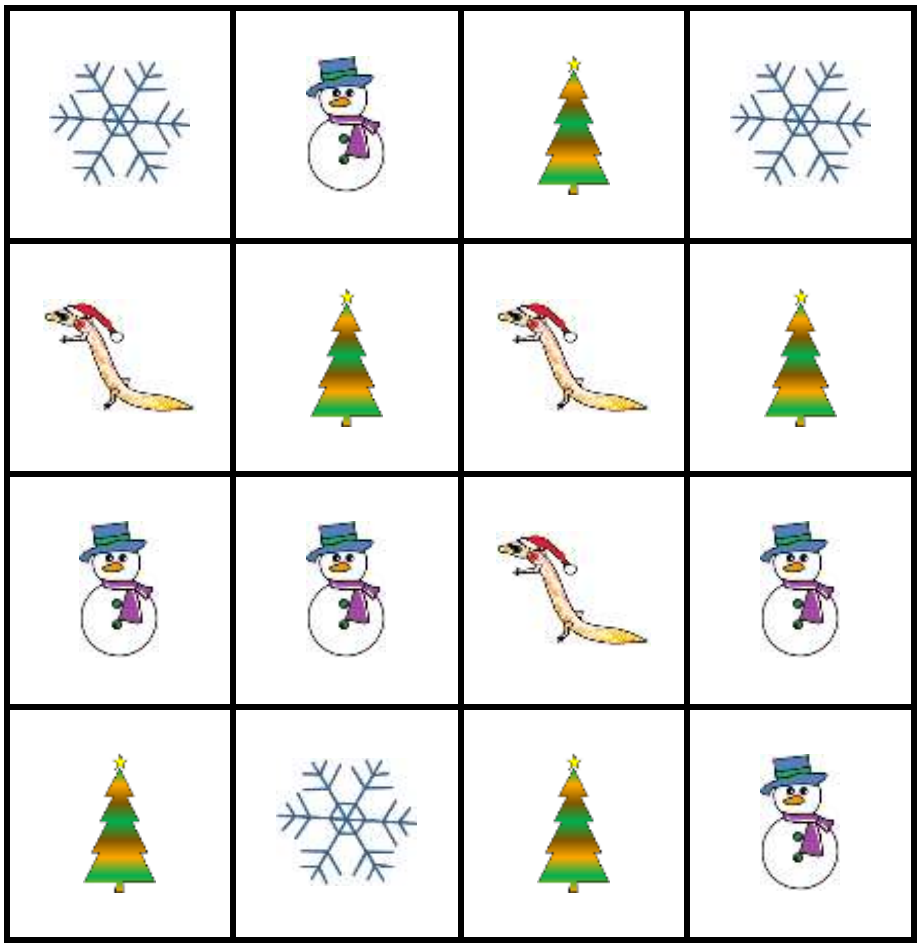

Each picture below is worth a *different* **multiple of one-half** greater than 0 but less than 4.

Use the totals in each row to work out the value of each of the pictures.

= 10

= 7

= 12 ½

= 9

The values of each picture are:

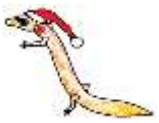 2

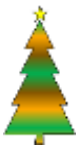 1½

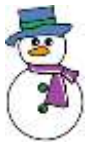 3½

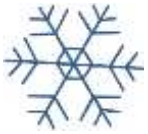 2½