Name Date

COUNT THE SIDES AND CORNERS 1

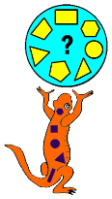

Count the **sides** and **corners** of each shape.

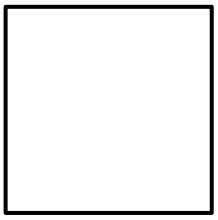 Number of sides: ____ Number of corners: ____	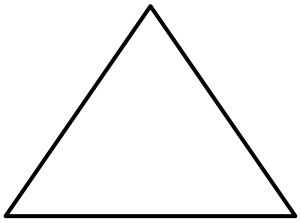 Number of sides: ____ Number of corners: ____	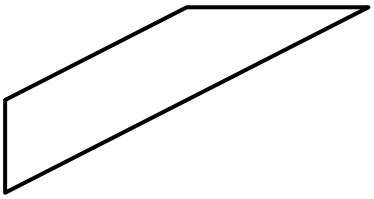 Number of sides: ____ Number of corners: ____
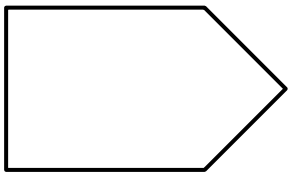 Number of sides: ____ Number of corners: ____	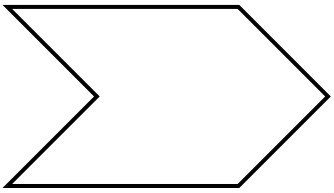 Number of sides: ____ Number of corners: ____	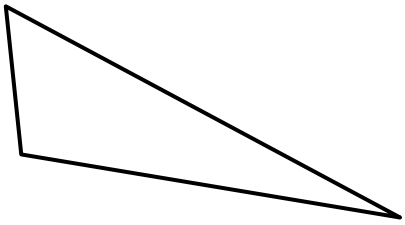 Number of sides: ____ Number of corners: ____
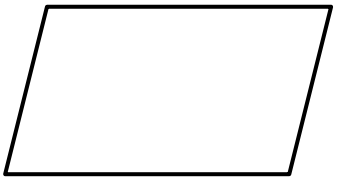 Number of sides: ____ Number of corners: ____	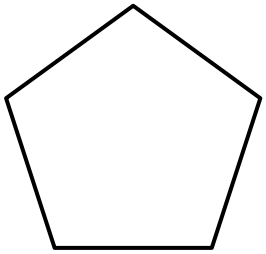 Number of sides: ____ Number of corners: ____	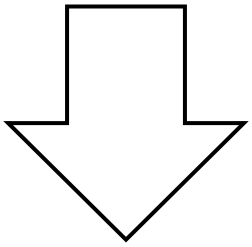 Number of sides: ____ Number of corners: ____

Free Math sheets, Math games and Math help
MATH-SALAMANDERS.COM

Name Date

COUNT THE SIDES AND CORNERS 1 ANSWERS

Count the **sides** and **corners** of each shape.

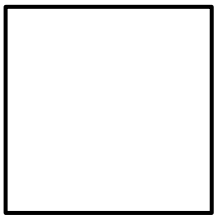 Number of sides: 4 Number of corners: 4	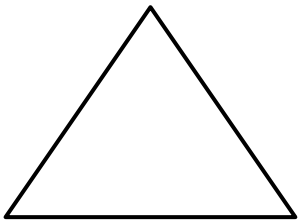 Number of sides: 3 Number of corners: 3	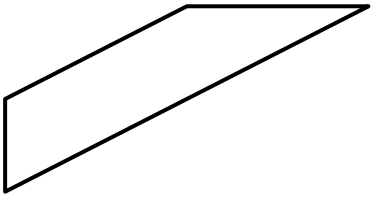 Number of sides: 4 Number of corners: 4
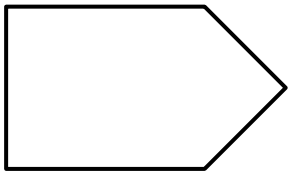 Number of sides: 5 Number of corners: 5	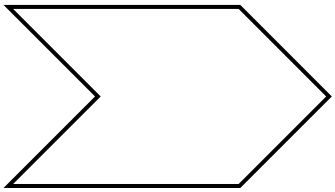 Number of sides: 6 Number of corners: 6	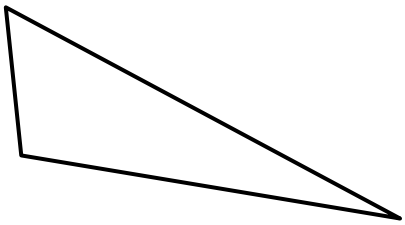 Number of sides: 3 Number of corners: 3
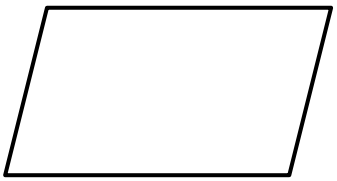 Number of sides: 4 Number of corners: 4	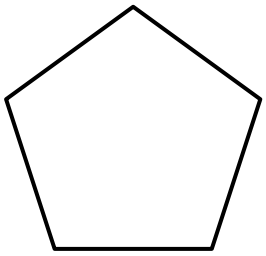 Number of sides: 5 Number of corners: 5	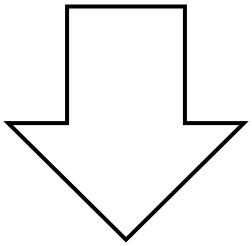 Number of sides: 7 Number of corners: 7

Free Math sheets, Math games and Math help
MATH-SALAMANDERS.COM