Name Date

COUNT THE CORNERS 1

Number the corners on each of the shapes and write down the total.

The first one has been done for you.

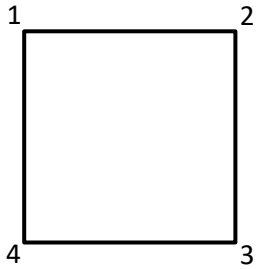 Number of corners: 4	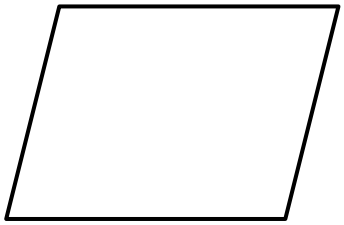 Number of corners: ____	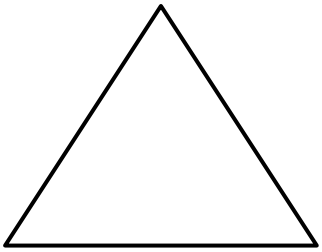 Number of corners: ____
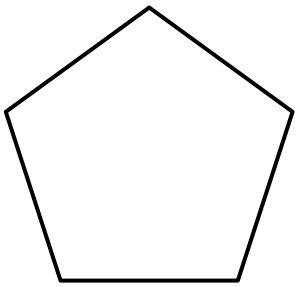 Number of corners: ____	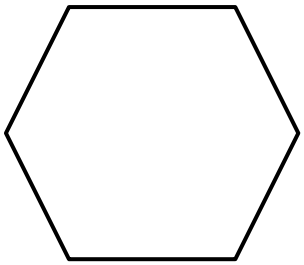 Number of corners: ____	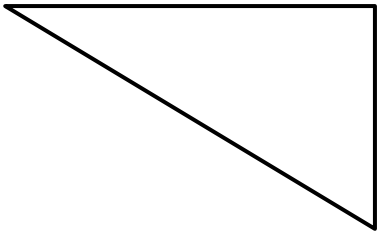 Number of corners: ____
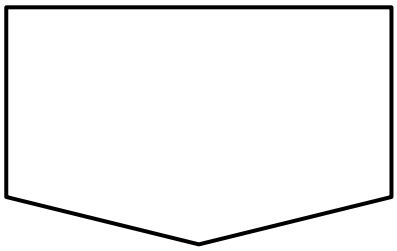 Number of corners: ____	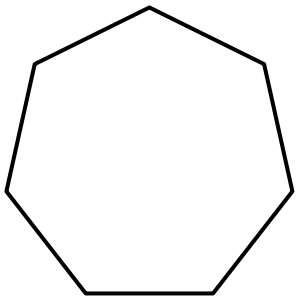 Number of corners: ____	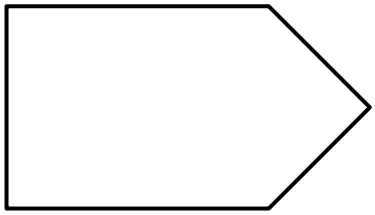 Number of corners: ____

Free Math sheets, Math games and Math help
MATH-SALAMANDERS.COM

Name Date

COUNT THE CORNERS 1 ANSWERS

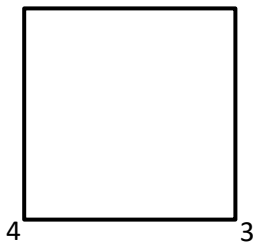 Number of corners: 4	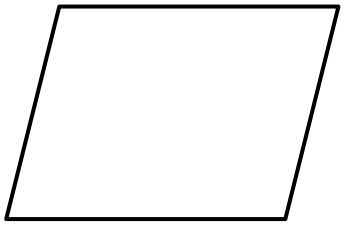 Number of corners: 4	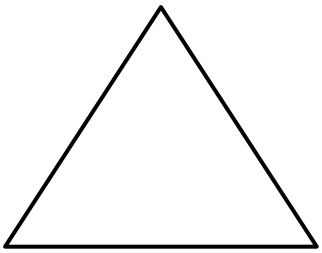 Number of corners: 3
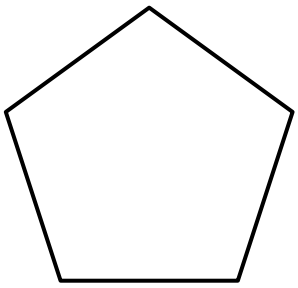 Number of corners: 5	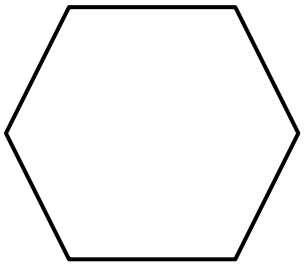 Number of corners: 6	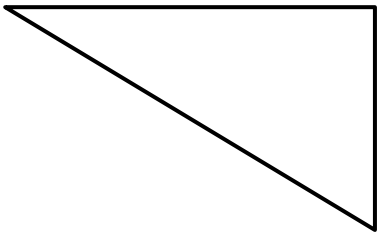 Number of corners: 3
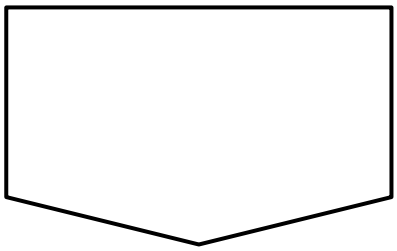 Number of corners: 5	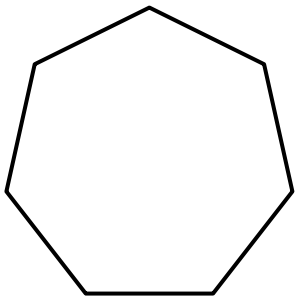 Number of corners: 7	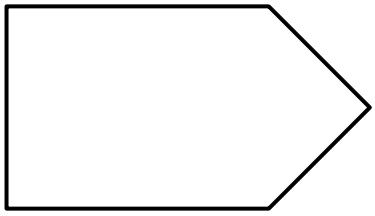 Number of corners: 5

Free Math sheets, Math games and Math help
MATH-SALAMANDERS.COM