Name Date

COUNT THE SIDES 1

Number the sides on each of the shapes and write down the total.

The first one has been done for you.

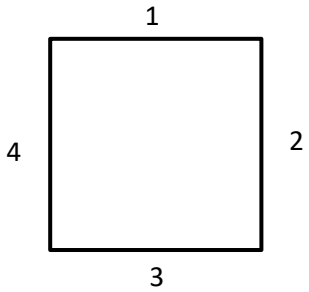 Number of sides: 4	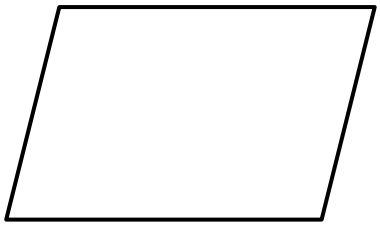 Number of sides: ____	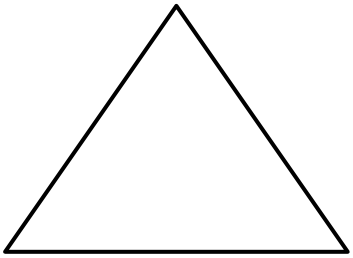 Number of sides: ____
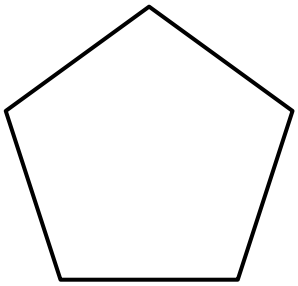 Number of sides: ____	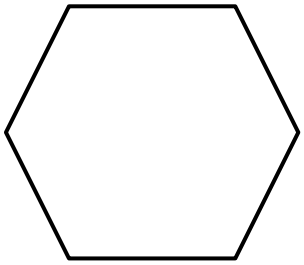 Number of sides: ____	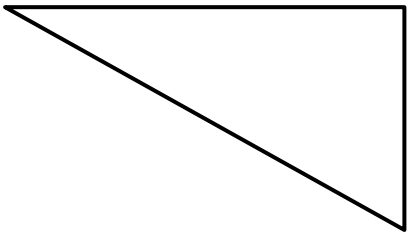 Number of sides: ____
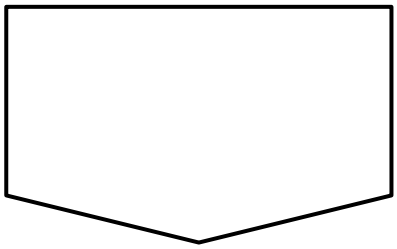 Number of sides: ____	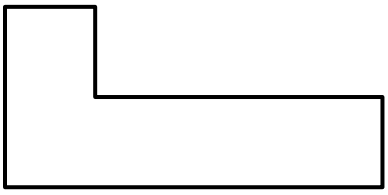 Number of sides: ____	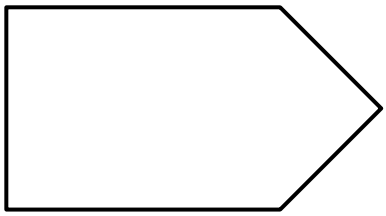 Number of sides: ____

Name Date

COUNT THE SIDES 1 ANSWERS

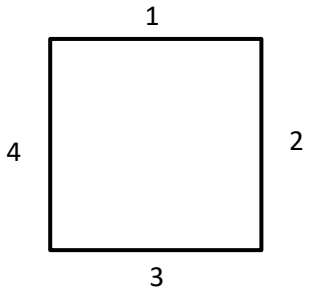 Number of sides: 4	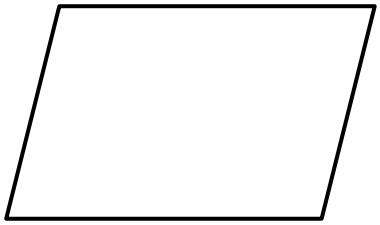 Number of sides: 4	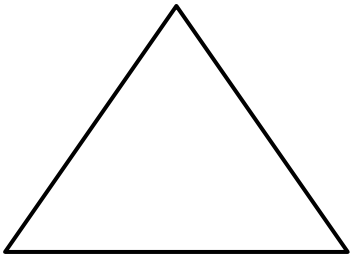 Number of sides: 3
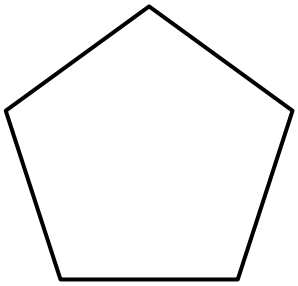 Number of sides: 5	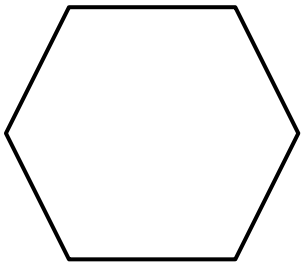 Number of sides: 6	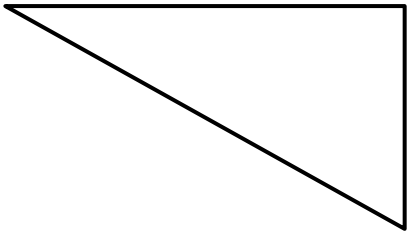 Number of sides: 3
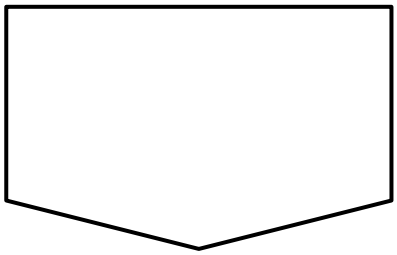 Number of sides: 5	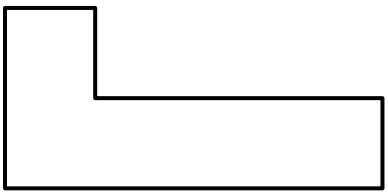 Number of sides: 6	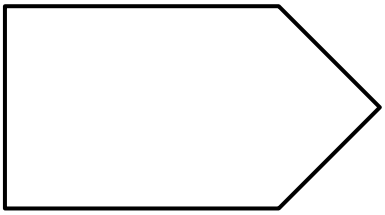 Number of sides: 5

Free Math sheets, Math games and Math help
MATH-SALAMANDERS.COM