Name Date

SUBTRACTION PROBLEMS UP TO 100 SHEET 4A

Captain Salamander, Newton and Sally went on a bug hunt.

Here is what they found.

Captain	37	67	45
Newton	52	35	86
Sally	78	54	53

Use the table above to answer the questions (no regrouping needed).

		WORKING OUT
1)	How many more did Sally find than Newton? Answer _____	
2)	How many more did Newton see than the Captain? Answer _____	
3)	How many fewer Sally find than the Captain? Answer _____	
4)	How many fewer did Sally find than Newton? Answer _____	

Name Date

SUBTRACTION PROBLEMS UP TO 100
SHEET 4A ANSWERS

Captain	37	67	45
Newton	52	35	86
Sally	78	54	53

Use the table above to answer the questions (no regrouping needed).

		WORKING OUT
1)	How many more did Sally find than Newton? Answer 26	78 – 52 = 26
2)	How many more did Newton see than the Captain? Answer 41	86 – 45 = 41
3)	How many fewer Sally find than the Captain? Answer 13	67 – 54 = 13
4)	How many fewer did Sally find than Newton? Answer 33	86 – 53 = 33

Free Math sheets, Math games and Math help
MATH-SALAMANDERS.COM