Name Date

SUBTRACTION PROBLEMS UP TO 100 SHEET 4B

Captain Salamander, Newton and Sally went on a bug hunt.

Here is what they found.

Captain	37	63	45
Newton	55	35	82
Sally	71	54	59

Use the table above to answer the questions.

		WORKING OUT
1)	How many more did Sally find than Newton? Answer _____	
2)	How many more did Newton see than the Captain? Answer _____	
3)	How many fewer Sally find than the Captain? Answer _____	
4)	How many fewer did Sally find than Newton? Answer _____	

Name Date

SUBTRACTION PROBLEMS UP TO 100
SHEET 4B ANSWERS

Captain	37	63	45
Newton	55	35	82
Sally	71	54	59

		WORKING OUT
1)	How many more did Sally find than Newton? Answer 16	71 – 55 = 16
2)	How many more did Newton see than the Captain? Answer 38	82 – 45 = 37
3)	How many fewer Sally find than the Captain? Answer 9	63 – 54 = 9
4)	How many fewer did Sally find than Newton? Answer 23	82 – 59 = 23

Free Math sheets, Math games and Math help
MATH-SALAMANDERS.COM