Name Date

A-MAZING PUZZLE 3

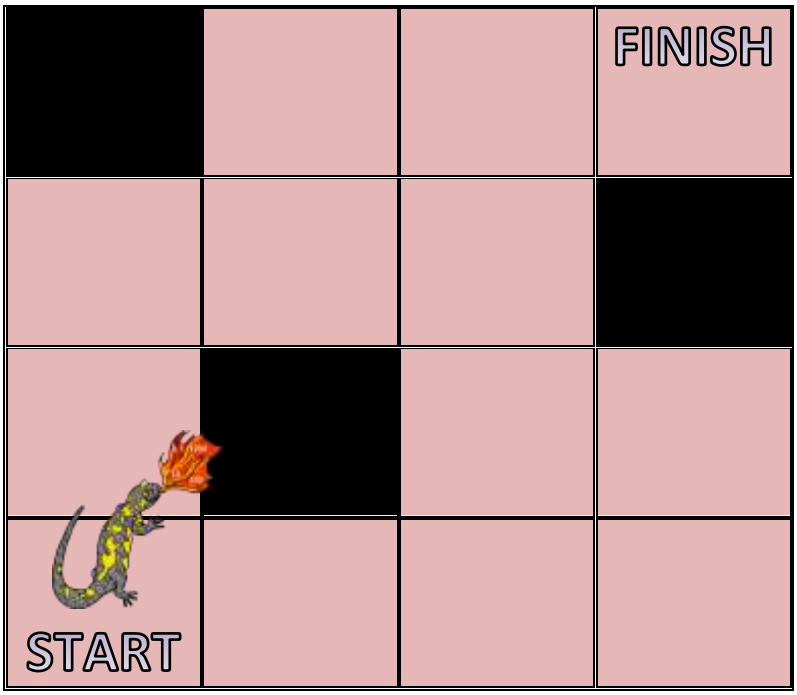

Flame Salamander is stuck in a maze. She has to find her way from the start to the finish. She is allowed to go **up, right** or **left** each turn.

She is not allowed to walk over the same square more than once.

She could go up, up, right, up, right, right to get out.

What other ways could she get out?

There are 6 possibilities - how many can you find?

Name Date

A-MAZING PUZZLE 3 ANSWERS

Flame Salamander is stuck in a maze. She has to find her way from the start to the finish. She is allowed to go **up, right** or **left** each turn.

She is not allowed to walk over the same square more than once.

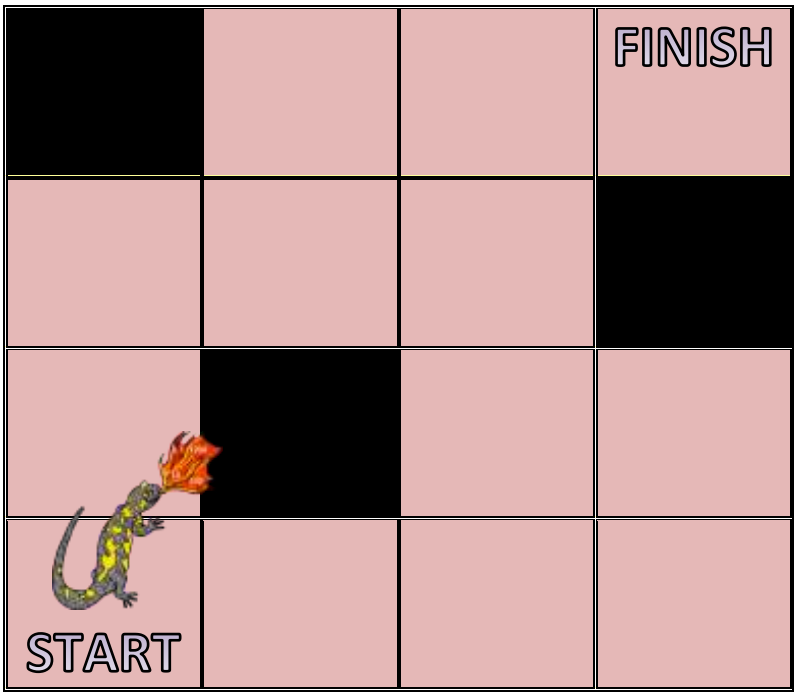

There are 6 different possibilities.

1)	up	up	right	up	right	right				
2)	up	up	right	right	up	right				
3)	right	right	up	up	up	right				
4)	right	right	up	up	left	up	right	right		
5)	right	right	right	up	left	up	up	right		
6)	right	right	right	up	left	up	left	up	right	right

Free Math Sheets, Math Games and Math Help
MATH-SALAMANDERS.COM