Name Date

AREA OF RECTILINEAR SHAPES SHEET 3

Work out the area of the following shapes (not to scale):

1)

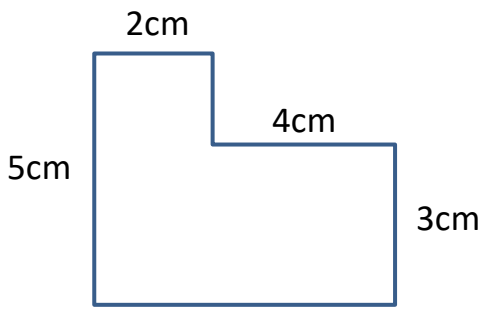

Area = _____ cm^2

2)

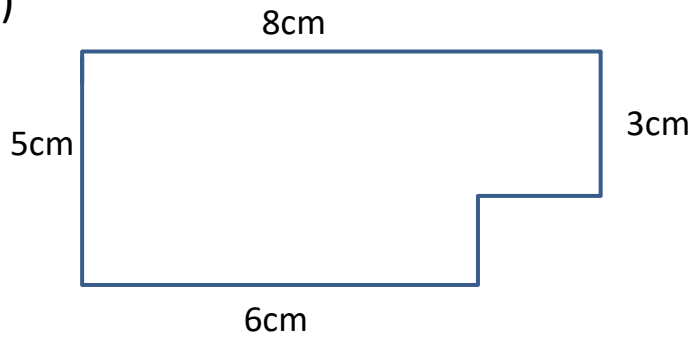

Area = _____ cm^2

3)

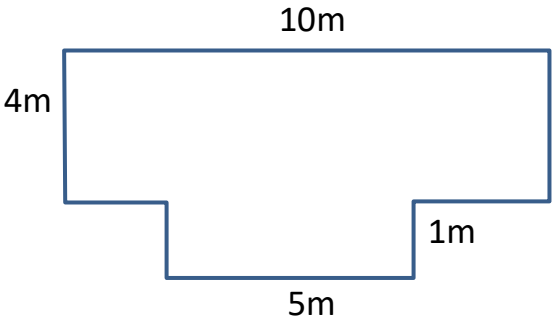

Area = _____

4)

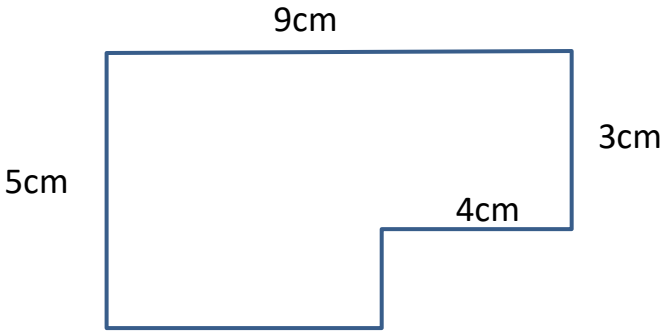

Area = _____

5)

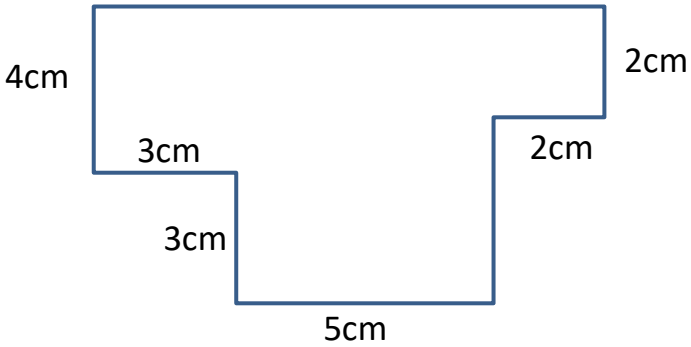

Area = _____

6)

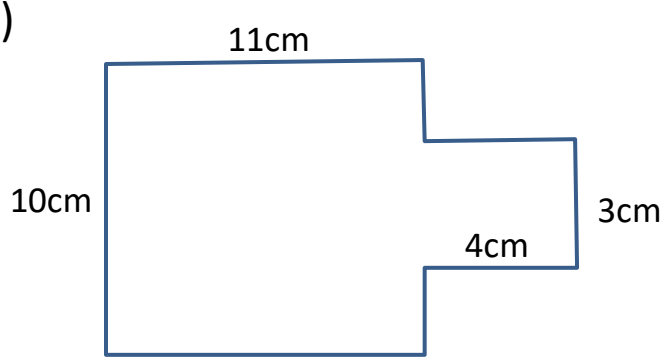

Area = _____

Free Math sheets, Math games and Math help
MATH-SALAMANDERS.COM

Name Date

AREA OF RECTILINEAR SHAPES SHEET 3 ANSWERS

Work out the area of the following shapes (not to scale):

1)

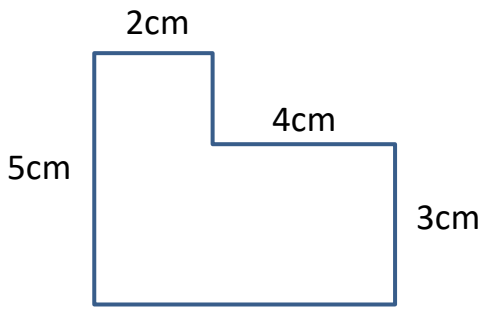

Area = 10 + 12 = 22 cm^2

2)

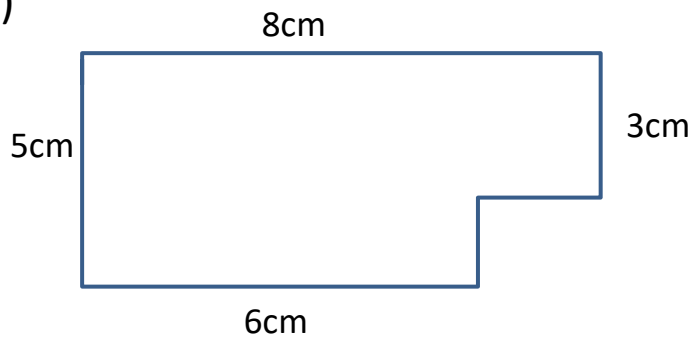

Area = 30 + 6 = 36 cm^2

3)

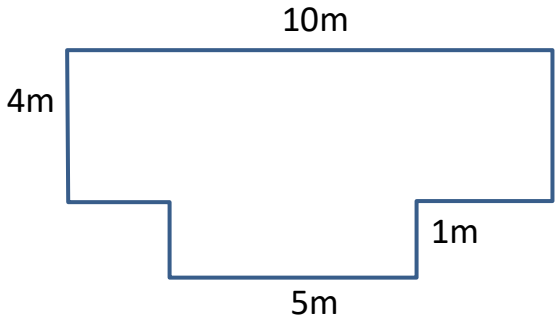

Area = 40 + 5 = 45 cm^2

4)

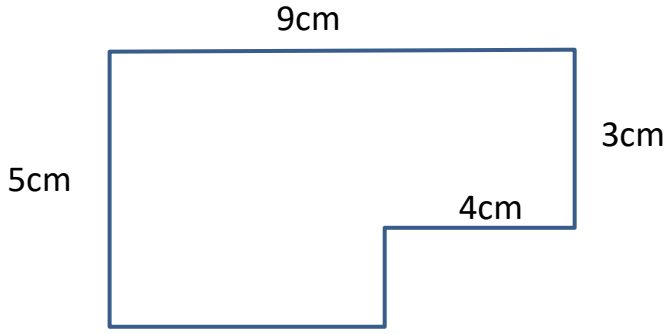

Area = 25 + 12 = 37 cm^2

5)

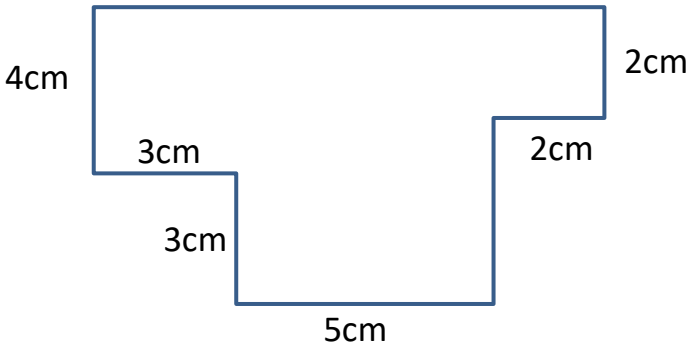

Area = 12 + 35 + 4 = 51 cm^2

6)

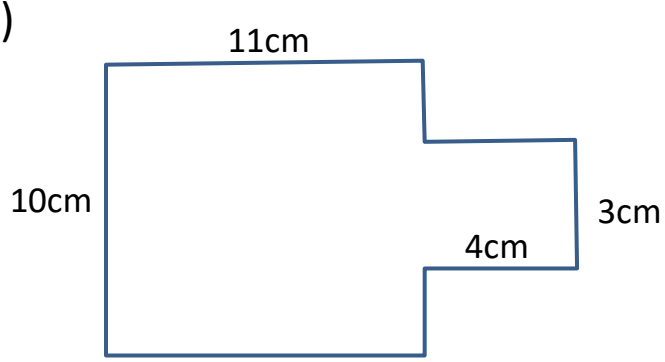

Area = 110 + 12 = 122 cm^2

Free Math sheets, Math games and Math help
MATH-SALAMANDERS.COM