Name Date

PERIMETER OF 2D SHAPES 4

Work out the perimeter of these shapes. They are not to scale.

1)

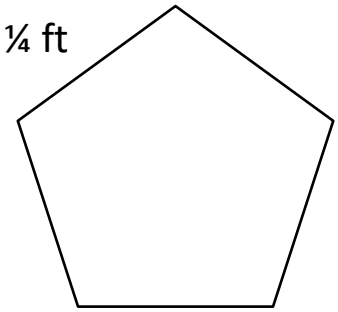

Perimeter = _____ ft

2)

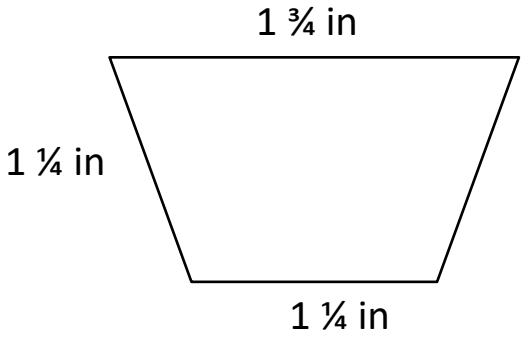

Perimeter = _____ in

3)

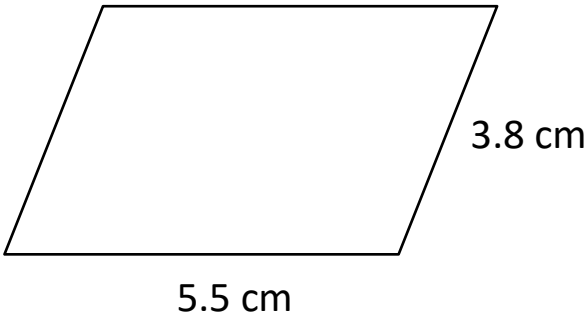

Perimeter = _____ cm

4)

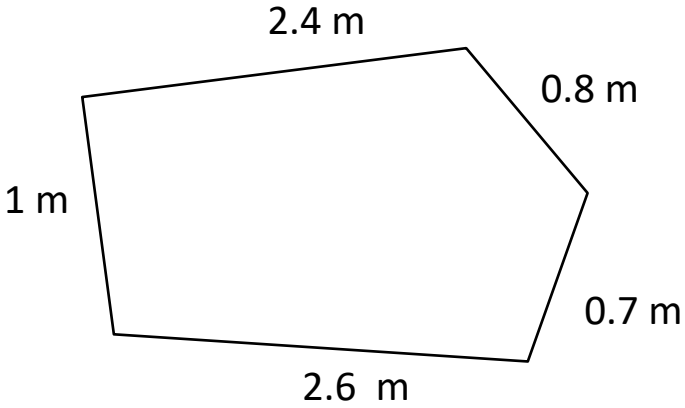

Perimeter = _____ m

5)

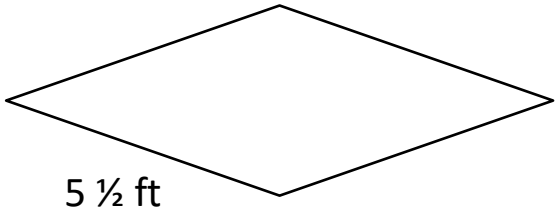

Perimeter = _____ ft

6)

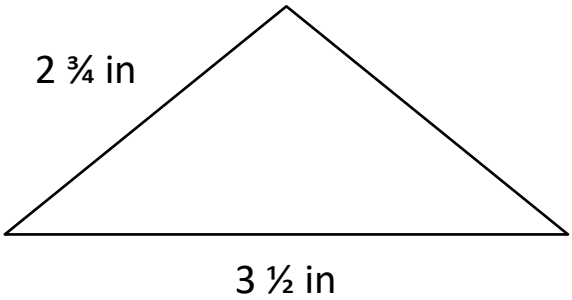

Perimeter = _____ in

Free Math sheets, Math games and Math help
MATH-SALAMANDERS.COM

Name Date

PERIMETER OF 2D SHAPES 4 ANSWERS

1)

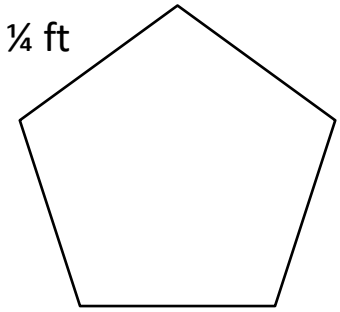

Perimeter = 1 ¼ ft

2)

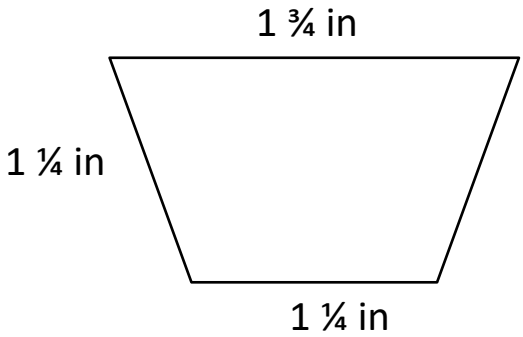

Perimeter = 5 ½ in

3)

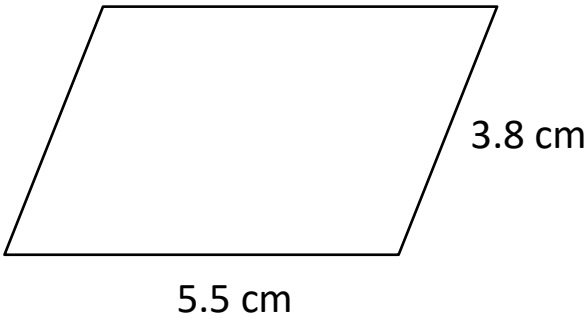

Perimeter = 18.6 cm

4)

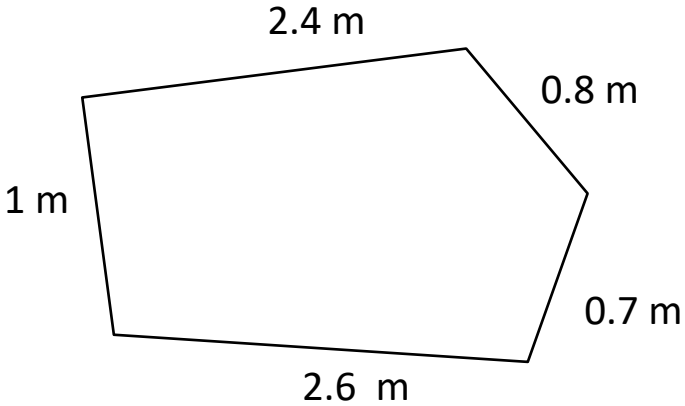

Perimeter = 7.5 m

5)

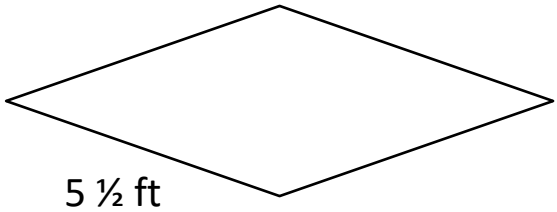

Perimeter = 22 ft

6)

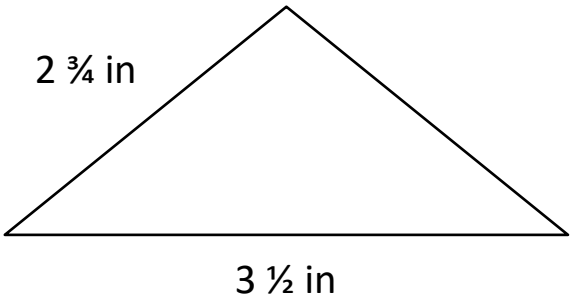

Perimeter = 9 in

Free Math sheets, Math games and Math help
MATH-SALAMANDERS.COM