Name Date

PERIMETER OF A RECTANGLE MISSING SIDES 1

Find the missing side of each rectangle using the information given. They are not to scale.

1)

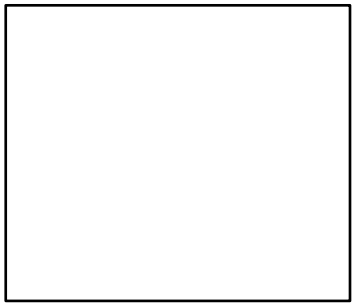

5 cm

_____ cm

Perimeter = 18 cm

2)

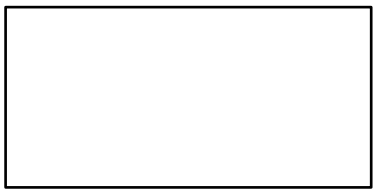

7 cm

_____ cm

Perimeter = 20 cm

3)

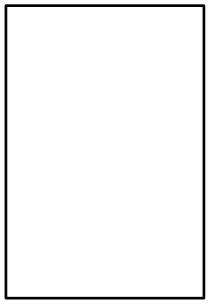

3 cm

_____ cm

Perimeter = 22 cm

4)

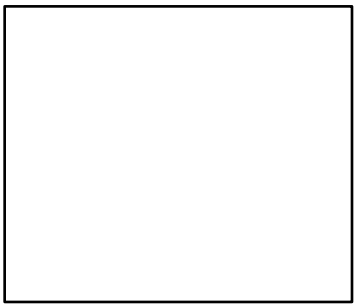

9 m

_____ m

Perimeter = 28 m

5)

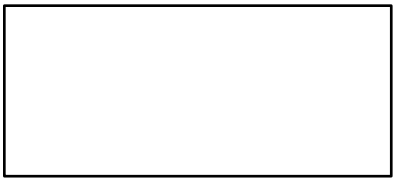

_____ cm

15 cm

Perimeter = 100 cm

6)

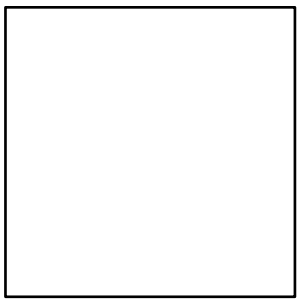

_____ mm

Perimeter = 24 mm

Free Math sheets, Math games and Math help
MATH-SALAMANDERS.COM

Name Date

PERIMETER OF A RECTANGLE MISSING SIDES 1 ANSWERS

Find the missing side of each rectangle using the information given. They are not to scale.

1)

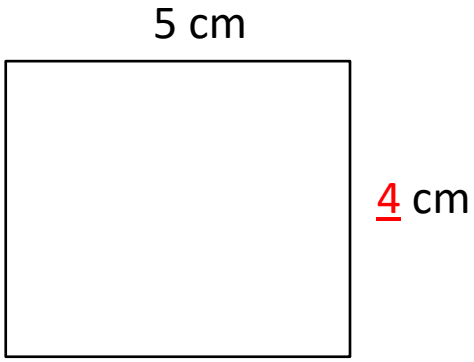

Perimeter = 18 cm

2)

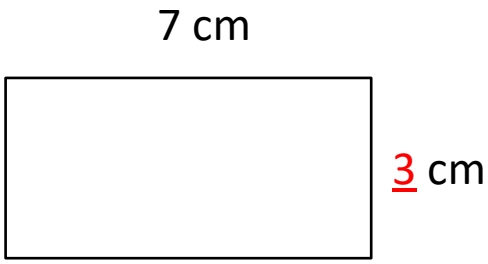

Perimeter = 20 cm

3)

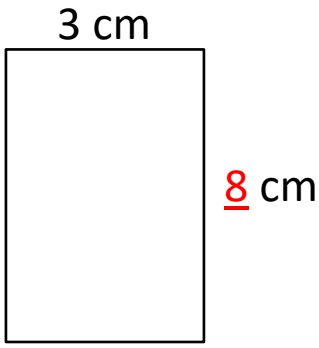

Perimeter = 22 cm

4)

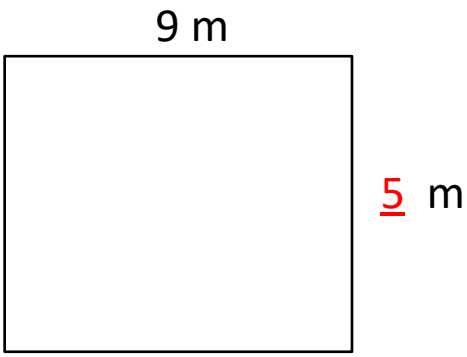

Perimeter = 28 m

5)

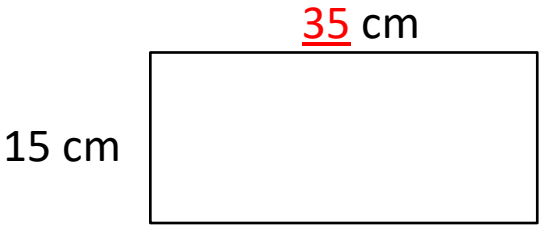

Perimeter = 100 cm

6)

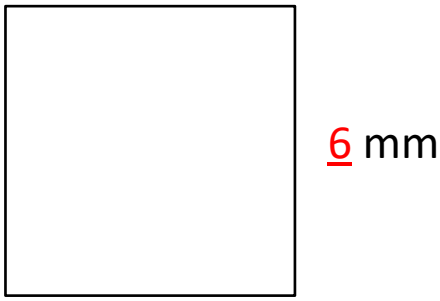

Perimeter = 24 mm