Name Date

PERIMETER OF A SEMI-CIRCLE PROBLEMS 1A

Working out

1)

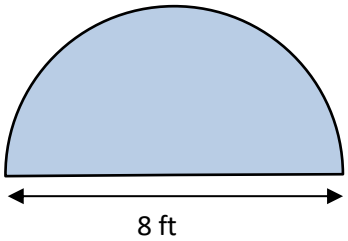

A semicircular pond has a diameter of 8 ft.
What is the perimeter of the pond to the nearest foot?

Perimeter of the pond is _____.

2)

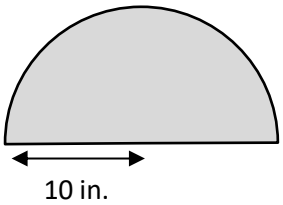

A semicircular mirror has a radius of 10 inches.
What is the perimeter of the mirror?
Give your answer to 1dp

Perimeter of the mirror is _____.

3)

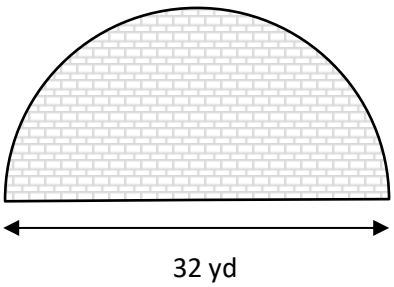

A semicircular patio has a diameter of 32 yards.
What is the perimeter of the patio?
Give your answer to the nearest yard.

The patio has a perimeter of _____.

Free Math sheets, Math games and Math help
MATH-SALAMANDERS.COM

Name Date

PERIMETER OF A SEMI-CIRCLE PROBLEMS 1A ANSWERS

		Working out
1)	A semicircular pond has a diameter of 8 ft. What is the perimeter of the pond to the nearest foot? 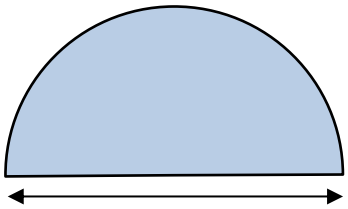 Perimeter of the pond is 21 ft	Radius of pond: 8 ÷ 2 = 4 ft Perimeter = curved part + diameter = 4 π + 8 = 21 ft to the nearest foot.
2)	A semicircular mirror has a radius of 10 inches. What is the perimeter of the mirror? *Give your answer to 1 decimal place.* 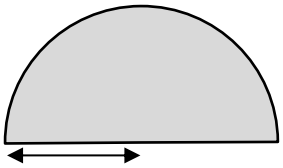 Perimeter of the mirror is 51.4 inches.	Diameter = 10 x 2 = 20 Perimeter = curved part + diameter = 10 π + 20 = 51.4 inches
3)	A semicircular patio has a diameter of 32 yards. What is the perimeter of the patio? *Give your answer to the nearest yard.* 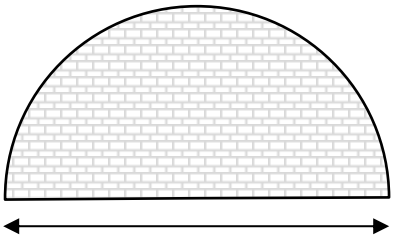 The patio has a perimeter of 82 yards	Radius = 32 ÷ 2 = 16 yd Perimeter = curved part + diameter = 16 π + 32 = 82 yards to the nearest yard.

Free Math sheets, Math games and Math help
MATH-SALAMANDERS.COM