Name Date

# PERIMETER OF A SEMI-CIRCLE PROBLEMS 2B

Working out

1)

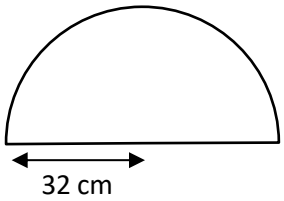

A semicircular window has a radius of 32 cm.
What is the perimeter of the window?
*Give your answer to the nearest cm.*

Perimeter of the window is _____.

2)

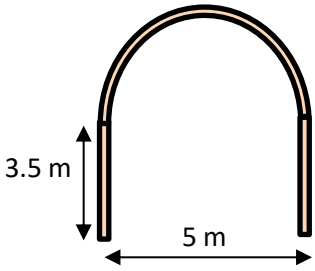

The arch below is made of two straight sections and a semi-circle. Work out the perimeter of the arch.
*Give your answer to 1 decimal place.*

Perimeter of the arch is _____.

3)

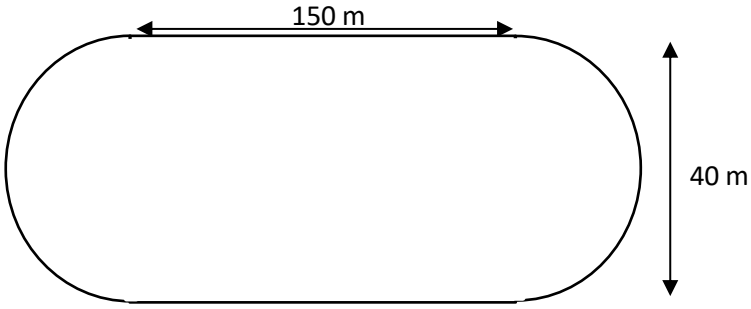

A running track is made up of 2 semi-circles at either end and a rectangle in the middle (see diagram below).
What is the perimeter of the track to the nearest yard?

Perimeter of the track is _____.

Free Math sheets, Math games and Math help
MATH-SALAMANDERS.COM

Name Date

# PERIMETER OF A SEMI-CIRCLE PROBLEMS 2B ANSWERS

| | | Working out |
|---|---|---|
| 1) | A semicircular window has a radius of 32 cm.<br>What is the perimeter of the window?<br>*Give your answer to the nearest cm.*<br> 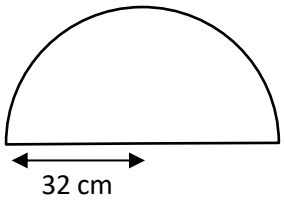 <br><br>Perimeter of the mirror is 169 cm. | Diameter = 32 x 2 = 68<br>Perimeter = curved section + diameter.<br>= π x 32 + 68 cm<br>= 169 cm |
| 2) | The arch below is made of two straight sections and a semi-circle. Work out the perimeter of the arch.<br>*Give your answer to 1 decimal place.*<br> 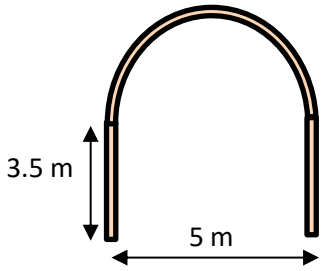 <br><br>The perimeter of the arch is 11.4 m . | Radius of arch = 5 ÷ 2 = 2.5 m.<br>Perimeter = perimeter of semi-circle + two straight sections<br>= π x 2.5 + 2 x 3.5<br>= 11.4 m |
| 3) | A running track is made up of 2 semi-circles at either end and a rectangle in the middle (see diagram below).<br>What is the perimeter of the track to the nearest yard?<br> 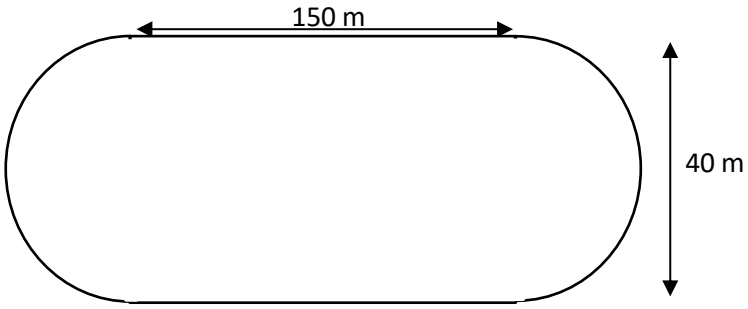 <br><br>Perimeter of the track is 425.7 m | Perimeter = perimeter of two semi-circles + perimeter of the sides.<br>The two semi-circles add up to make one whole circle.<br>Perimeter of circle = π x 40 = 125.7 m<br>Perimeter of straight parts = 2 x 150 = 300 m.<br>Total perimeter = 125.7 + 300 = 425.7 m |

Free Math sheets, Math games and Math help
MATH-SALAMANDERS.COM