Name Date

READING SCALES 1C

Use your knowledge of the number system to read these scales which are going up in ones.

1)

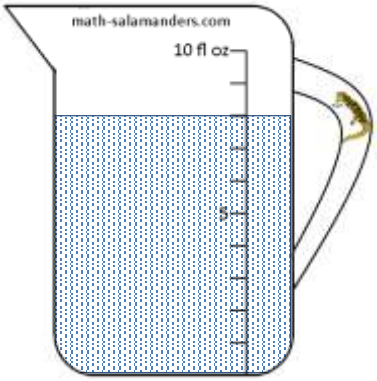

How many fl oz? ___

2)

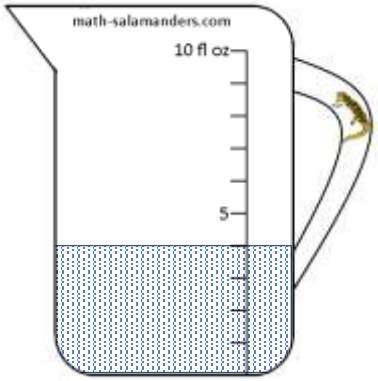

How many fl oz? ___

3)

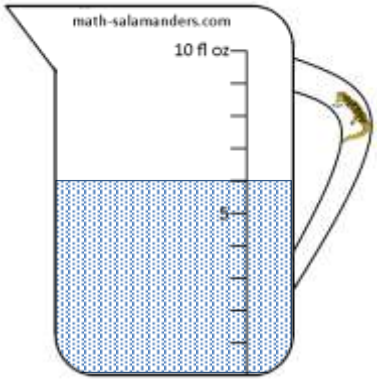

How many fl oz? ___

4)

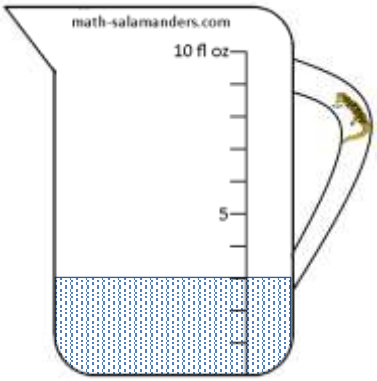

How many fl oz? ___

5)

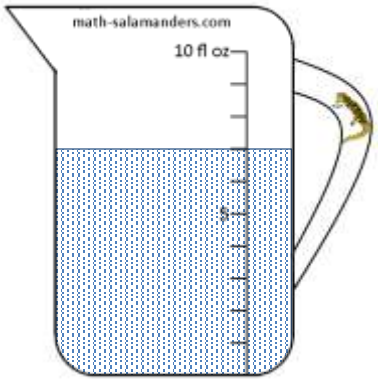

How many fl oz? ___

6)

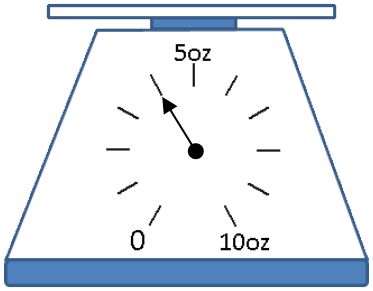

How many oz? ___

7)

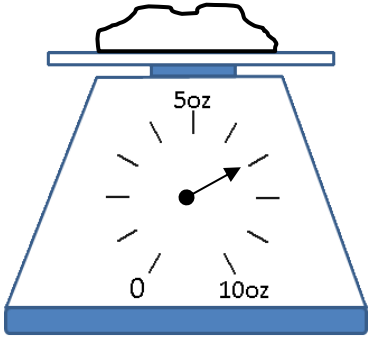

How many oz? ___

8)

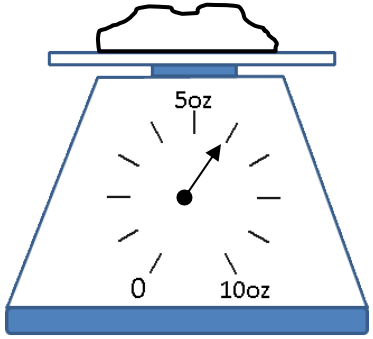

How many oz? ___

9)

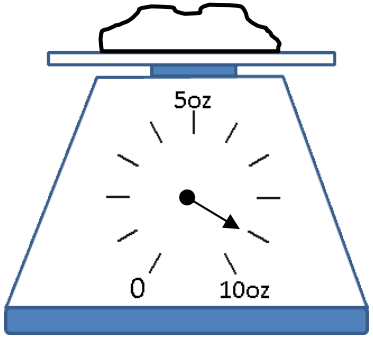

How many oz? ___

Free Math Sheets, Math Games and Math Help
MATH-SALAMANDERS.COM

Name Date

READING SCALES 1C ANSWERS

1)

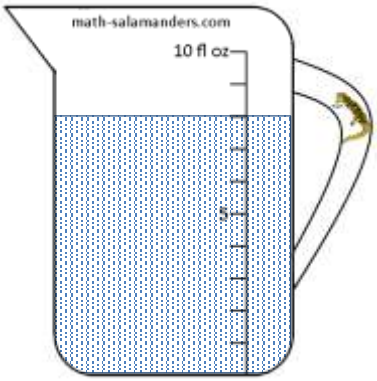

How many fl oz? 8

2)

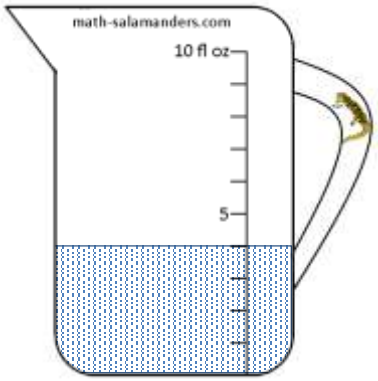

How many fl oz? 4

3)

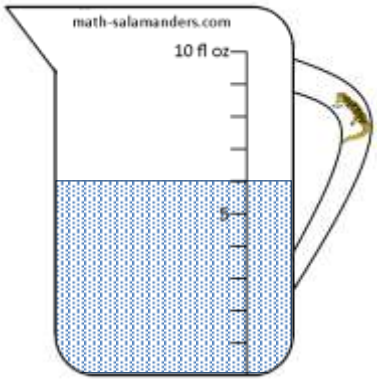

How many fl oz? 6

4)

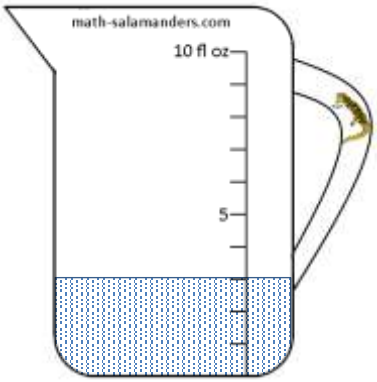

How many fl oz? 3

5)

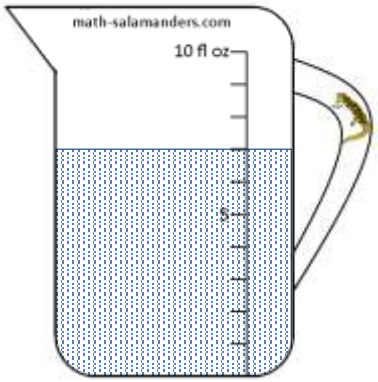

How many fl oz? 7

6)

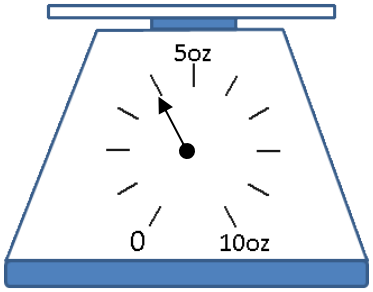

How many oz? 4

7)

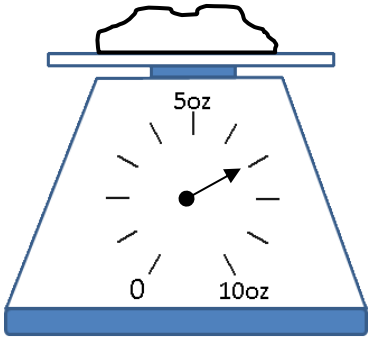

How many oz? 7

8)

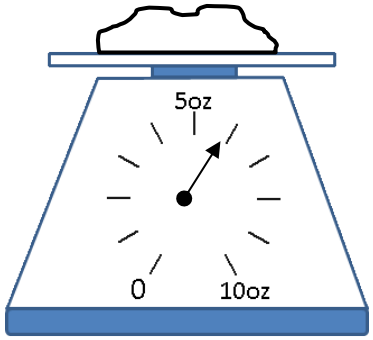

How many oz? 6

9)

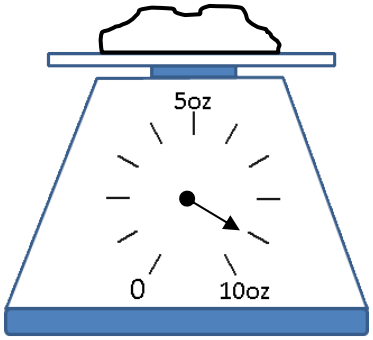

How many oz? 9

Free Math Sheets, Math Games and Math Help
MATH-SALAMANDERS.COM