Name Date

READING SCALES 1G

Use your knowledge of the number system to read these scales which are going up in tens.

1)

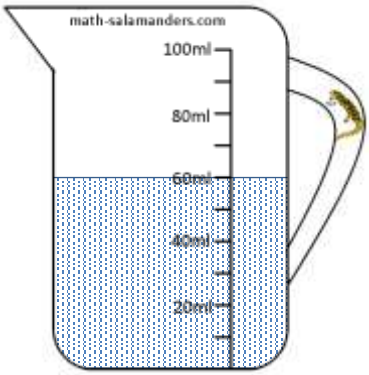

How many ml? ___

2)

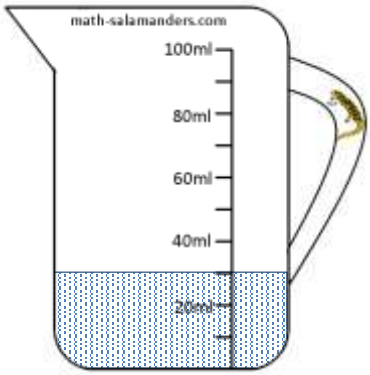

How many ml? ___

3)

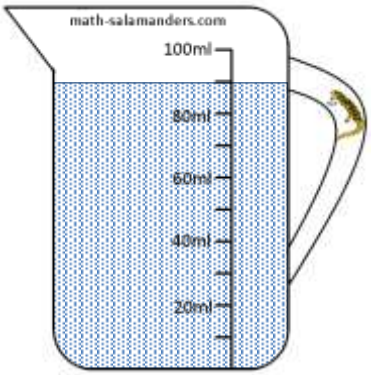

How many ml? ___

4)

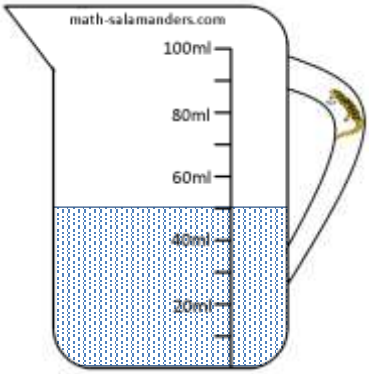

How many ml? ___

5)

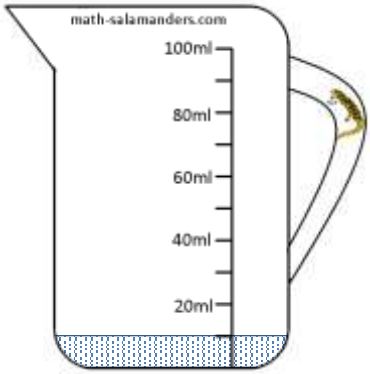

How many ml? ___

6)

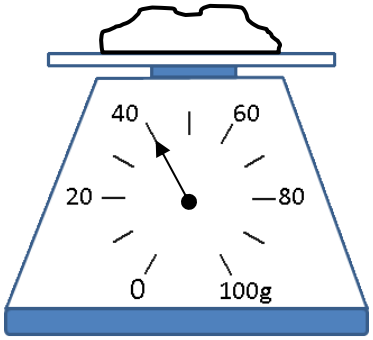

How many g? ___

7)

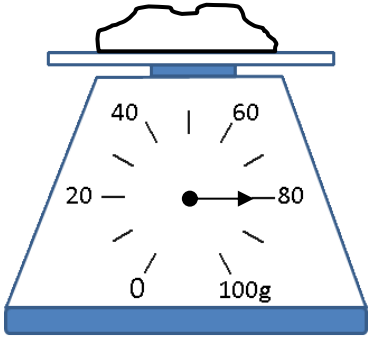

How many g? ___

8)

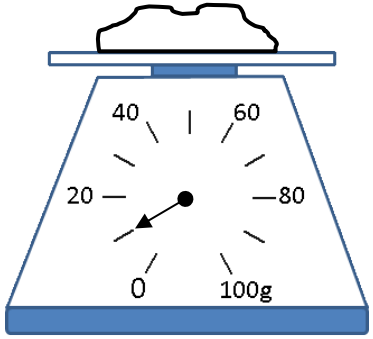

How many g? ___

9)

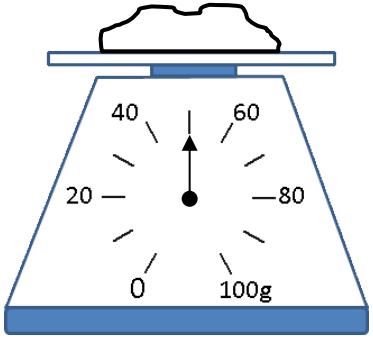

How many g? ___

Free Math Sheets, Math Games and Math Help
MATH-SALAMANDERS.COM

Name Date

READING SCALES 1G ANSWERS

1)

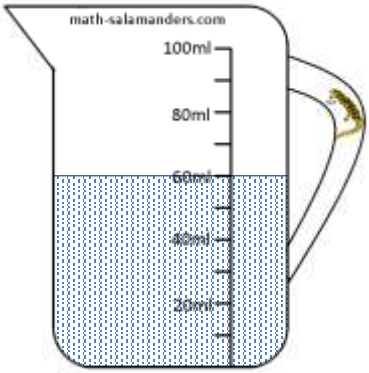

How many ml? 60

2)

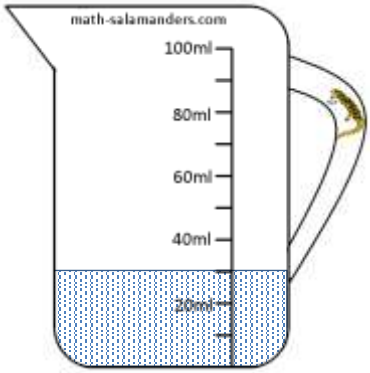

How many ml? 30

3)

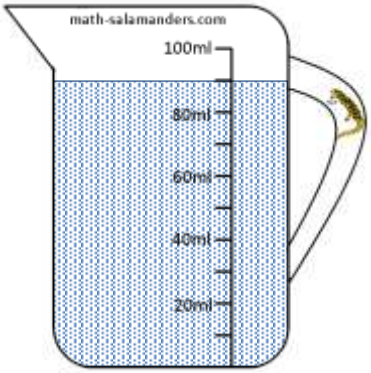

How many ml? 90

4)

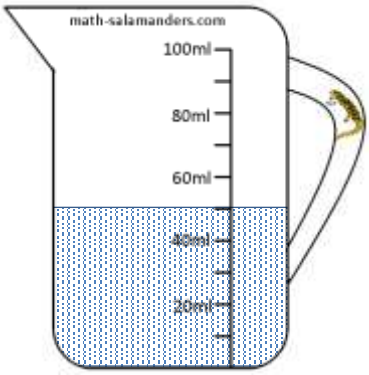

How many ml? 50

5)

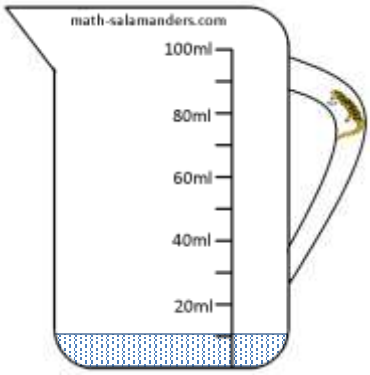

How many ml? 10

6)

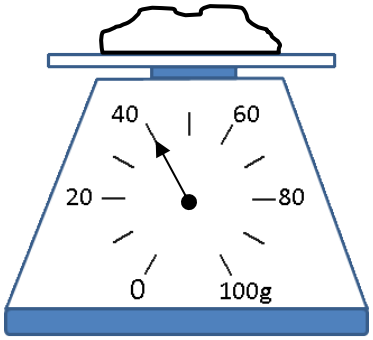

How many g? 40

7)

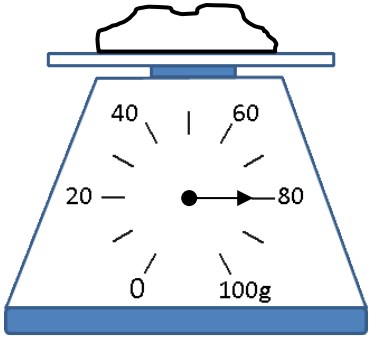

How many g? 80

8)

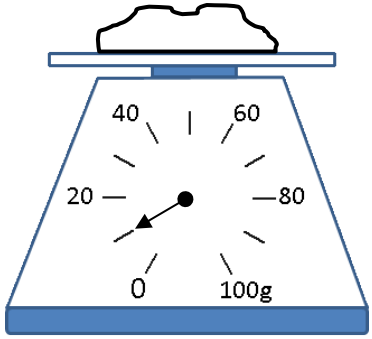

How many g? 10

9)

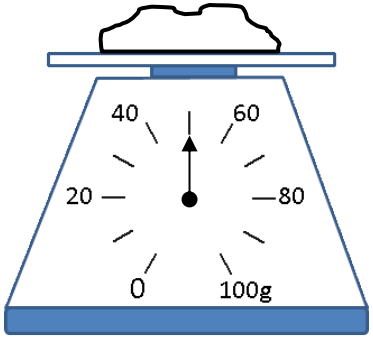

How many g? 50

Free Math Sheets, Math Games and Math Help
MATH-SALAMANDERS.COM