Name Date

READING SCALES 2B

Use your knowledge of the number system to read these scales which are going up in ones or tens.

1)

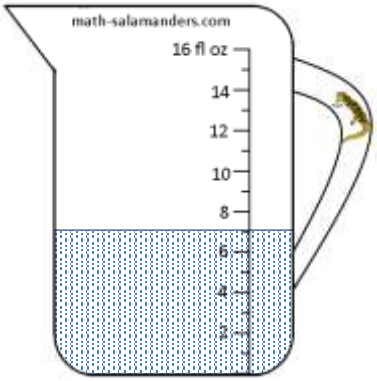

How many fl oz? ___

2)

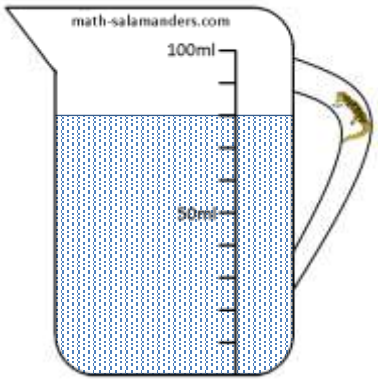

How many ml? ___

3)

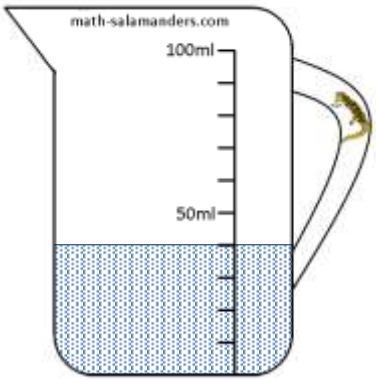

How many ml? ____

4)

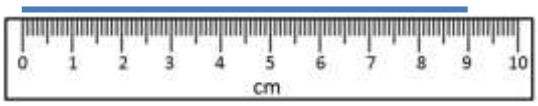

How long is the line? ____ cm

5)

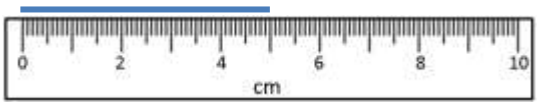

How long is the line? ____ cm

6)

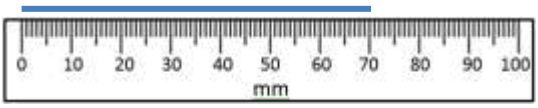

How long is the line? ____ mm

7)

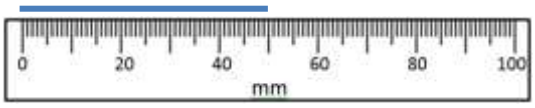

How long is the line? ____ mm

8)

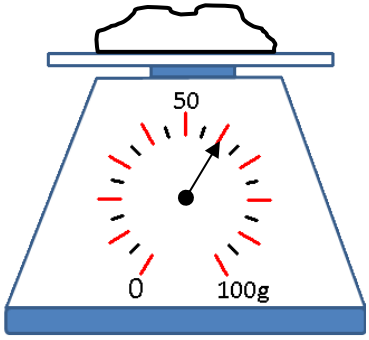

How many g? ___

9)

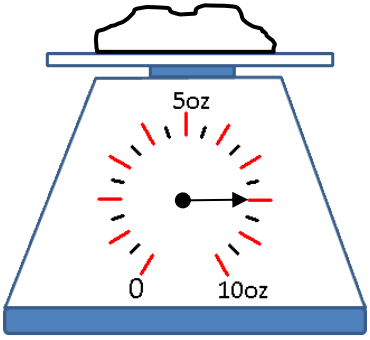

How many oz? ___

10)

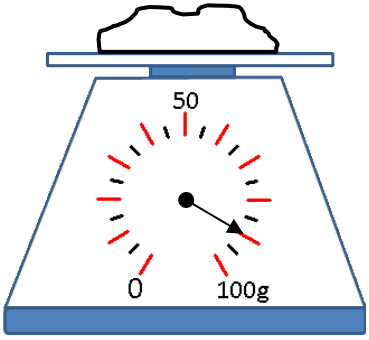

How many g? ___

Free Math Sheets, Math Games and Math Help
MATH-SALAMANDERS.COM

Name Date

READING SCALES 2B ANSWERS

1)

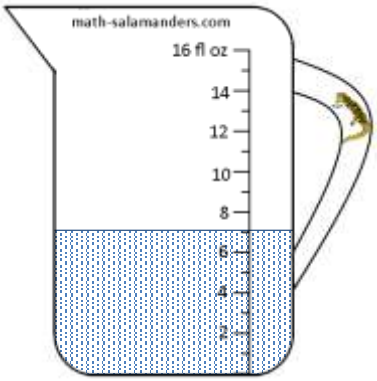

How many fl oz? 7

2)

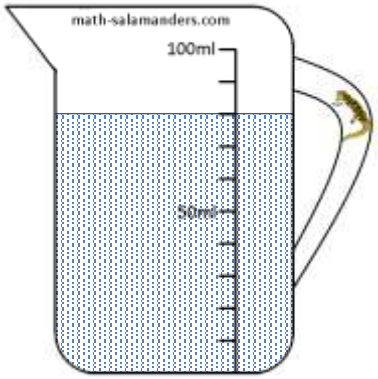

How many ml? 80

3)

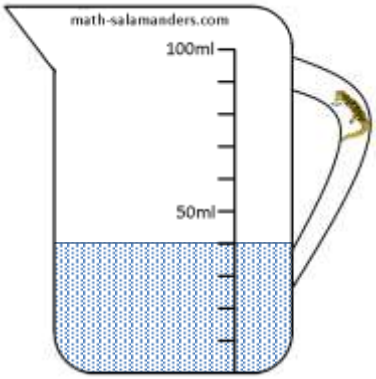

How many ml? 40

4)

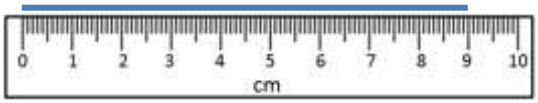

How long is the line? 9 cm

5)

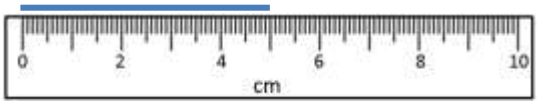

How long is the line? 5 cm

6)

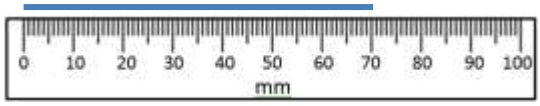

How long is the line? 70 mm

7)

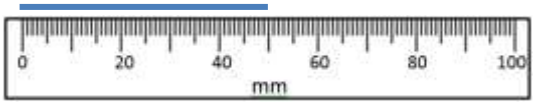

How long is the line? 50 mm

8)

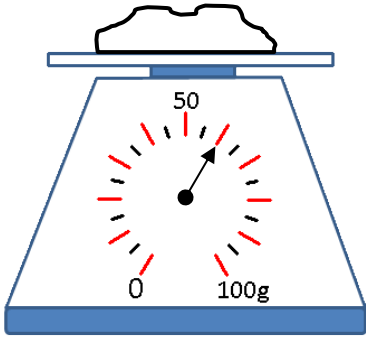

How many g? 60

9)

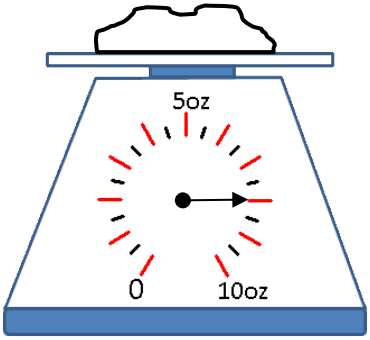

How many oz? 8

10)

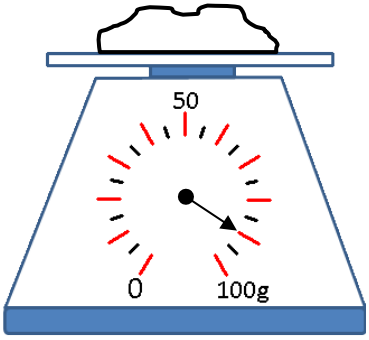

How many g? 90

Free Math Sheets, Math Games and Math Help
MATH-SALAMANDERS.COM