

Name _____

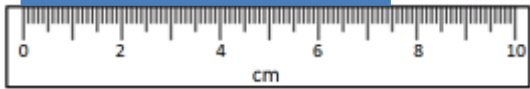
Date _____




READING SCALES 3F

Use your knowledge of the number system to read these scales which are going up ones, fives and tens. Remember to include the units of measurement.

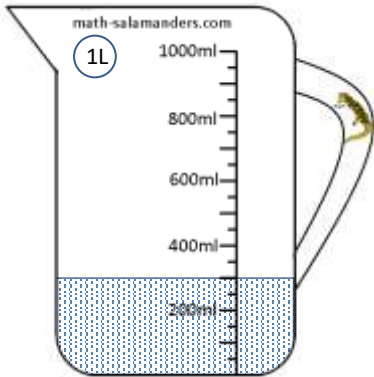
1) How long? _____



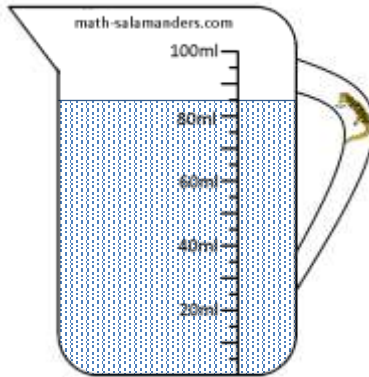
2) How long? _____



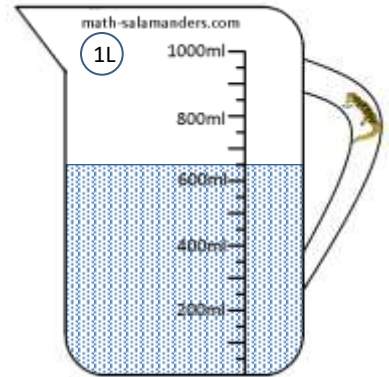
3) How much? _____



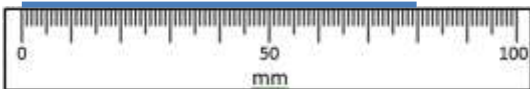
4) How much? _____



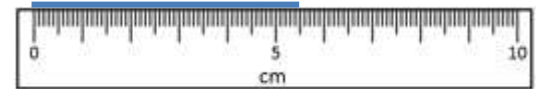
5) How much? _____



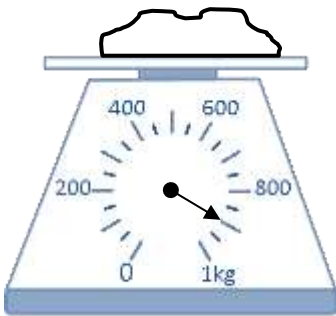
6) How long? _____



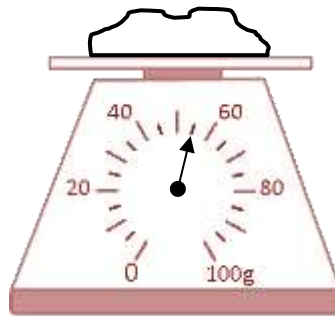
7) How long? _____



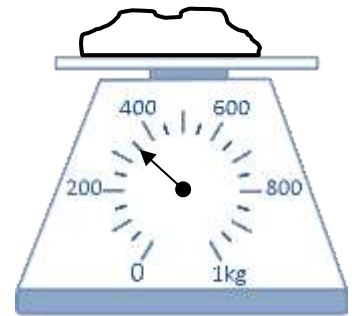
8) How heavy? _____



9) How heavy? _____



10) How heavy? _____



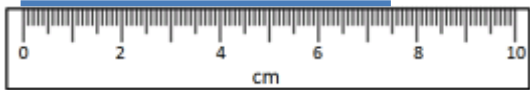
Name

Date




READING SCALES 3F ANSWERS

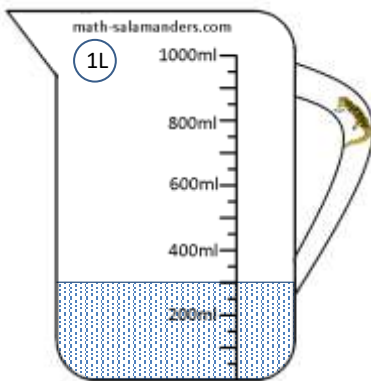
1) How long? 7.5cm



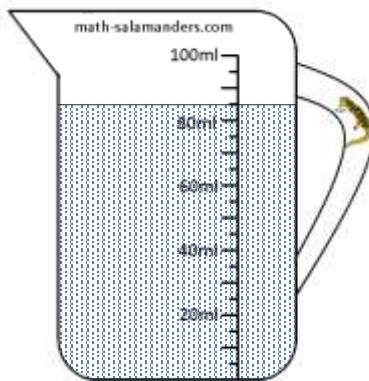
2) How long? 35mm



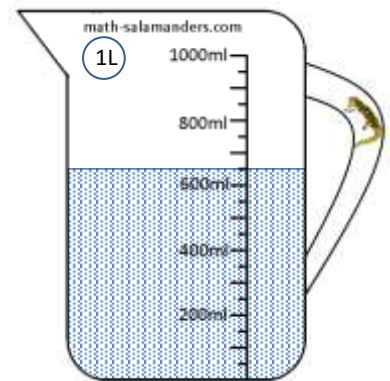
3) How much? 300ml



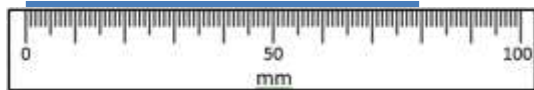
4) How much? 85ml



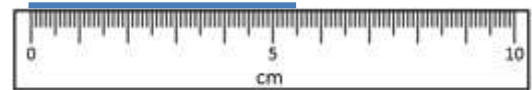
5) How much? 650ml



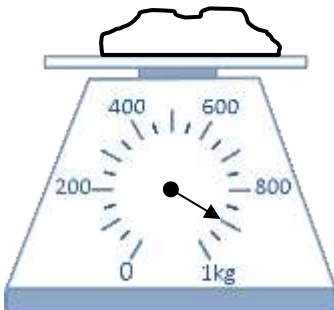
6) How long? 80mm



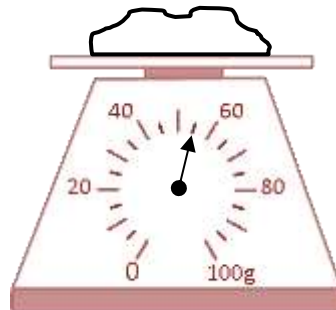
7) How long? 5.5 (or 5½)cm



8) How heavy? 900g



9) How heavy? 55g



10) How heavy? 350g

