Name Date

READING SCALES METRIC 4B

Use your knowledge of fraction and the number system to work out these measurements. Remember to write down the units of measurement.

1)

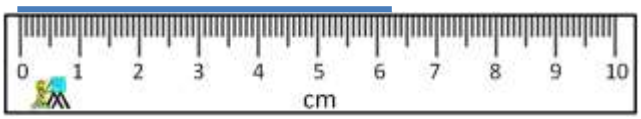

How long? _____

2)

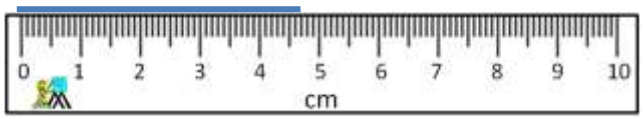

How long? _____

3)

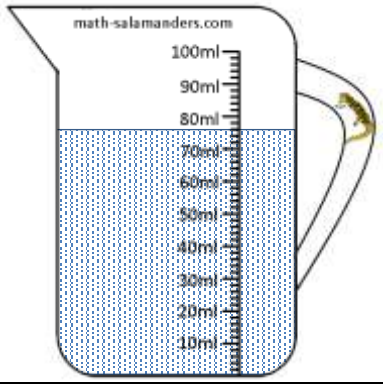

How much? _____

4)

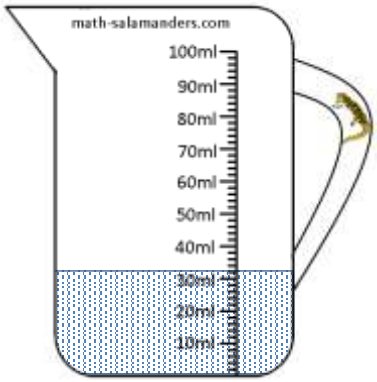

How much? _____

5)

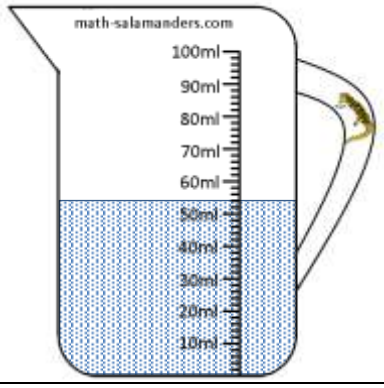

How much? _____

6)

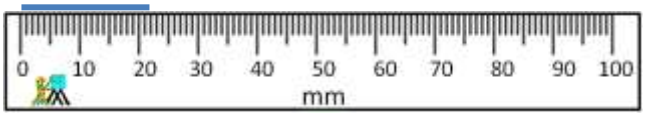

How long? _____

7)

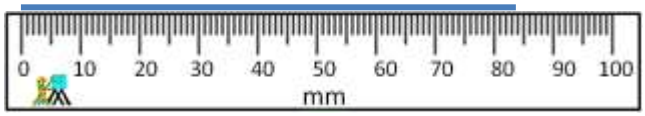

How long? _____

8)

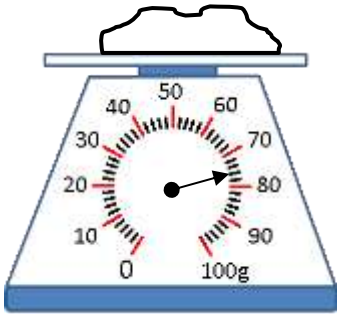

How heavy? _____

9)

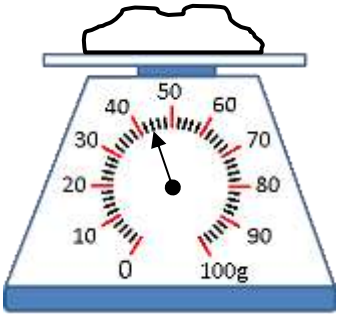

How heavy? _____

10)

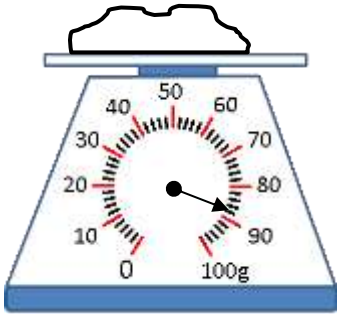

How heavy? _____

Free Math Sheets, Math Games and Math Help
MATH-SALAMANDERS.COM

Name Date

READING SCALES METRIC 4B ANSWERS

1)

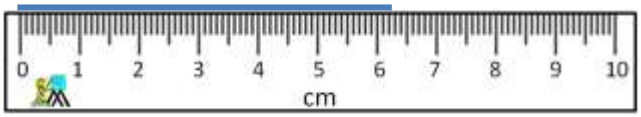

How long? 6.2cm

2)

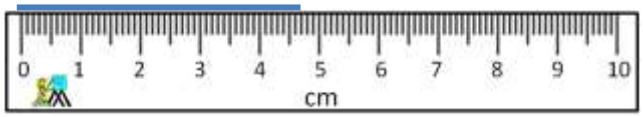

How long? 4.7cm

3)

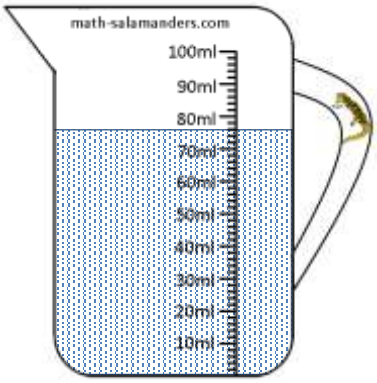

How much? 76ml

4)

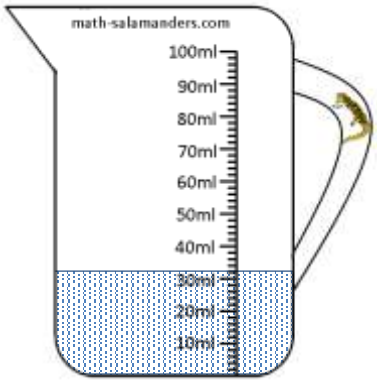

How much? 32ml

5)

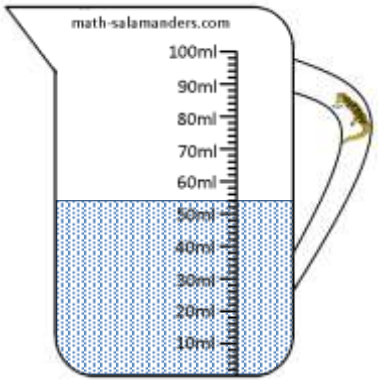

How much? 54ml

6)

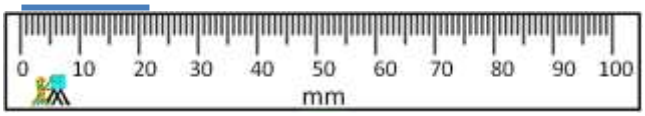

How long? 22mm

7)

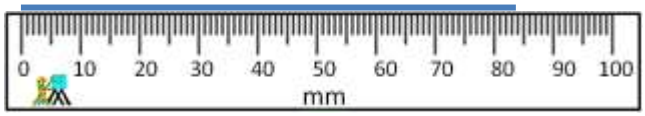

How long? 84mm

8)

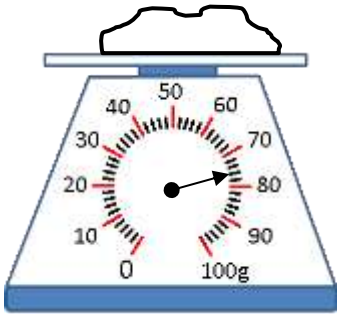

How heavy? 76g

9)

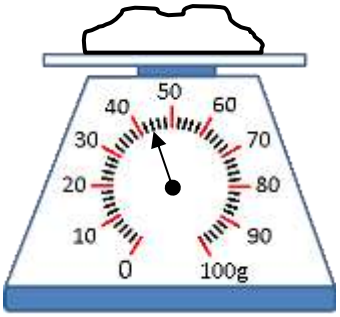

How heavy? 44g

10)

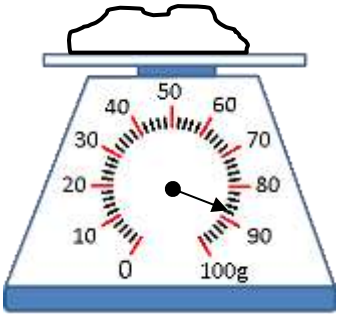

How heavy? 88g

Free Math Sheets, Math Games and Math Help
MATH-SALAMANDERS.COM