Name Date

COUNT AND ORDER SHEET 1

Count the coins and put the values in order from smallest to biggest.

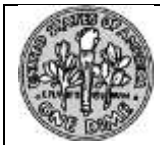

_____¢

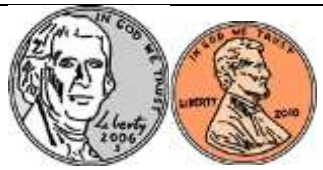

_____¢

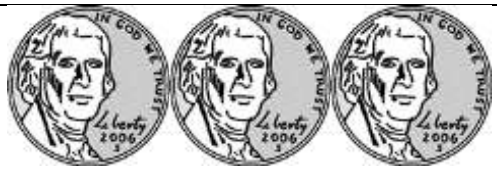

_____¢

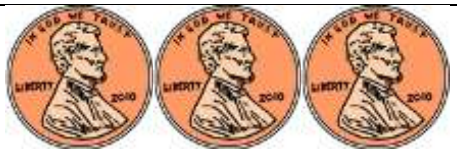

_____¢

Order the sets of coins from smallest to largest

_____¢ _____¢ _____¢ _____¢

smallest largest

Count the coins and put the values in order from smallest to biggest.

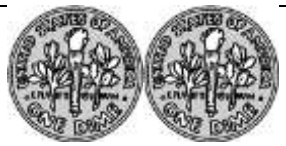

_____¢

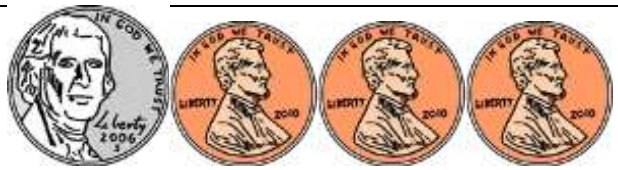

_____¢

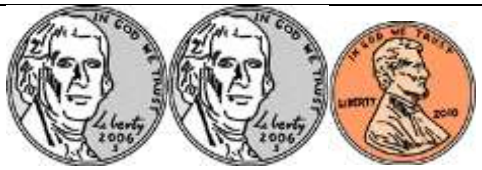

_____¢

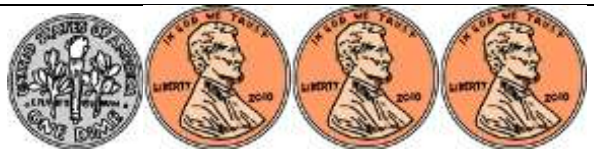

_____¢

Order the sets of coins from smallest to largest

_____¢ _____¢ _____¢ _____¢

smallest largest

Free Math sheets, Math games and Math help
MATH-SALAMANDERS.COM

Name Date

COUNT AND ORDER SHEET 1 ANSWERS

Count the coins and put the values in order from smallest to biggest.

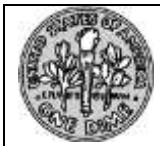

10¢

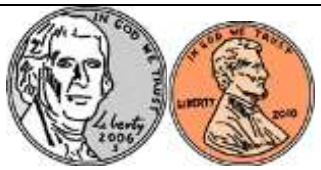

6¢

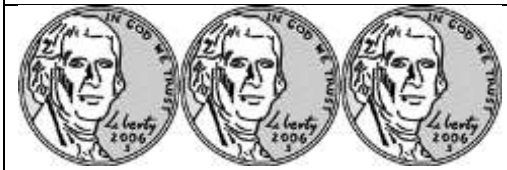

15¢

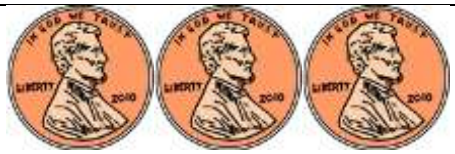

3¢

Order the sets of coins from smallest to largest

3¢	6¢	10¢	15¢
smallest			largest

Count the coins and put the values in order from smallest to biggest.

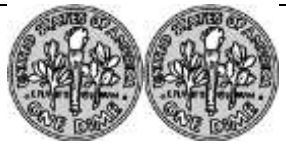

20¢

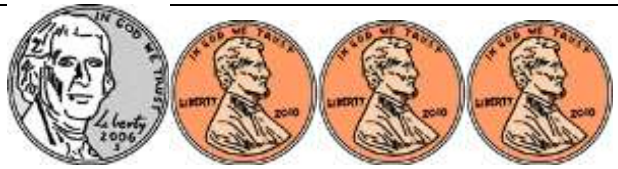

8¢

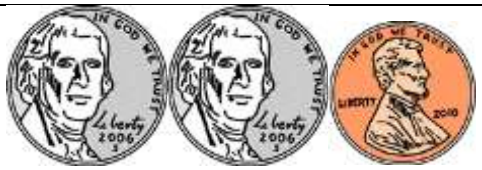

11¢

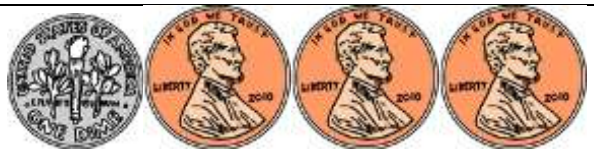

13¢

Order the sets of coins from smallest to largest

8¢	11¢	13¢	20¢
smallest			largest

Free Math sheets, Math games and Math help
MATH-SALAMANDERS.COM