Name Date

COLOR THE QUARTERS SHEET 4

Shade the correct number of coins for each salamander.

1)	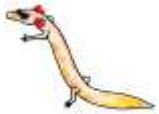 Captain **$2**	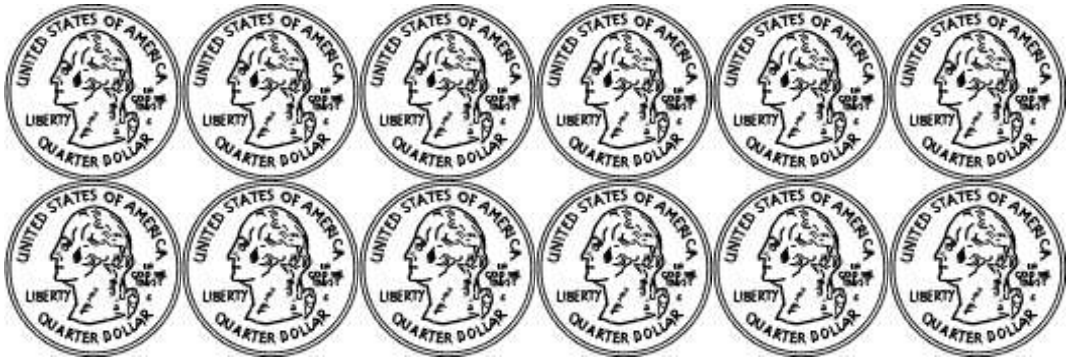
2)	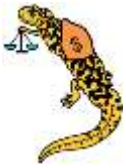 Tyger **$1.75**	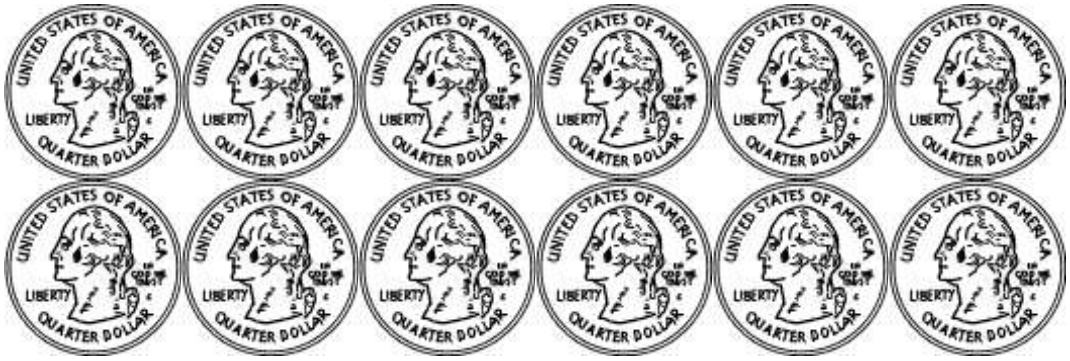
3)	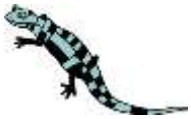 Frazer **$2.50**	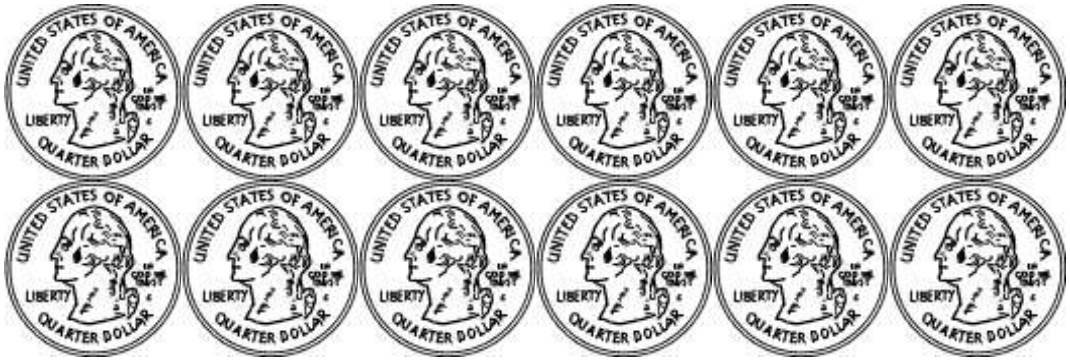
4)	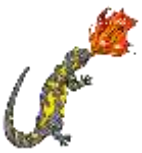 Flame **$3**	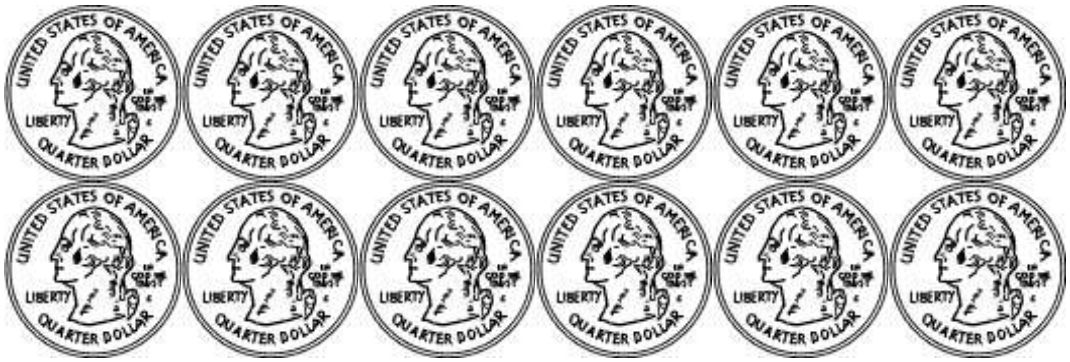

Name Date

COLOR THE QUARTERS SHEET 4 ANSWERS

Shade the correct number of coins for each salamander.

1)	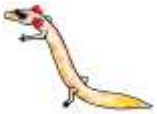 Captain **$2**	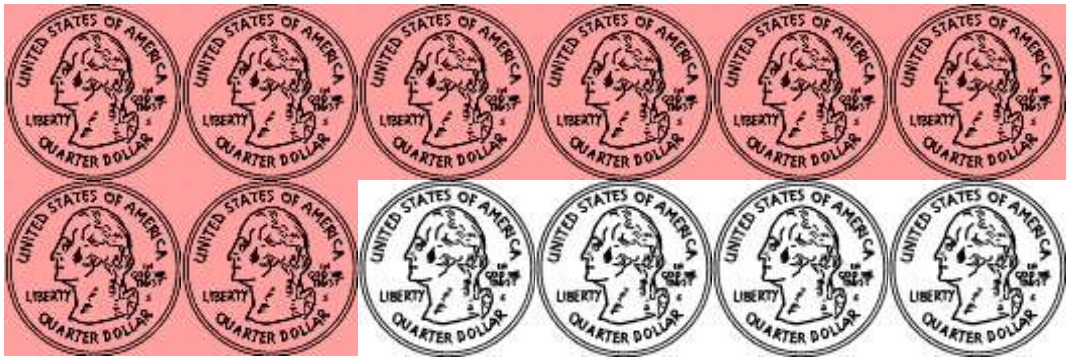
2)	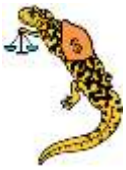 Tyger **$1.75**	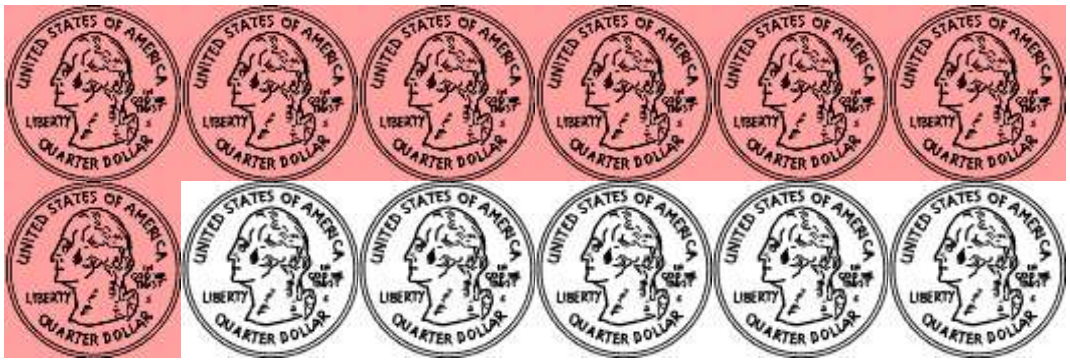
3)	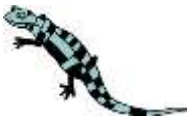 Frazer **$2.50**	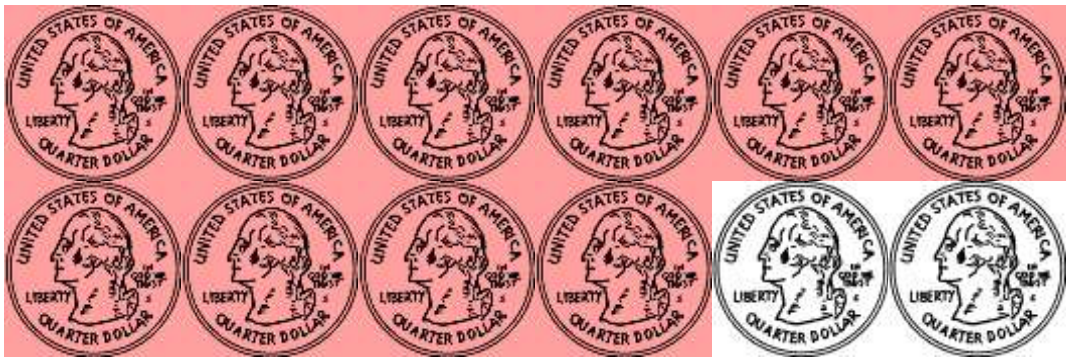
4)	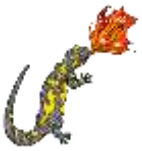 Flame **$3**	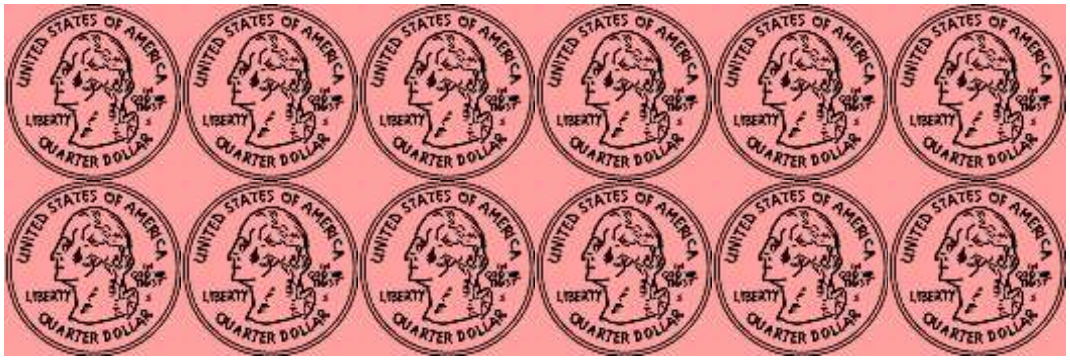