Name Date

Tyger's Money Square Challenge 3A

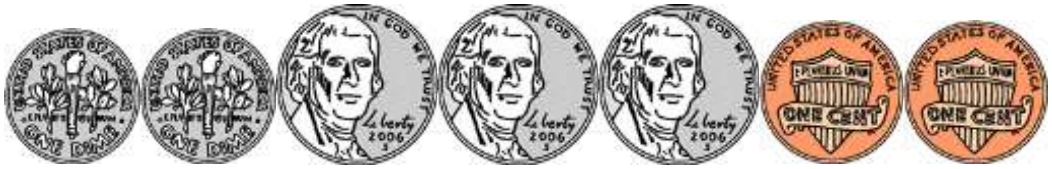

To complete this challenge, you need to use 2 dimes, 3 nickels and 2 pennies.

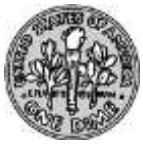			20¢
		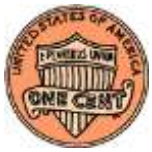	12¢
			16¢
25¢	7¢	16¢	

In each square you need to place a coin so that the total at the end of each row or column is correct.

Name Date

Tyger's Money Square Challenge 3A Answers

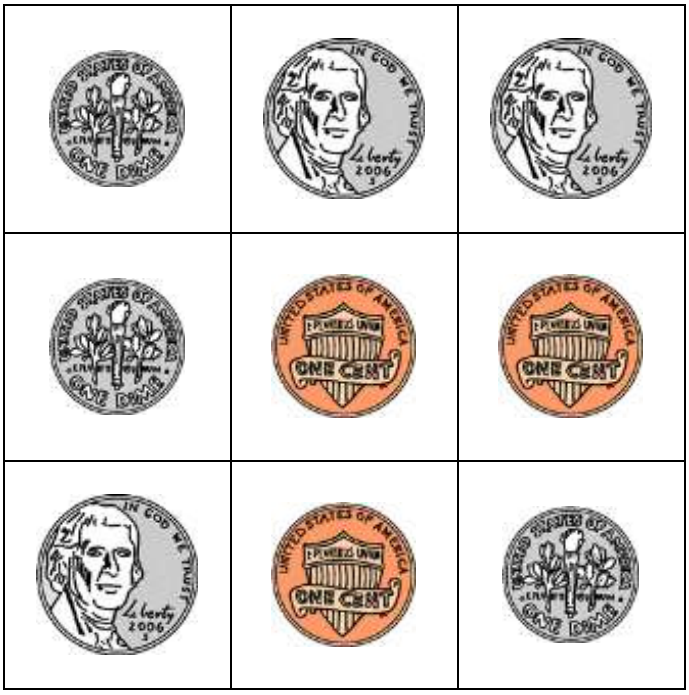

20¢

12¢

16¢

25¢ 7¢ 16¢