Name Date

Tyger's Money Square Challenge 4A

To complete this challenge, you need to use the following coins:

Coins to use	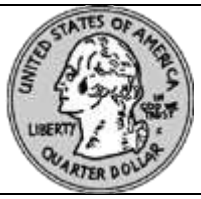	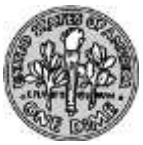	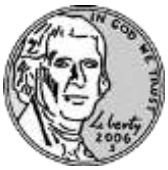	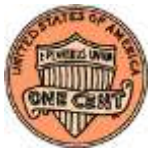
Number	4	4	4	4

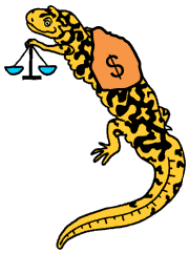

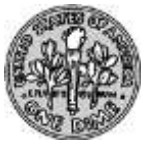				41¢
				46¢
				56¢
			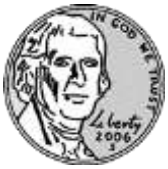	21¢
50¢	41¢	32¢	41¢	

In each square you need to place a coin so that the total at the end of each row or column is correct. Two coins have been placed for you.

Free Math sheets, Math games and Math help
MATH-SALAMANDERS.COM

Name Date

Tyger's Money Square Challenge 4A Answers

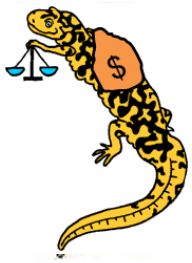

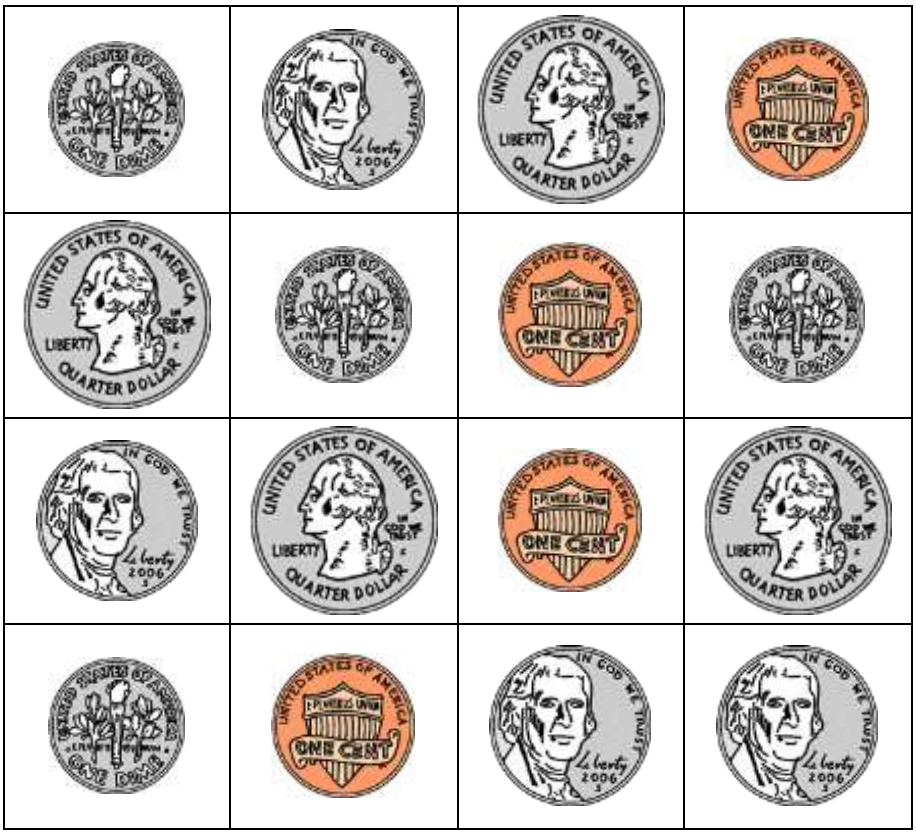

41¢

46¢

56¢

21¢

50¢ 41¢ 32¢ 41¢

Free Math sheets, Math games and Math help
MATH-SALAMANDERS.COM