Name Date

Tyger's Money Square Challenge 4B

To complete this challenge, you need to use the following coins:

Coin	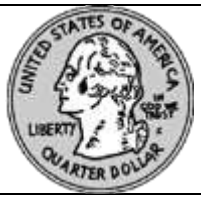	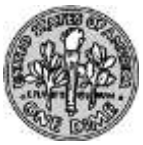	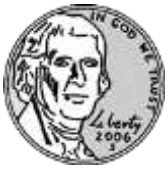	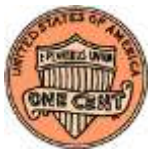
Number	6	4	3	3

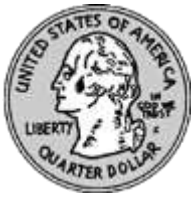				65¢
				41¢
				61¢
				41¢
80¢	50¢	41¢	37¢	

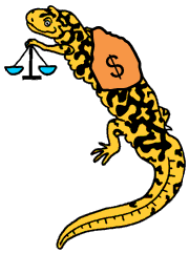

In each square you need to place a coin so that the total at the end of each row or column is correct. One coin has been placed for you.

Free Math sheets, Math games and Math help
MATH-SALAMANDERS.COM

Name Date

Tyger's Money Square Challenge 4B Answers

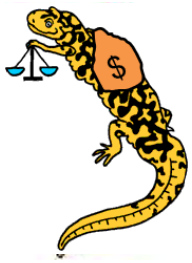

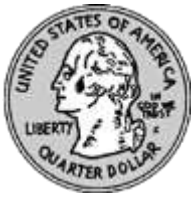	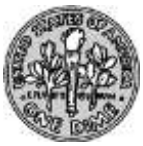	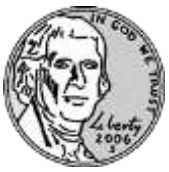	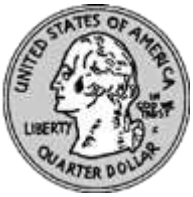	65¢
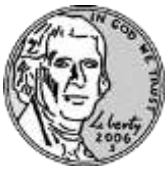	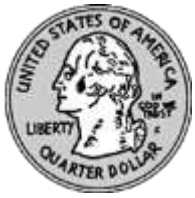	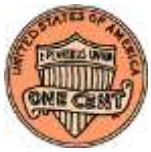	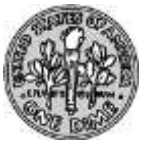	41¢
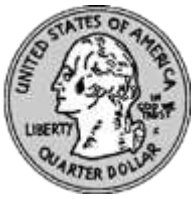	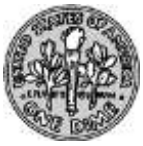	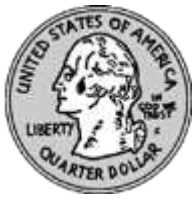	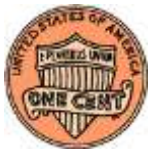	61¢
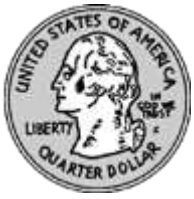	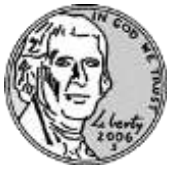	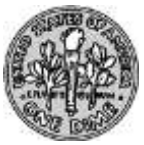	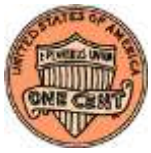	41¢
80¢	50¢	41¢	37¢	