Name Date

COUNTING 1 DOLLAR COINS SHEET 2

Count the 1 dollar coins. Work out the amounts in dollars.

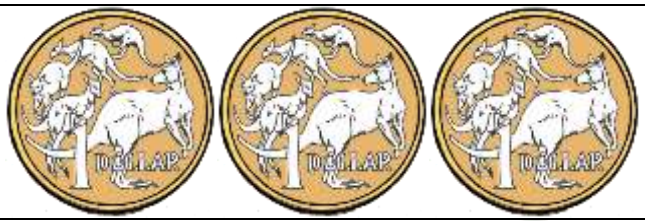	= $ _____
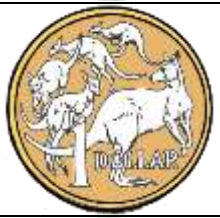	= $ _____
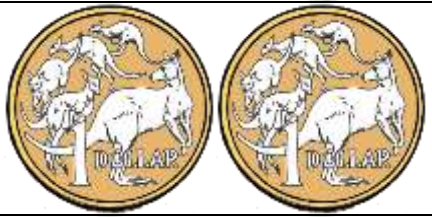	= $ _____
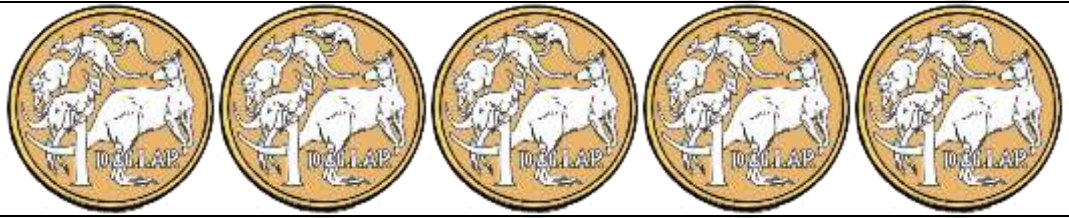	= $ _____
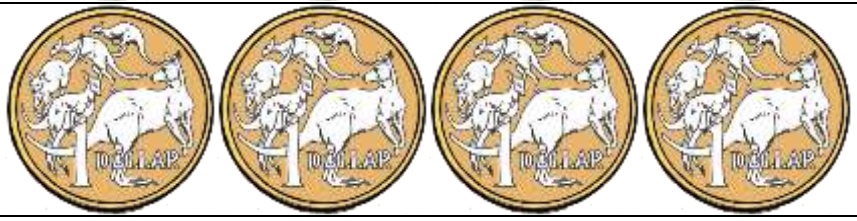	= $ _____

How many 1 dollar coins make…

3 dollars? **3 coins**

1 dollar? _____ coins

2 dollar? _____ coin

5 dollars? _____ coins

4 dollars? _____ coins

6 dollars? _____ coins

Free Math sheets, Math games and Math help
MATH-SALAMANDERS.COM

Name Date

COUNTING 1 DOLLAR COINS SHEET 2 ANSWERS

Count the 1 dollar coins. Work out the amounts in dollars.

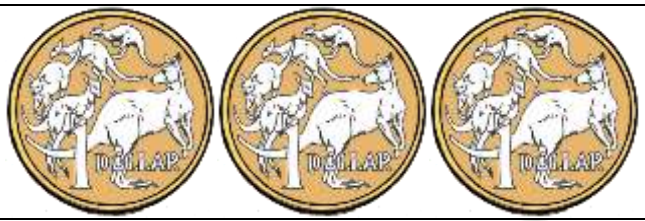	= $ 3
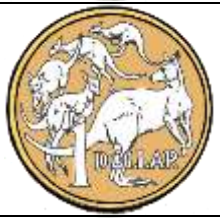	= $ 1
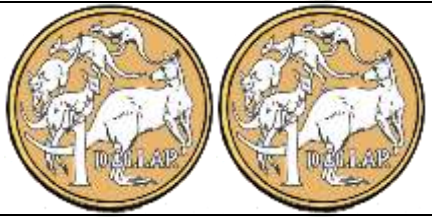	= $ 2
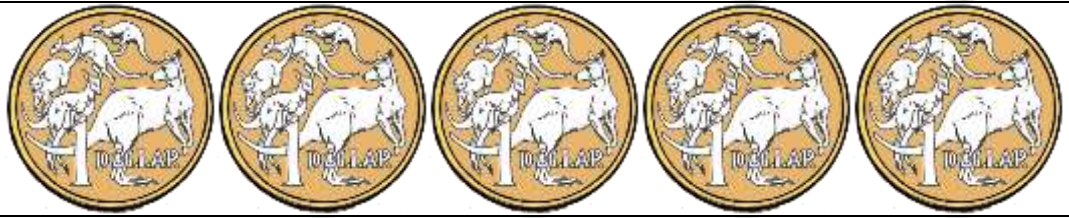	= $ 5
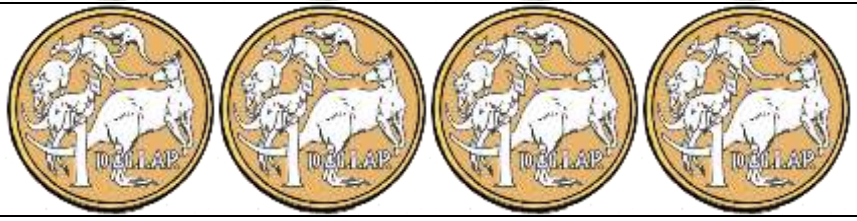	= $ 4

How many 1 dollar coins make…

3 dollars? **3 coins**

1 dollars? 1 coins

2 dollars? 2 coin

5 dollars? 5 coins

4 dollars? 4 coins

6 dollars? 6 coins

Free Math sheets, Math games and Math help
MATH-SALAMANDERS.COM