Name Date

# COUNTING 10 CENT COINS SHEET 2

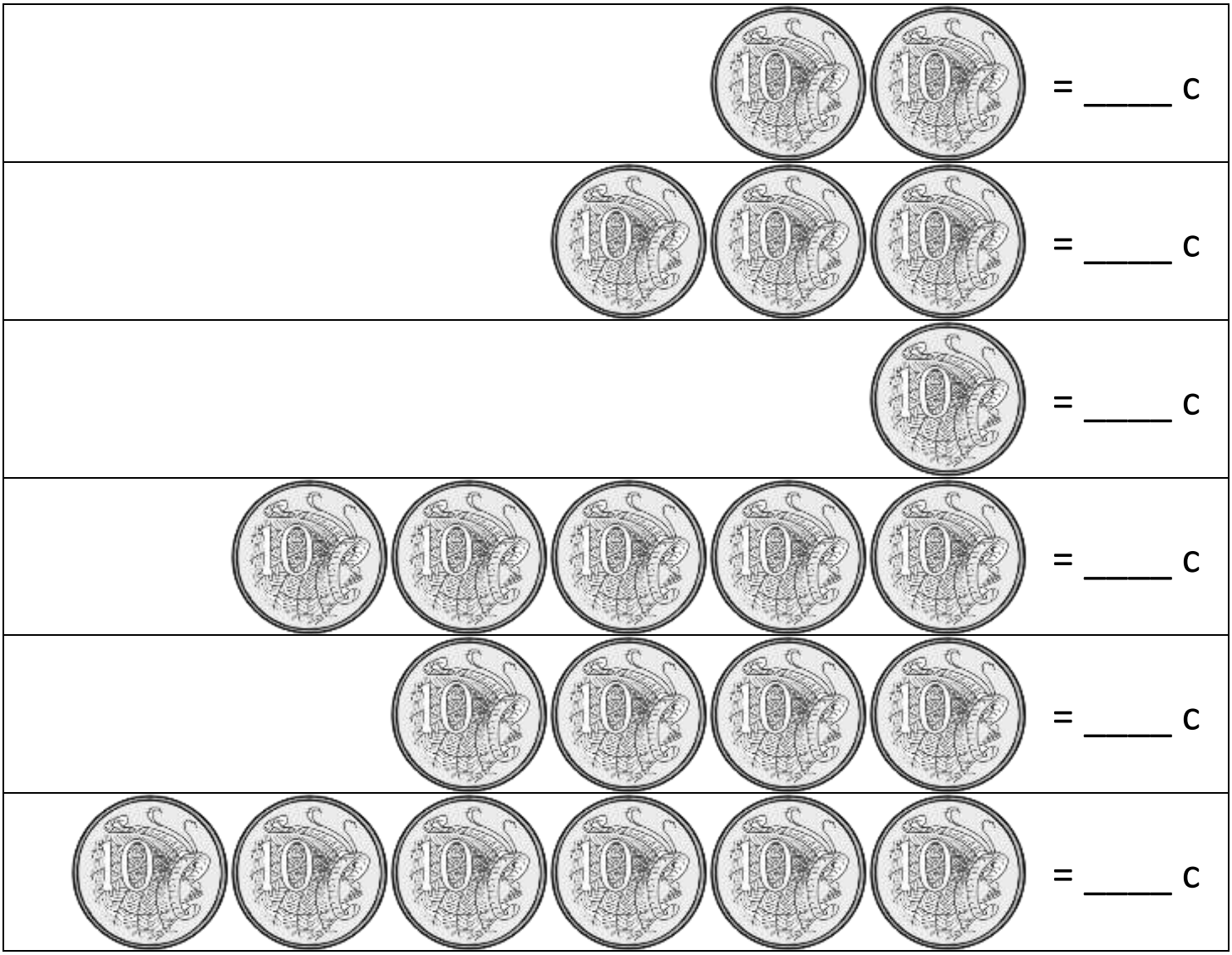

Count the 10 cent coins. Work out the amounts in cents.

How many 10 cent coins make…

20 cents? **2 coins**

30 cents? _____ coins

10 cents? _____ coin

50 cents? _____ coin

40 cents? _____ coins

60 cents? _____ coins

Free Math sheets, Math games and Math help
MATH-SALAMANDERS.COM

Name Date

# COUNTING 10 CENT COINS SHEET 2 ANSWERS

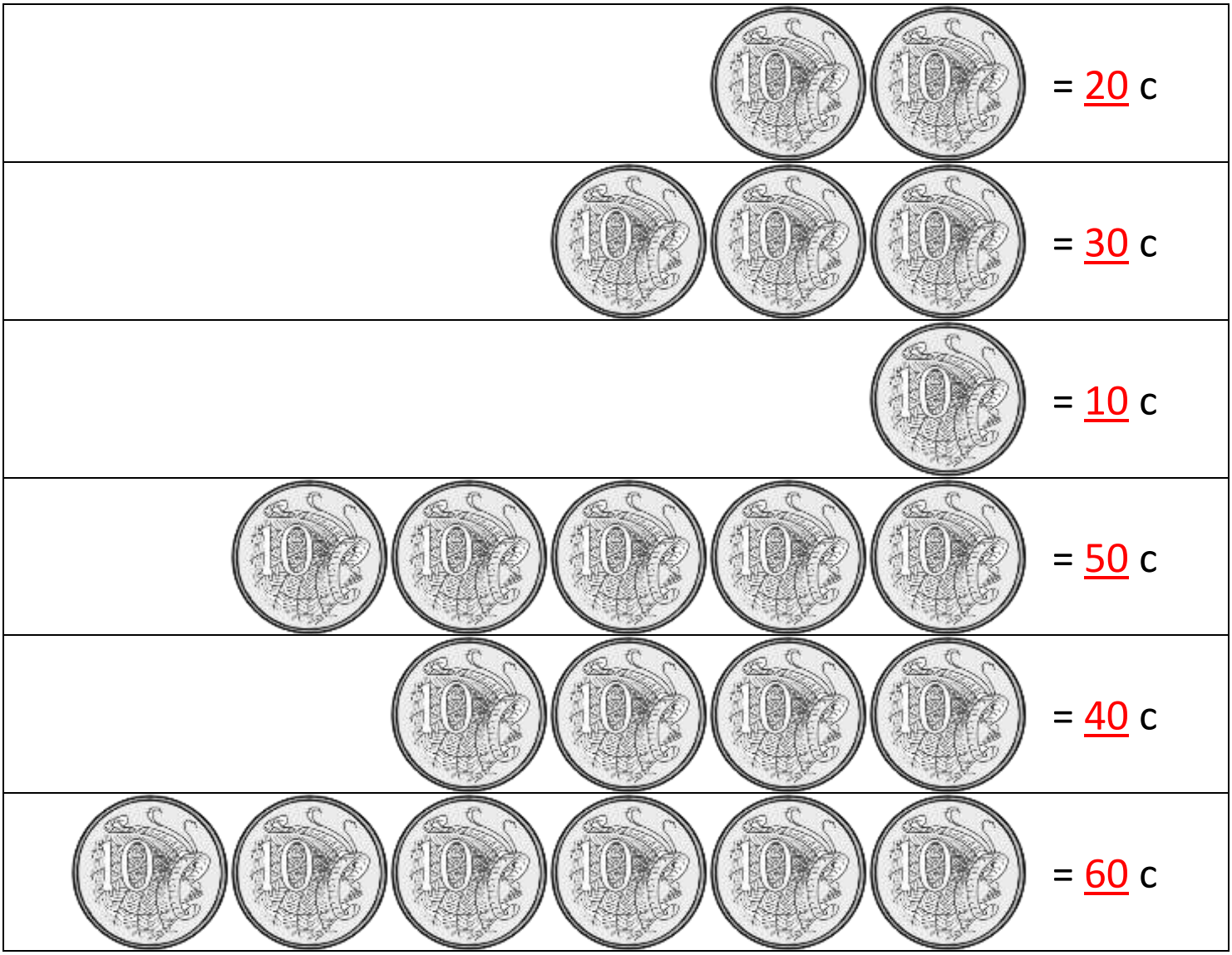

Count the 10 cent coins. Work out the amounts in cents.

How many 10 cent coins make…

20 cents? **2 coins**

30 cents? 3 coins

10 cents? 1 coin

50 cents? 5 coin

40 cents? 4 coins

60 cents? 6 coins

Free Math sheets, Math games and Math help
MATH-SALAMANDERS.COM