Name Date

COUNTING 5 AND 10 CENT COINS SHEET 1

Count the 5 and 10 cent coins. Work out the amounts in cents.

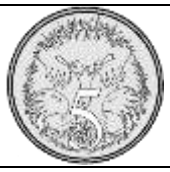	= _____ c
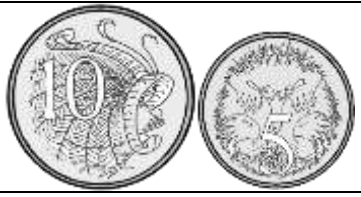	= _____ c
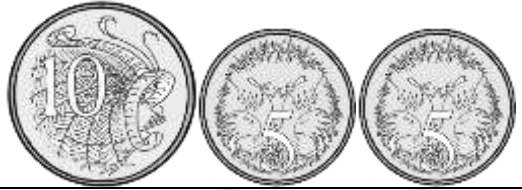	= _____ c
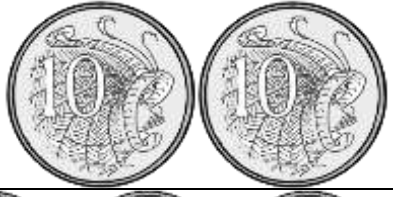	= _____ c
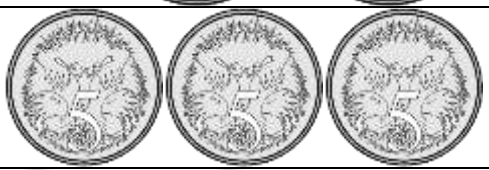	= _____ c
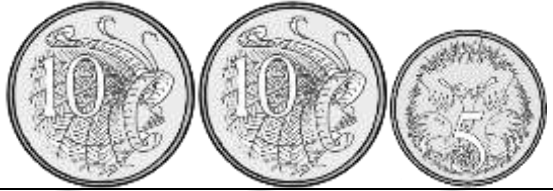	= _____ c
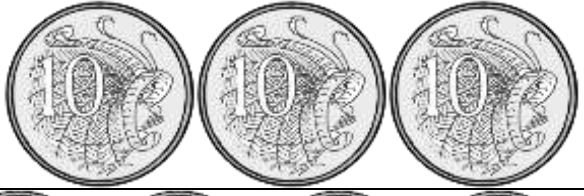	= _____ c
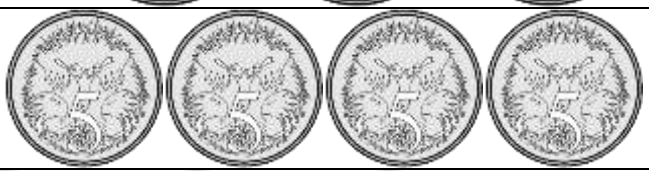	= _____ c
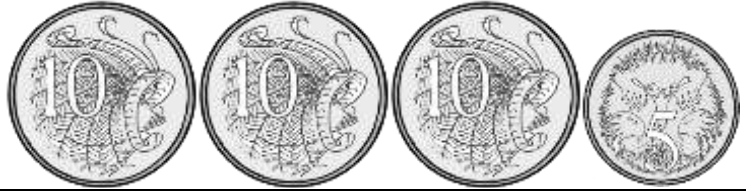	= _____ c

Free Math sheets, Math games and Math help
MATH-SALAMANDERS.COM

Name Date

COUNTING 5 AND 10 CENT COINS SHEET 1 ANSWERS

Count the 5 and 10 cent coins. Work out the amounts in cents.

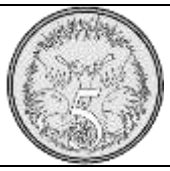	= 5 c
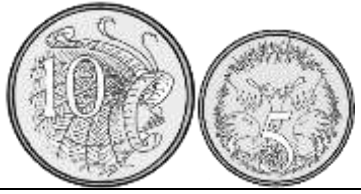	= 15 c
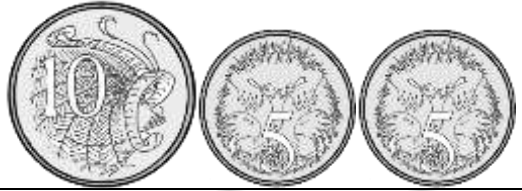	= 20 c
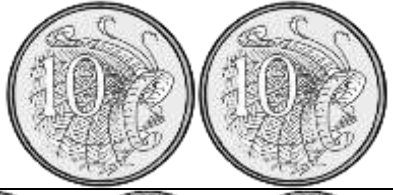	= 20 c
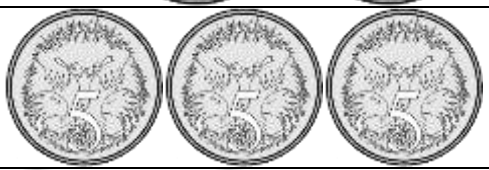	= 15 c
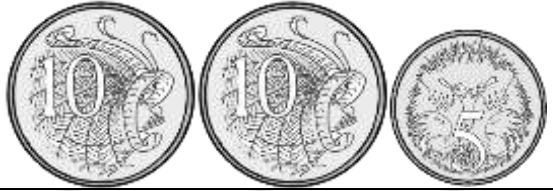	= 25 c
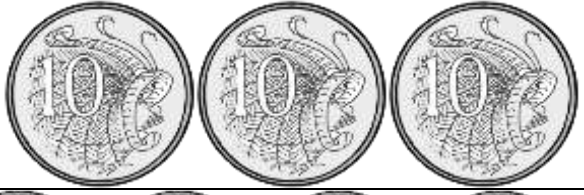	= 30 c
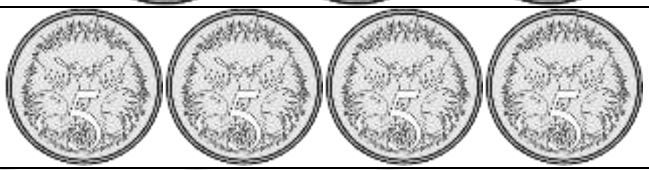	= 20 c
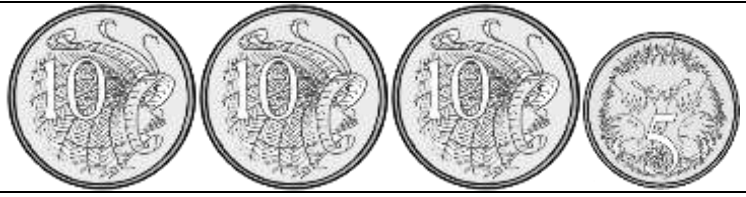	= 35 c

Free Math sheets, Math games and Math help
MATH-SALAMANDERS.COM