Name Date

# COUNTING 5 AND 10 CENT COINS SHEET 2

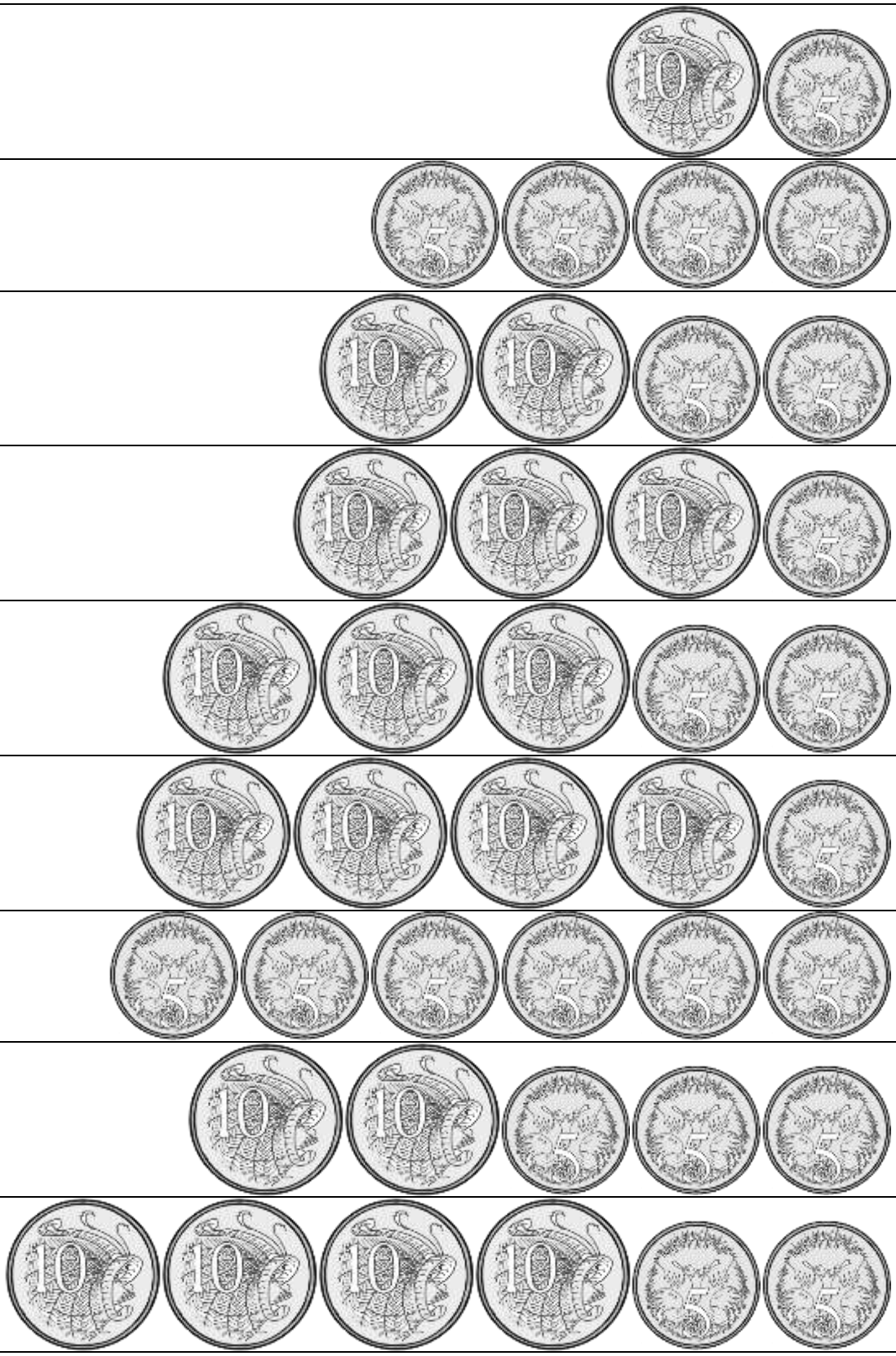

Count the 5 and 10 cent coins. Work out the amounts in cents.

= _____ c

= _____ c

= _____ c

= _____ c

= _____ c

= _____ c

= _____ c

= _____ c

= _____ c

Free Math sheets, Math games and Math help
MATH-SALAMANDERS.COM

Name Date

# COUNTING 5 AND 10 CENT COINS SHEET 2 ANSWERS

Count the 5 and 10 cent coins. Work out the amounts in cents.

| | |
|---|---|
| 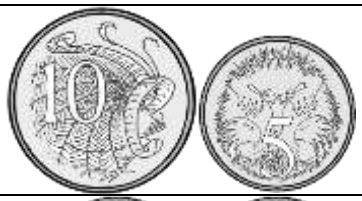 | = 15 c |
| 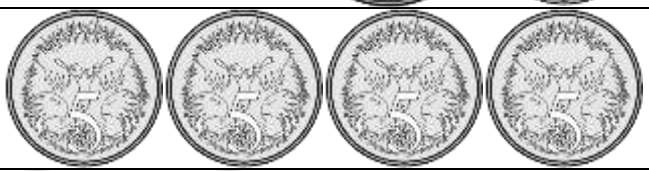 | = 20 c |
| 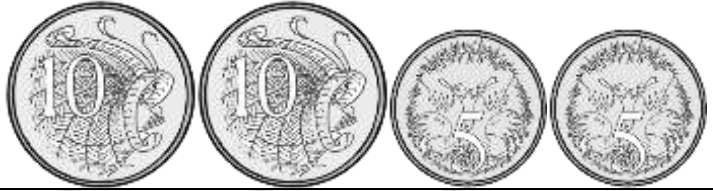 | = 30 c |
| 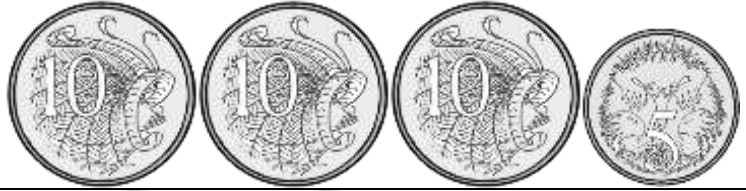 | = 35 c |
| 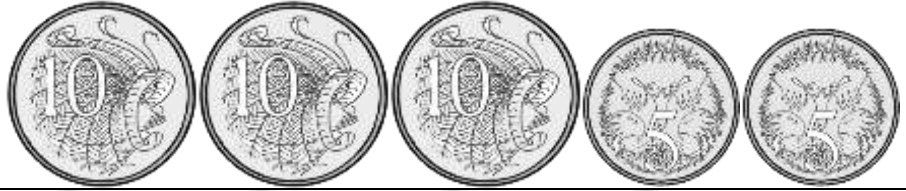 | = 40 c |
| 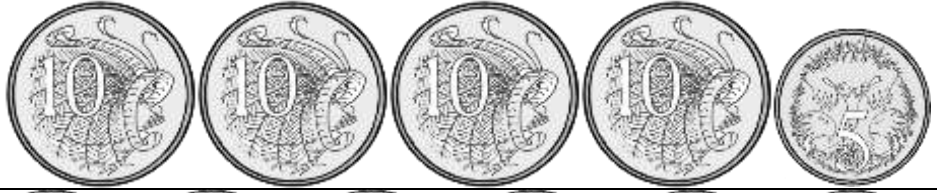 | = 45 c |
| 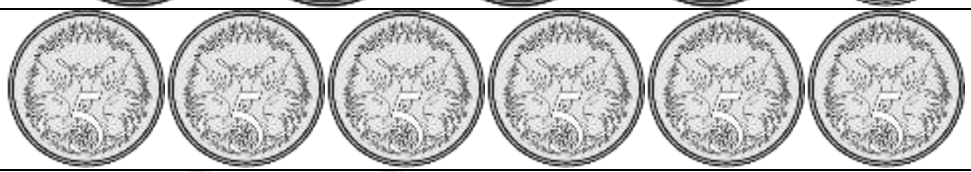 | = 30 c |
| 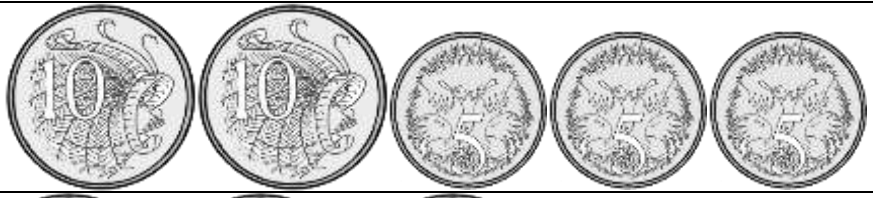 | = 35 c |
| 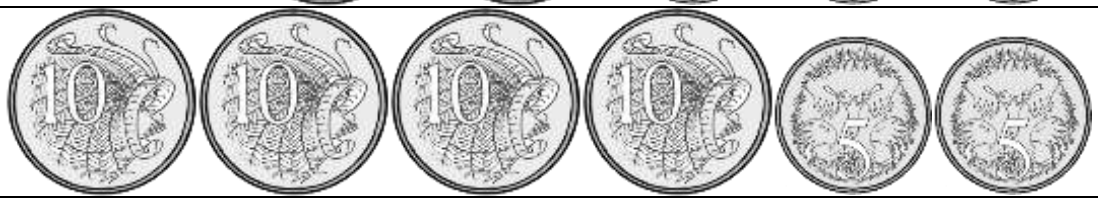 | = 50 c |

Free Math sheets, Math games and Math help
MATH-SALAMANDERS.COM