Name Date

COUNTING 5 AND 10 CENT COINS SHEET 3

Count the 5 and 10 cent coins. Work out the amounts in cents.

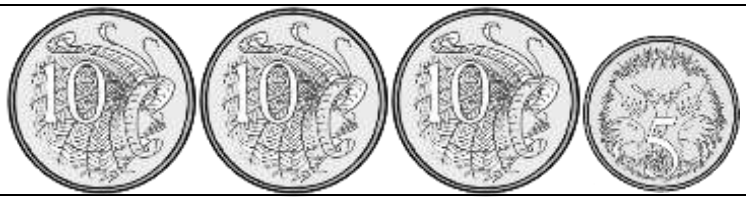

= _____ c

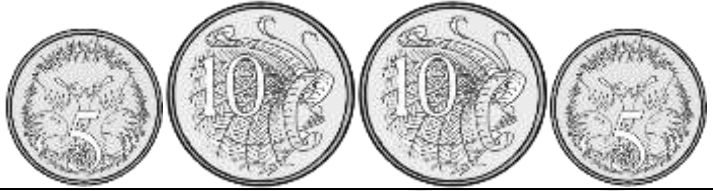

= _____ c

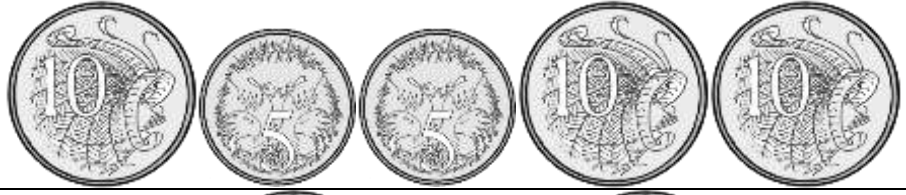

= _____ c

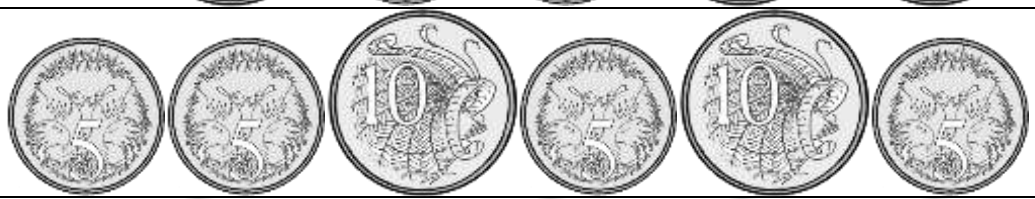

= _____ c

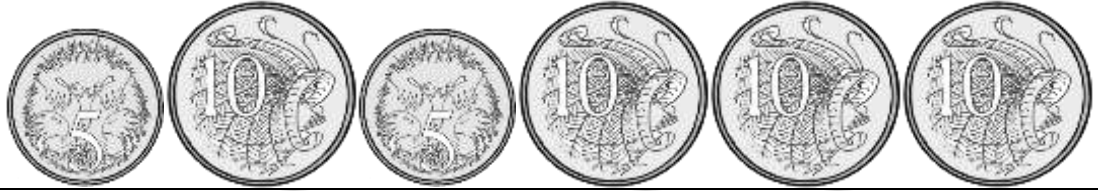

= _____ c

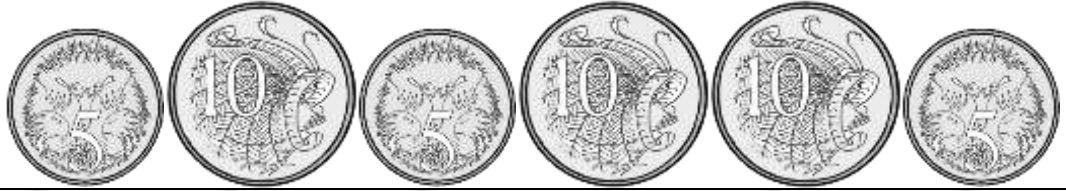

= _____ c

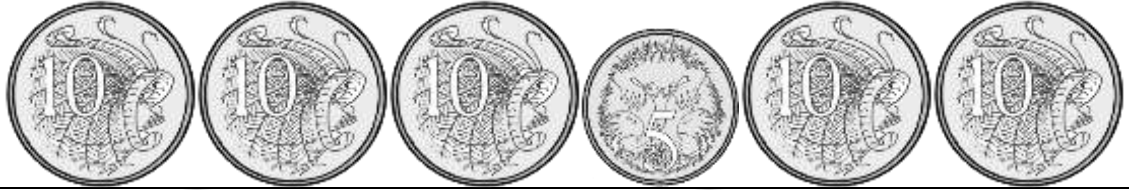

= _____ c

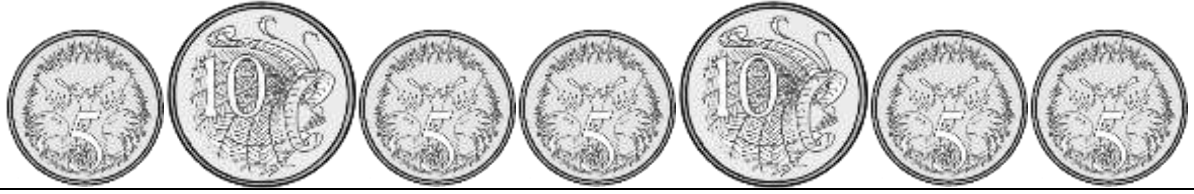

= _____ c

Free Math sheets, Math games and Math help
MATH-SALAMANDERS.COM

Name Date

COUNTING 5 AND 10 CENT COINS SHEET 3 ANSWERS

Count the 5 and 10 cent coins. Work out the amounts in cents.

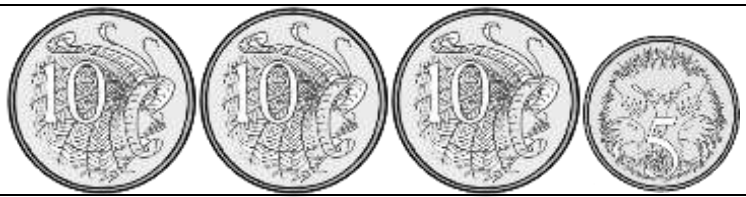

= 35 c

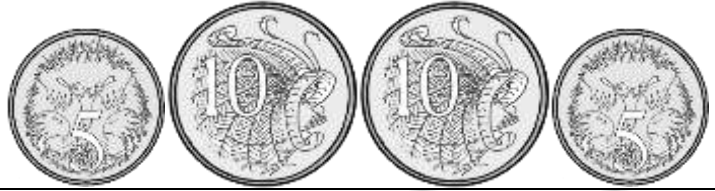

= 30 c

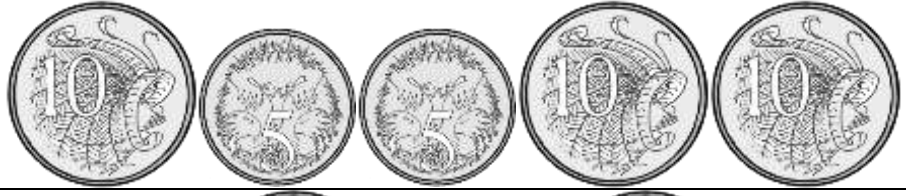

= 40 c

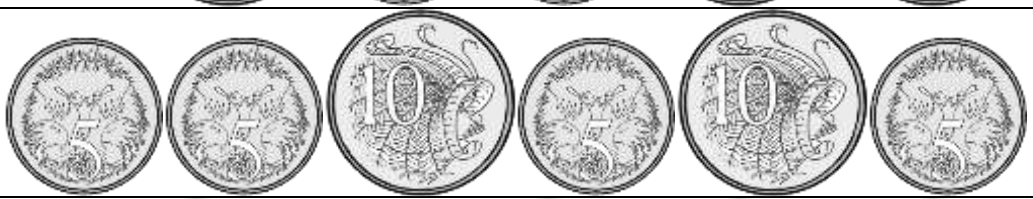

= 40 c

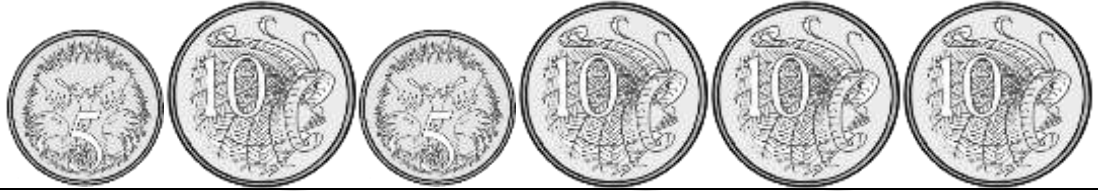

= 50 c

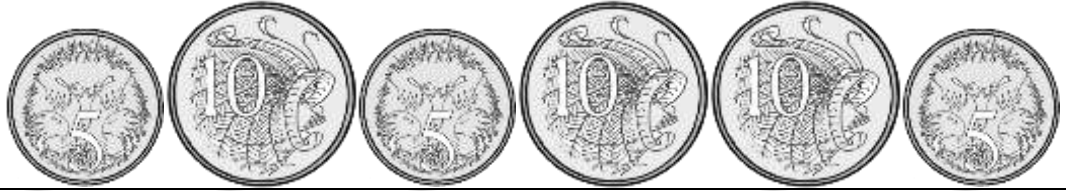

= 45 c

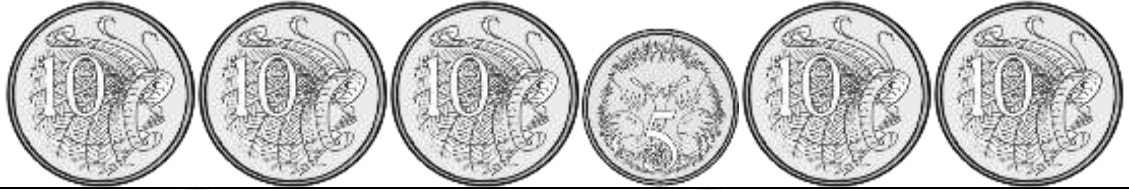

= 55 c

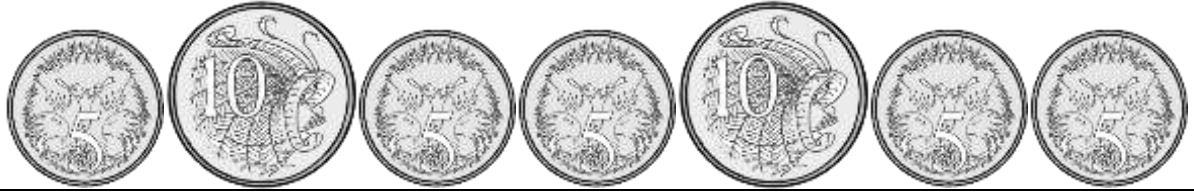

= 45 c

Free Math sheets, Math games and Math help
MATH-SALAMANDERS.COM