Name Date

COUNTING 5 AND 10 CENT COINS SHEET 4

Count the 5 and 10 cent coins. Work out the amounts in cents.

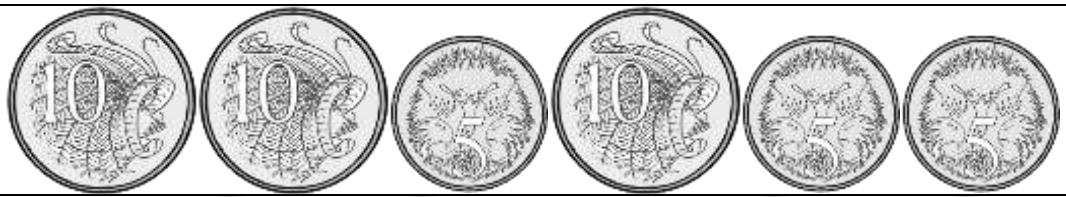

= _____ c

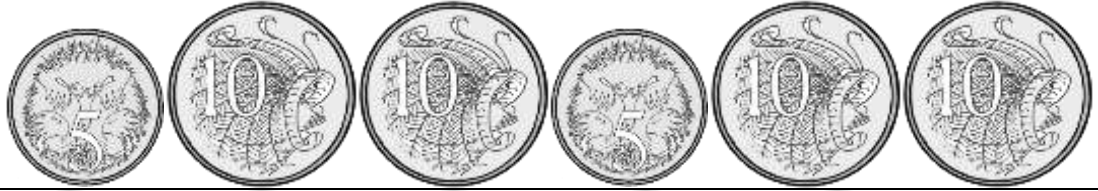

= _____ c

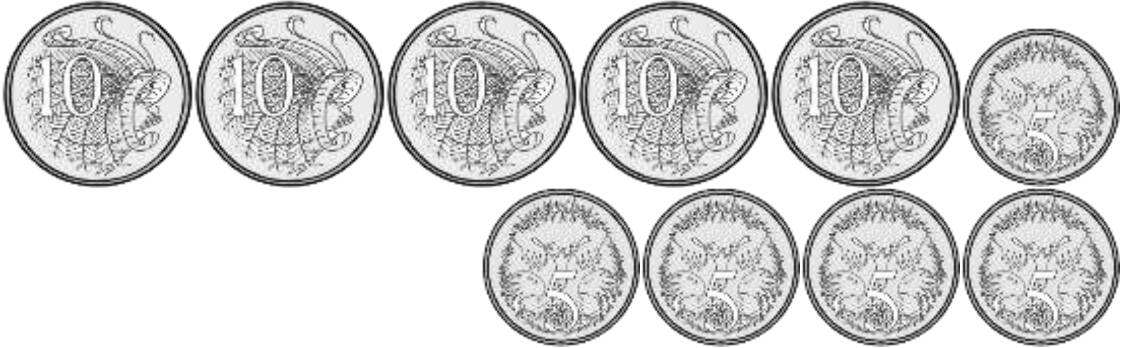

= _____ c

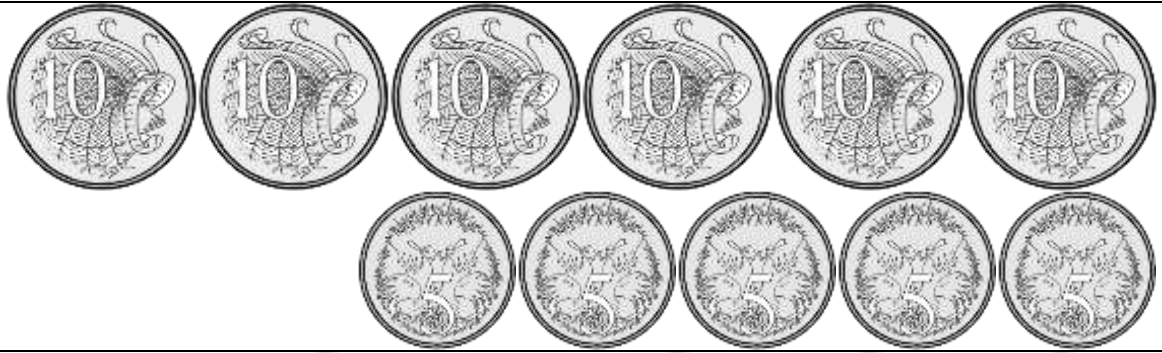

= _____ c

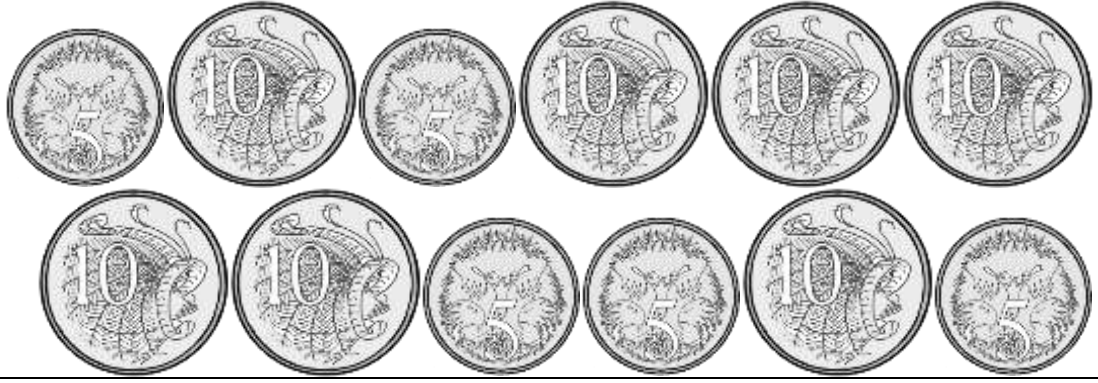

= _____ c

Free Math sheets, Math games and Math help
MATH-SALAMANDERS.COM

Name Date

COUNTING 5 AND 10 CENT COINS SHEET 4 ANSWERS

Count the 5 and 10 cent coins. Work out the amounts in cents.

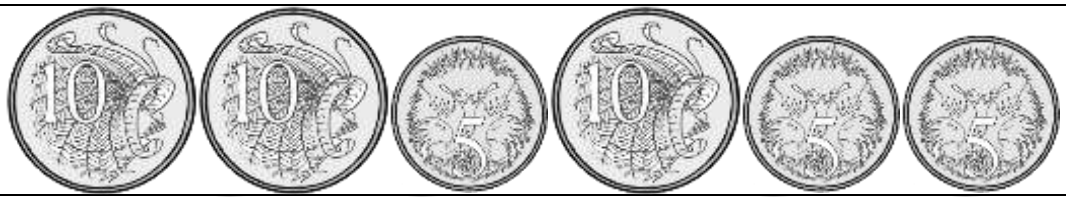

= 45 c

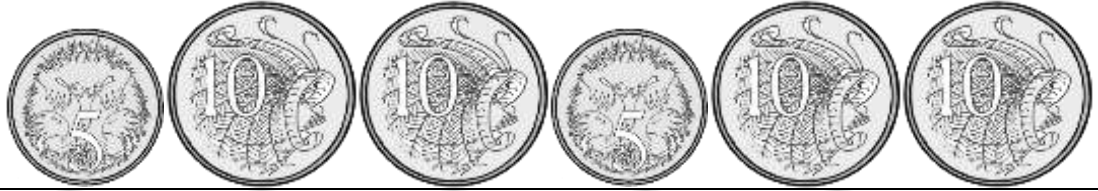

= 50 c

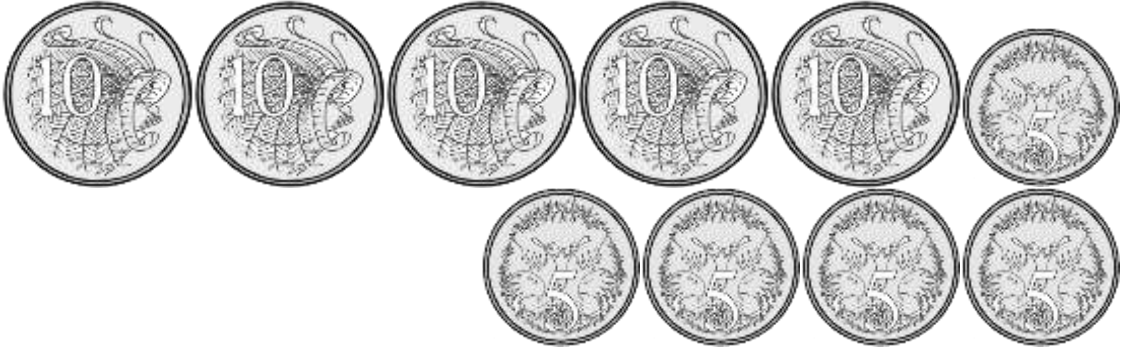

= 75 c

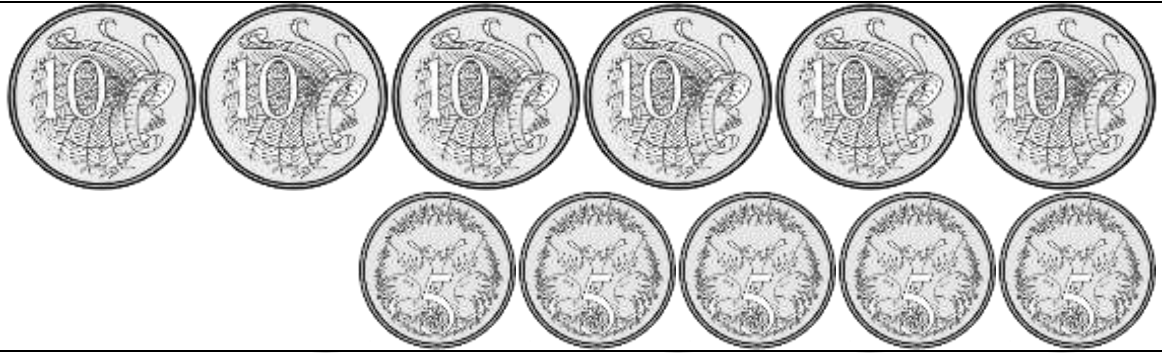

= 85 c

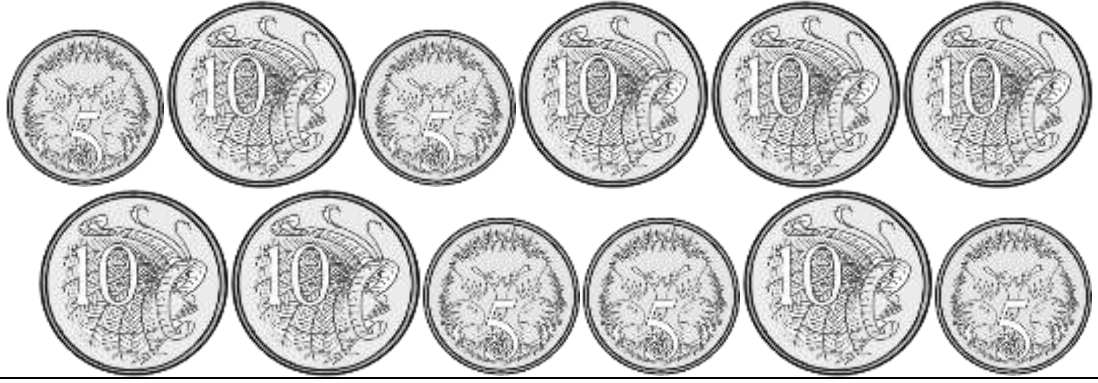

= 95 c