Name Date

COUNTING MONEY TO $10 SHEET 2

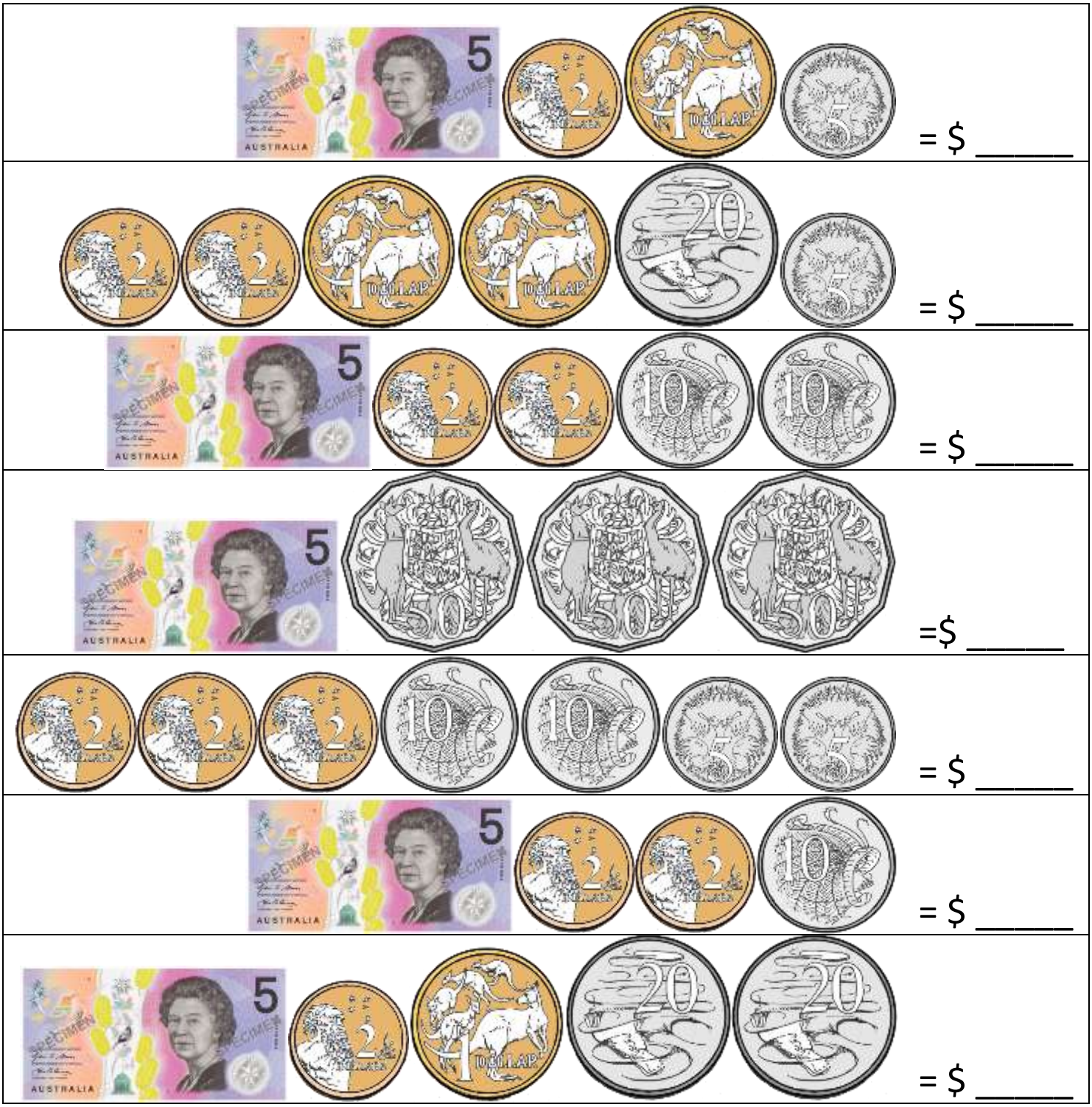

Work out the money amounts in each row.

Free Math sheets, Math games and Math help
MATH-SALAMANDERS.COM

Name Date

COUNTING MONEY TO $10 SHEET 2 ANSWERS

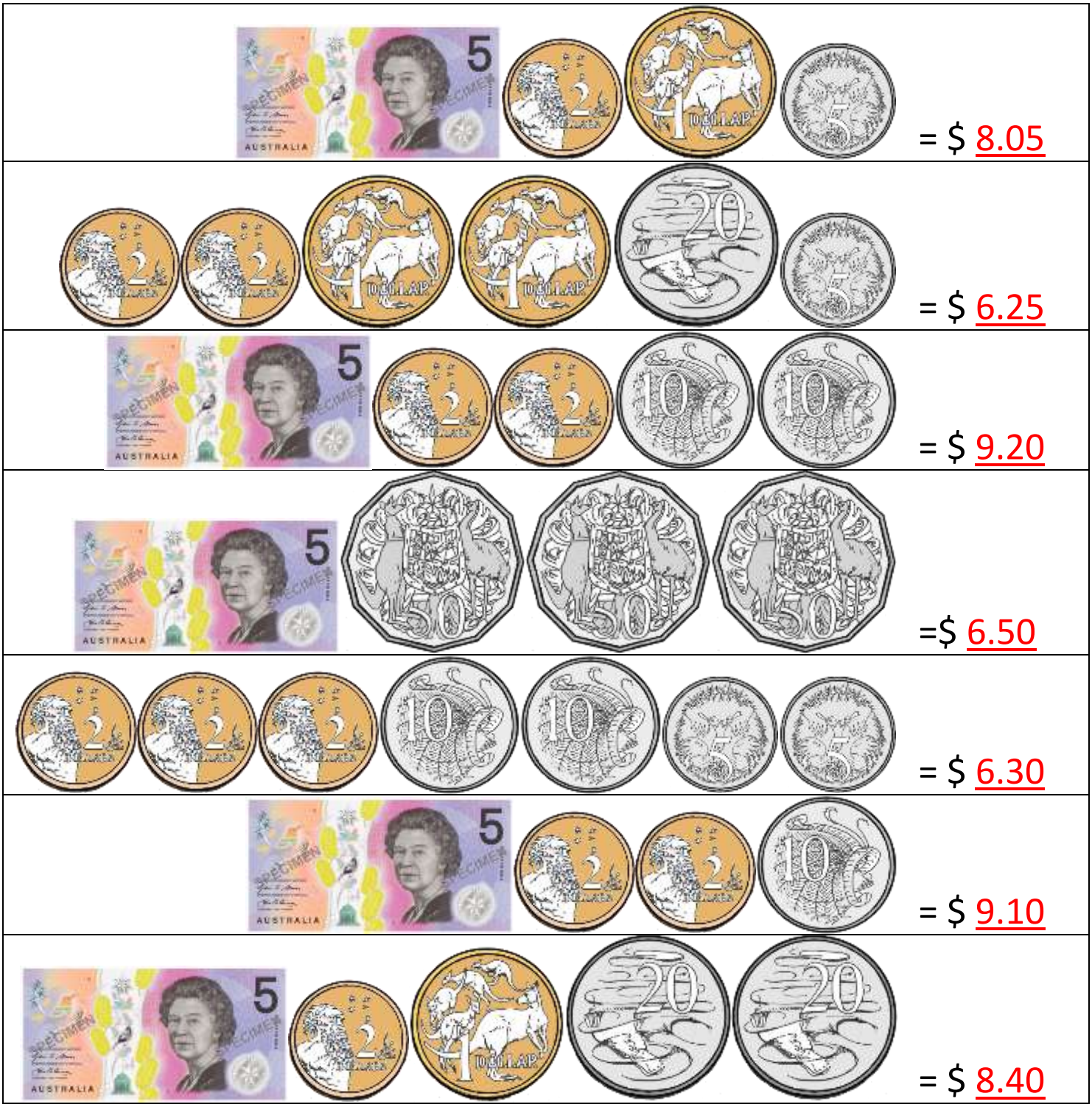

Work out the money amounts in each row.

= $ 8.05

= $ 6.25

= $ 9.20

=$ 6.50

= $ 6.30

= $ 9.10

= $ 8.40

Free Math sheets, Math games and Math help
MATH-SALAMANDERS.COM