Name Date

COUNTING MONEY TO $5 SHEET 1

Count the coins and work out the amounts in dollars and cents.

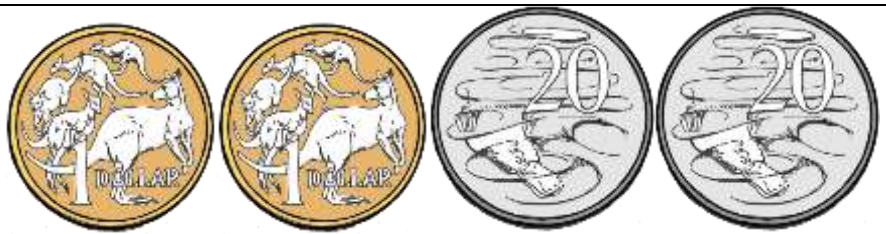

= $ _____

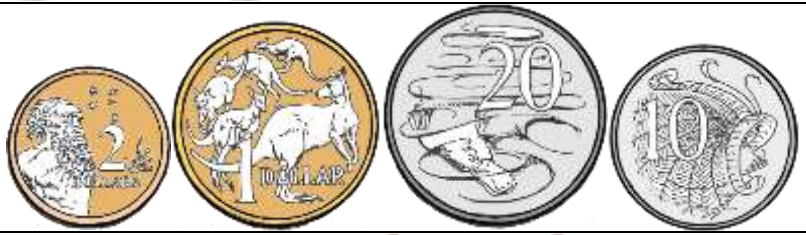

= $ _____

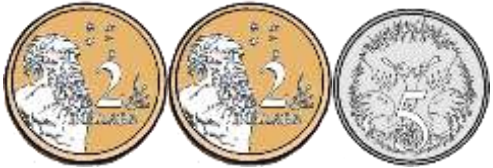

= $ _____

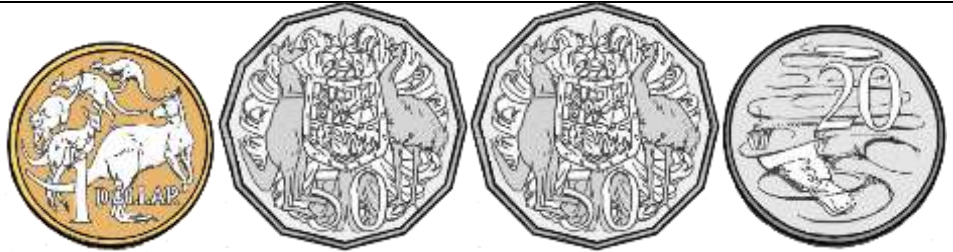

=$ _____

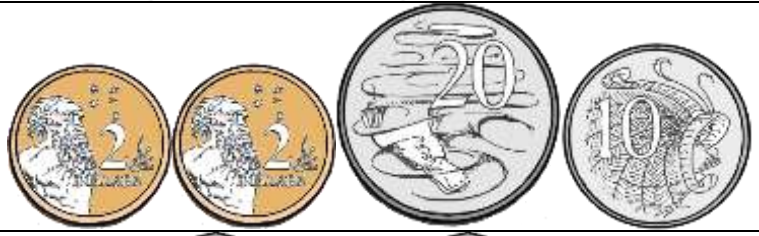

= $ _____

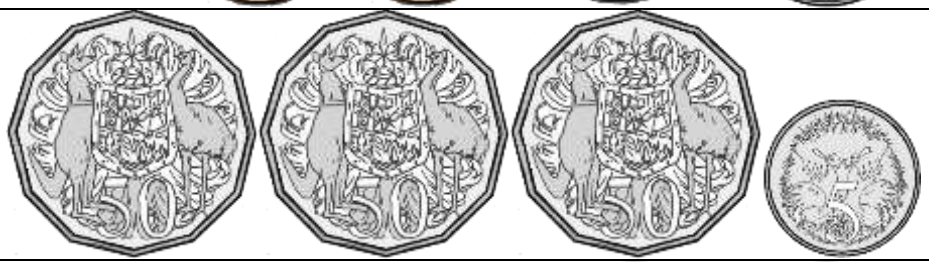

= $ _____

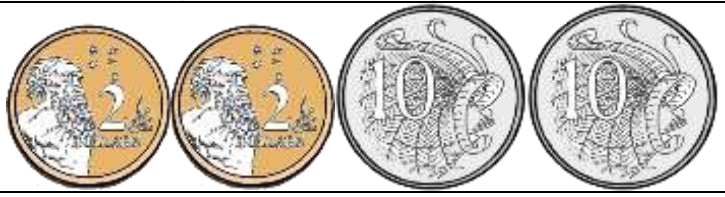

= $ _____

Free Math sheets, Math games and Math help
MATH-SALAMANDERS.COM

Name Date

COUNTING MONEY TO $5 SHEET 1 ANSWERS

Count the coins and work out the amounts in dollars and cents.

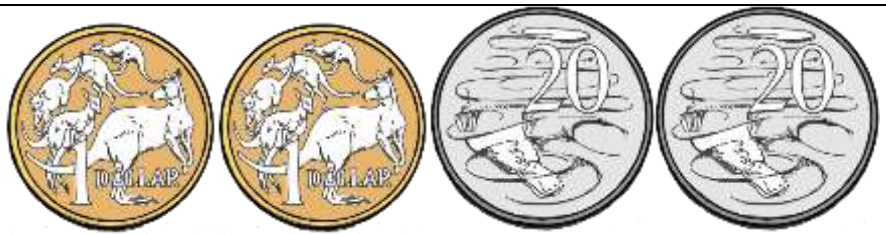

= $ 2.40

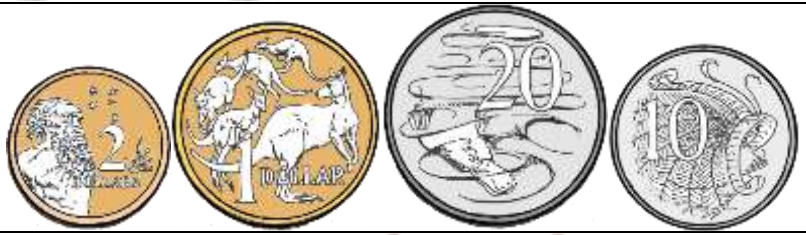

= $ 3.30

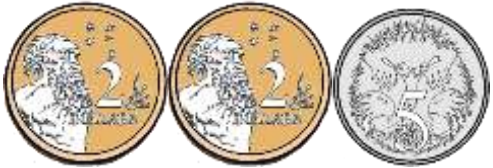

= $ 4.05

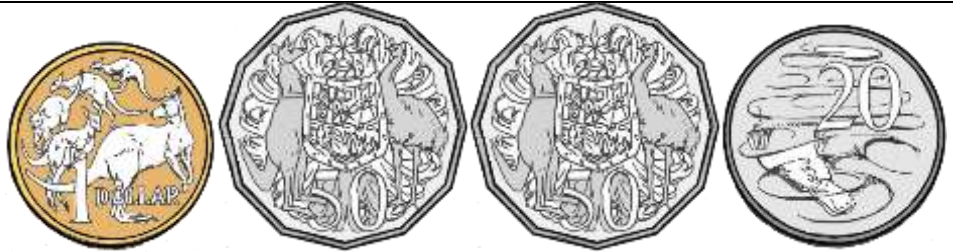

=$ 2.20

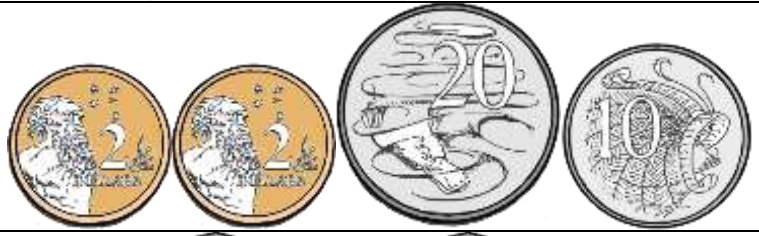

= $ 4.30

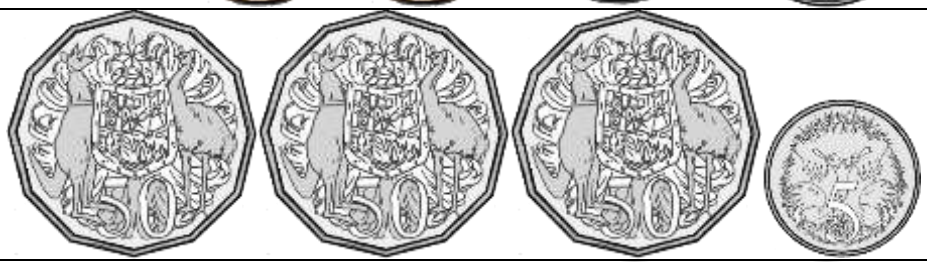

= $ 1.55

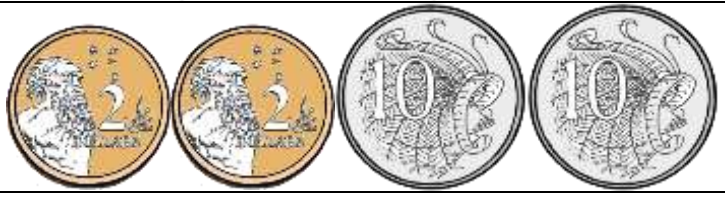

= $ 4.20

Free Math sheets, Math games and Math help
MATH-SALAMANDERS.COM