Name Date

COUNTING 5, 10 AND 20 CENT COINS SHEET 3

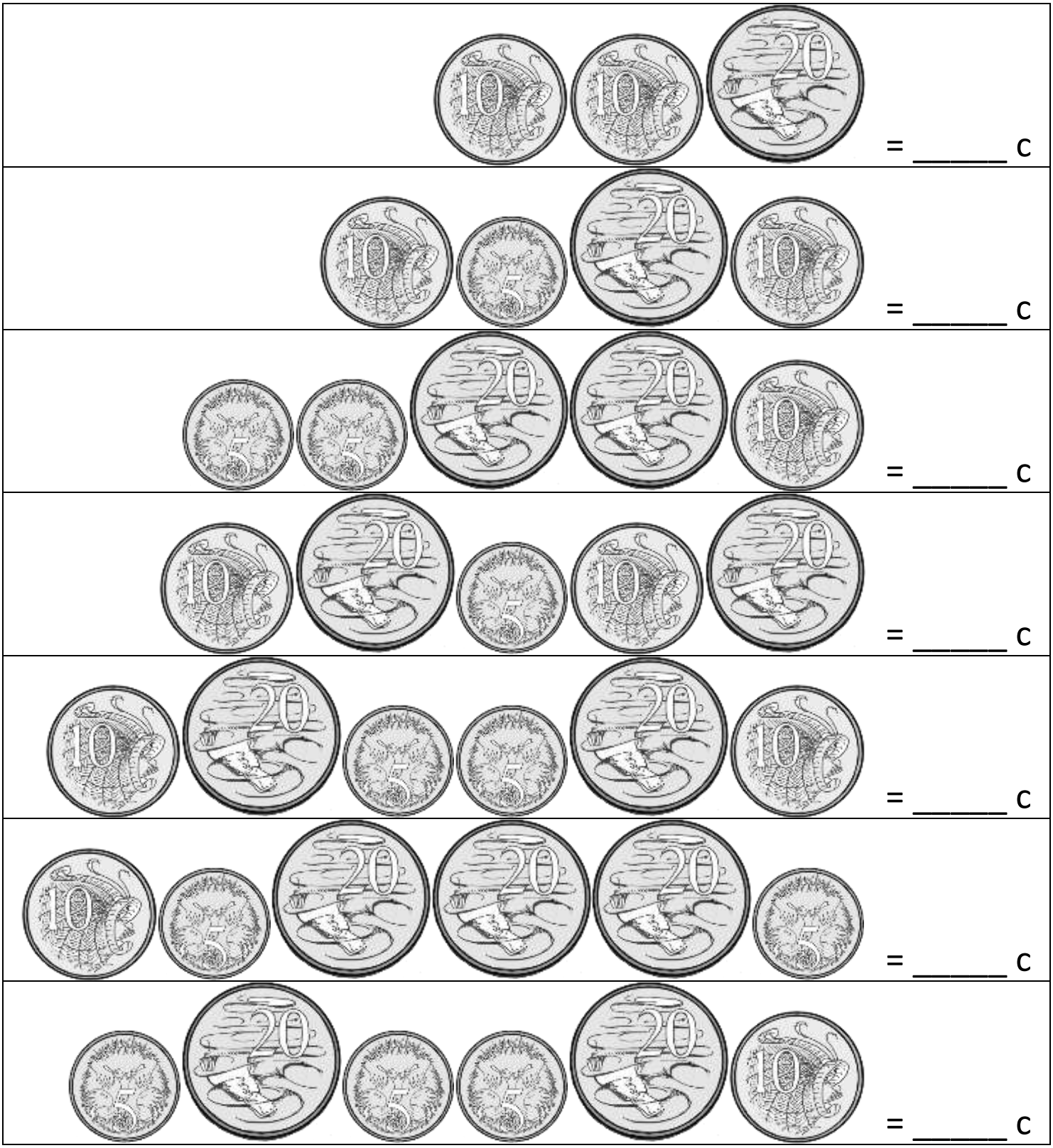

Count the 5, 10 and 20 cent coins. Work out the amounts in cents.

Free Math sheets, Math games and Math help
MATH-SALAMANDERS.COM

Name Date

COUNTING 5, 10 AND 20 CENT COINS SHEET 3 ANSWERS

Count the 5, 10 and 20 cent coins. Work out the amounts in cents.

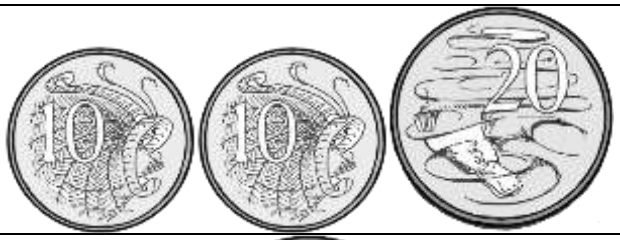

= 40 c

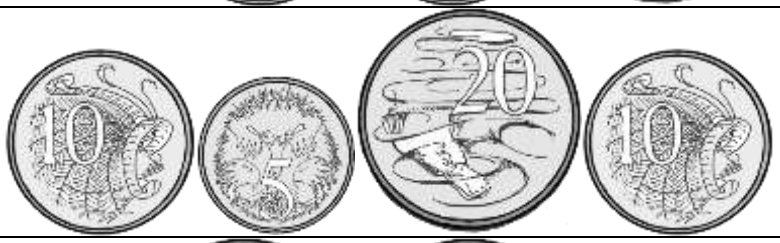

= 45 c

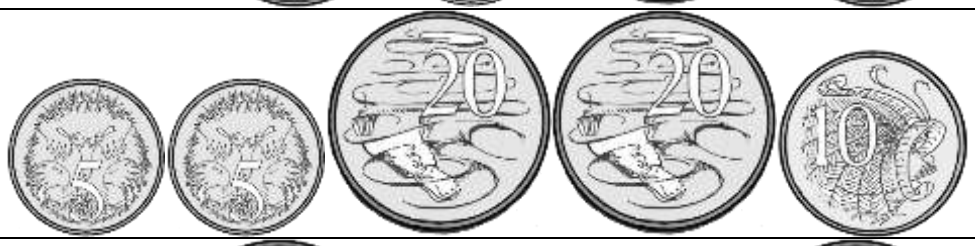

= 60 c

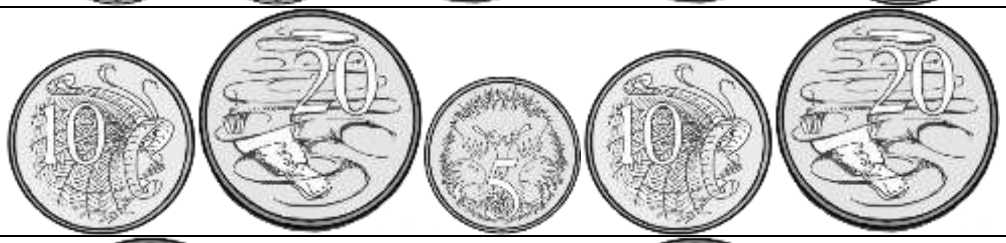

= 65 c

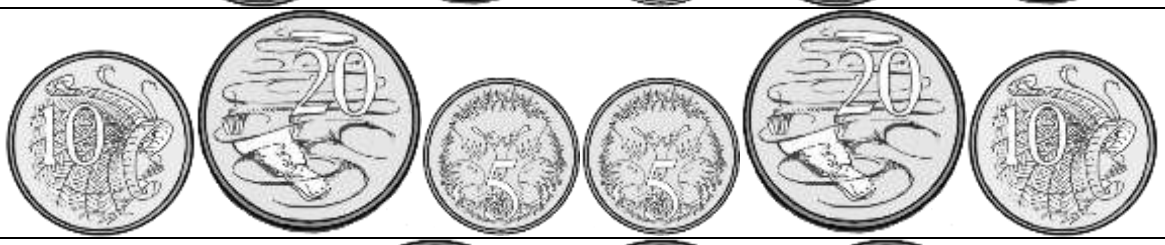

= 70 c

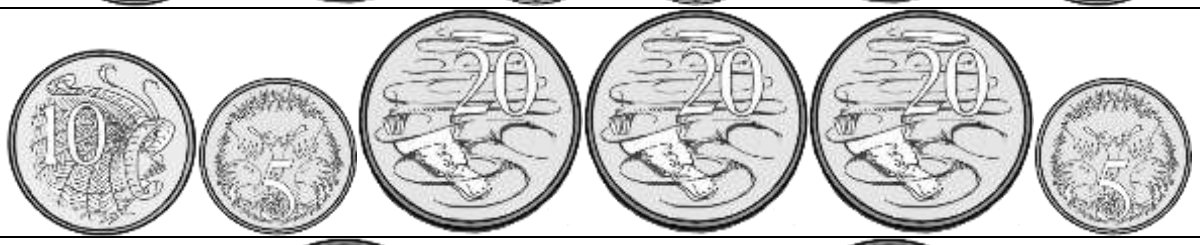

= 80 c

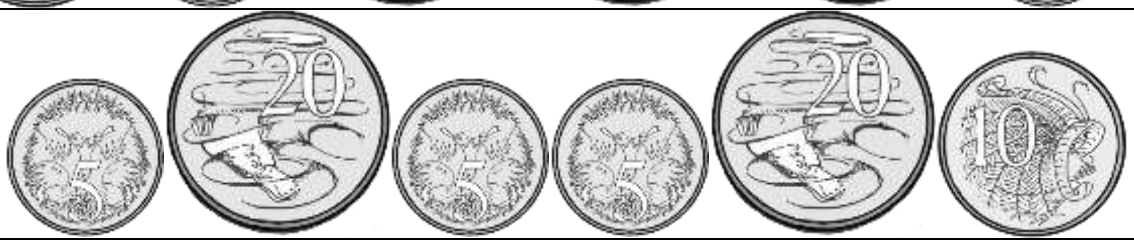

= 65 c