Name Date

COUNTING MONEY TO $1 SHEET 2

Count the coins and work out the amounts in cents.

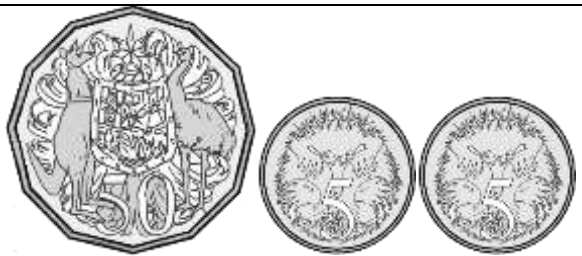

= _____ c

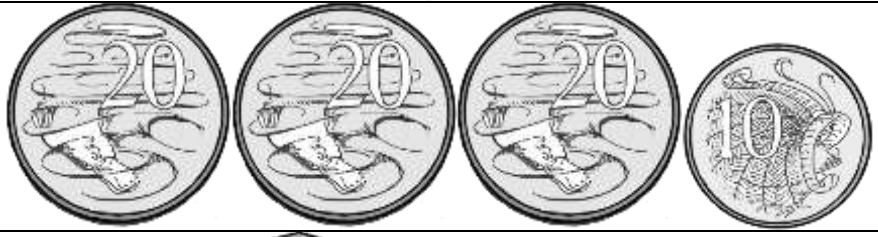

= _____ c

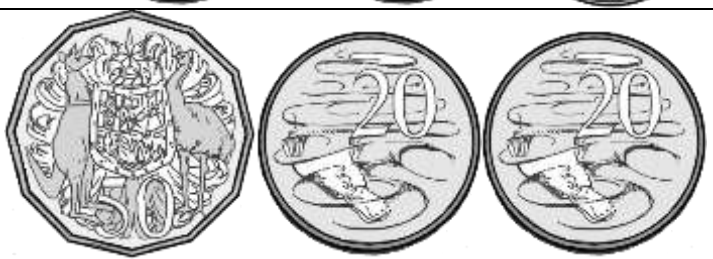

= _____ c

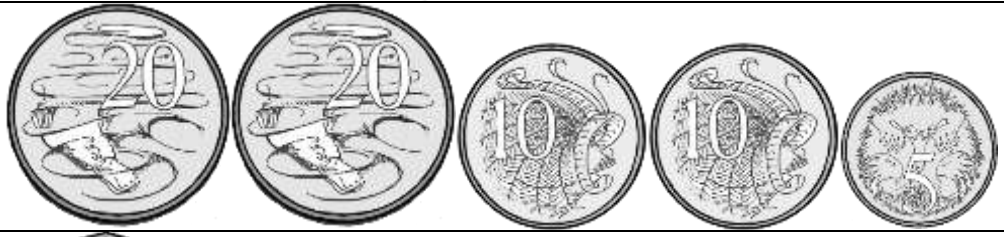

= _____ c

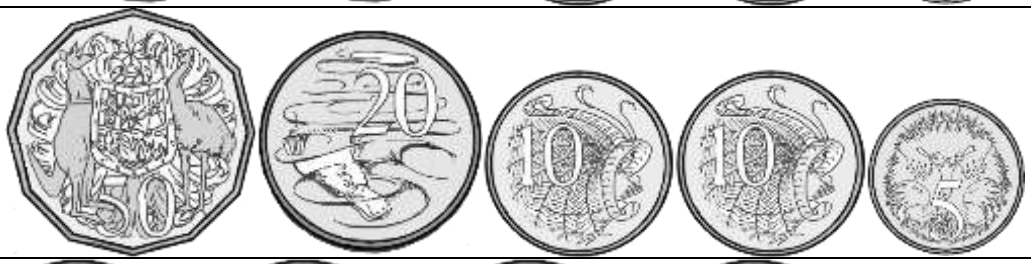

= _____ c

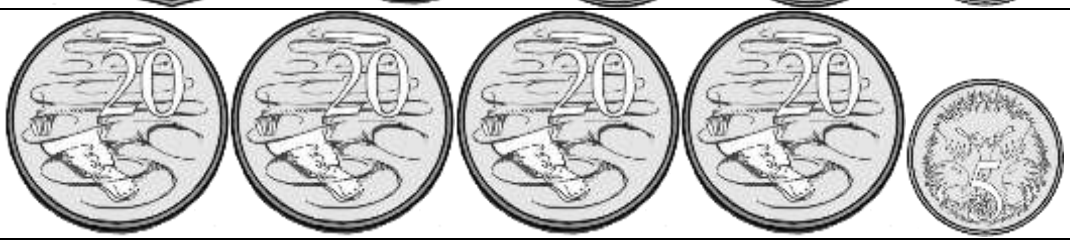

= _____ c

Free Math sheets, Math games and Math help
MATH-SALAMANDERS.COM

Name Date

COUNTING MONEY TO $1 SHEET 2 ANSWERS

Count the coins and work out the amounts in cents.

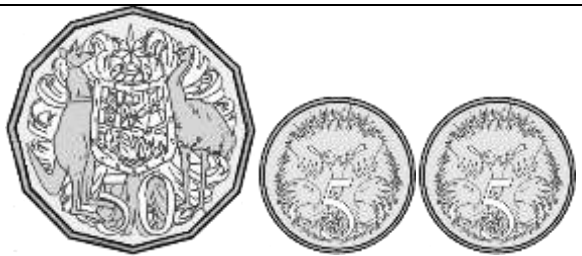

= 60 c

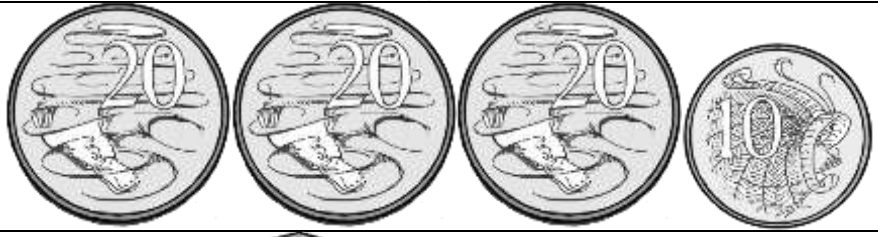

= 70 c

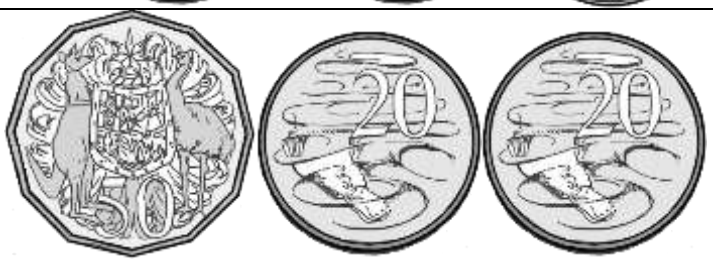

= 90 c

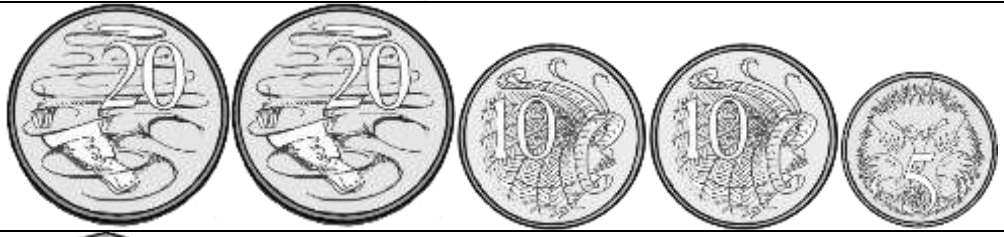

= 65 c

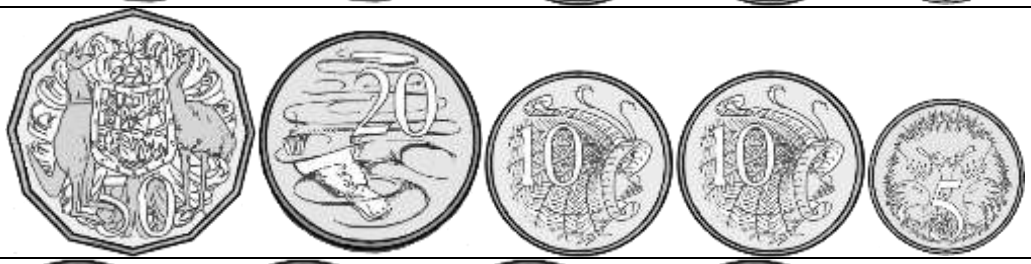

= 95 c

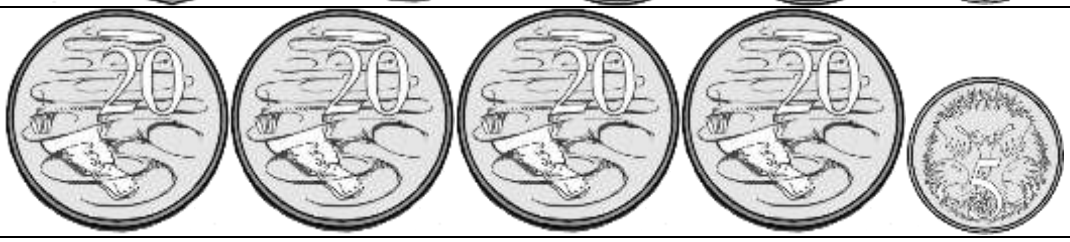

= 85 c

Free Math sheets, Math games and Math help
MATH-SALAMANDERS.COM