Name Date

COUNTING MONEY TO $1 SHEET 3

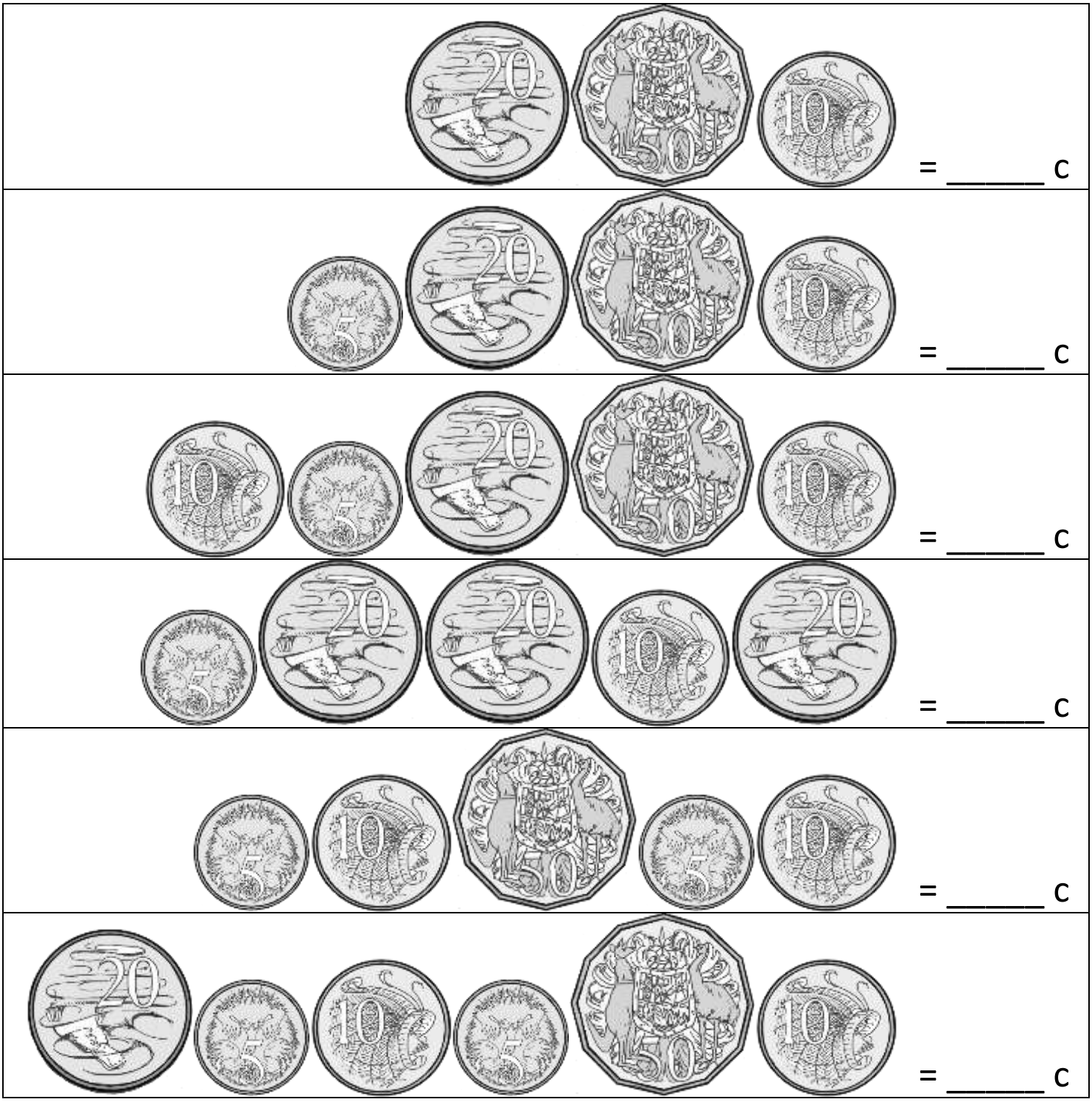

Count the coins and work out the amounts in cents.

Free Math sheets, Math games and Math help
MATH-SALAMANDERS.COM

Name Date

COUNTING MONEY TO $1 SHEET 3 ANSWERS

Count the coins and work out the amounts in cents.

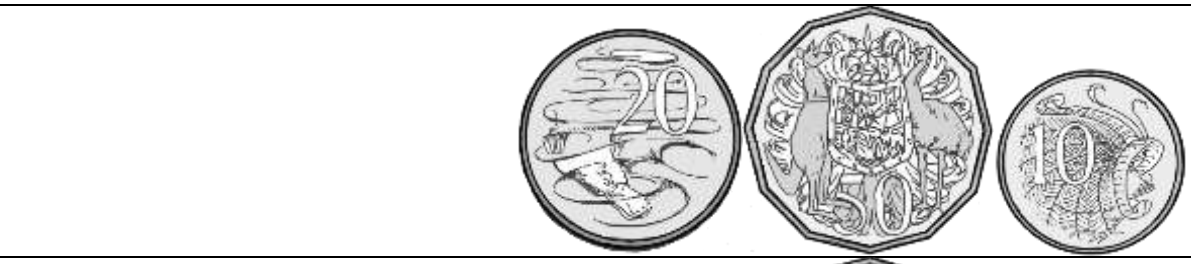

= 80 c

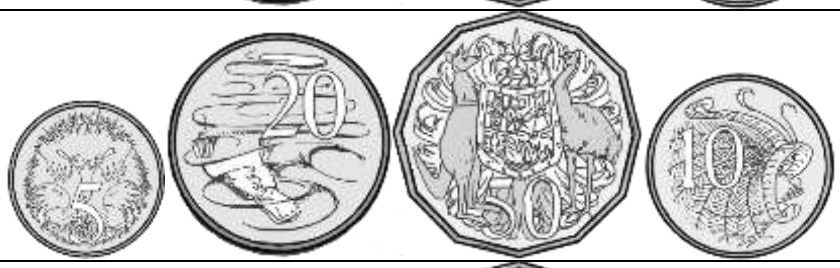

= 85 c

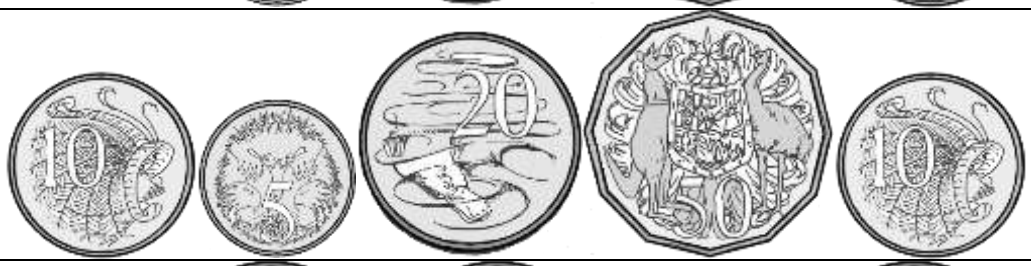

= 95 c

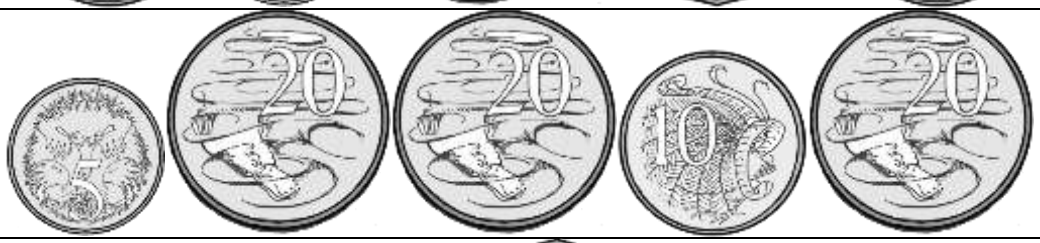

= 75 c

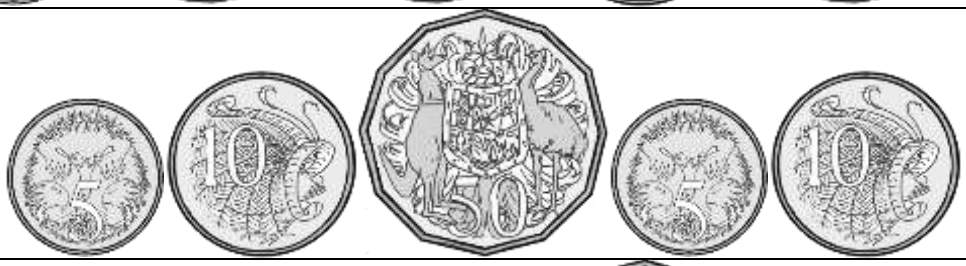

= 80 c

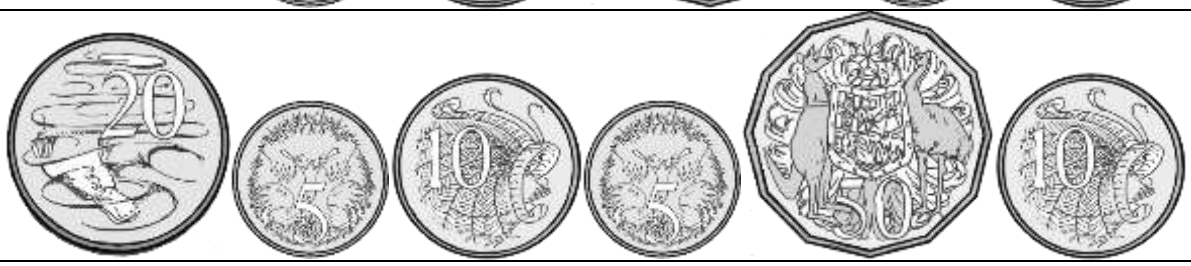

= 100 c

(or $1)