Name Date

COUNTING TOONIES SHEET 2

Count the toonies. Work out the amounts in dollars.

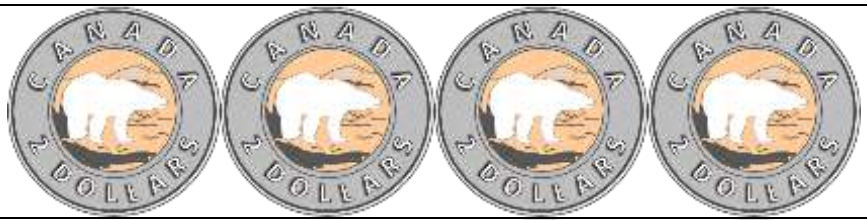	= $____
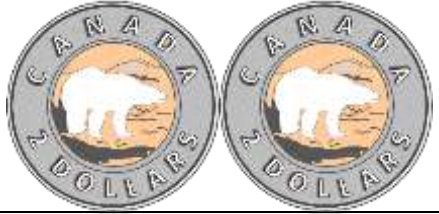	= $____
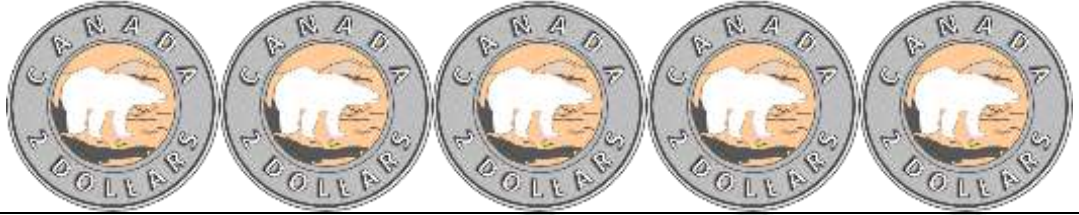	= $____
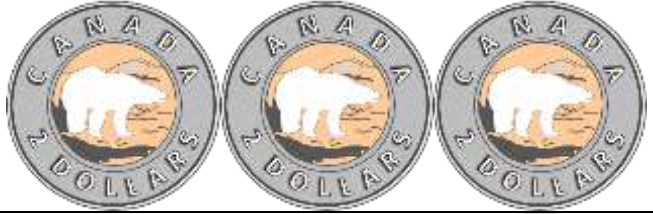	= $____
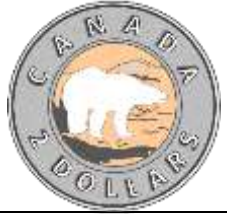	= $____
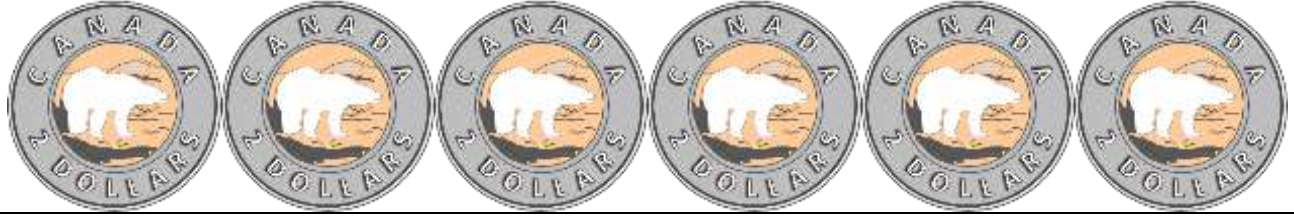	= $____

Fill in the correct amounts

____ toonies makes $8

____ toonies makes $4

____ toonies makes $10

____ toonies makes $12

Free Math Sheets, Math Games and Math Help
MATH-SALAMANDERS.COM

Name Date

COUNTING TOONIES SHEET 2 ANSWERS

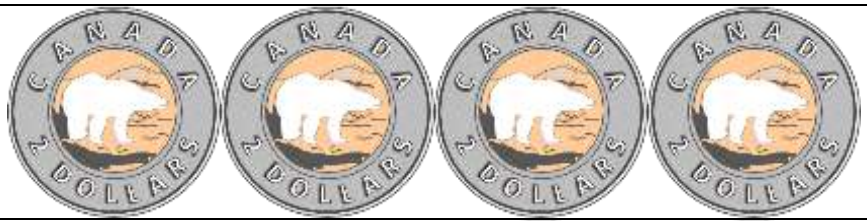	= $8
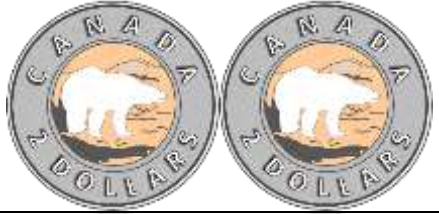	= $4
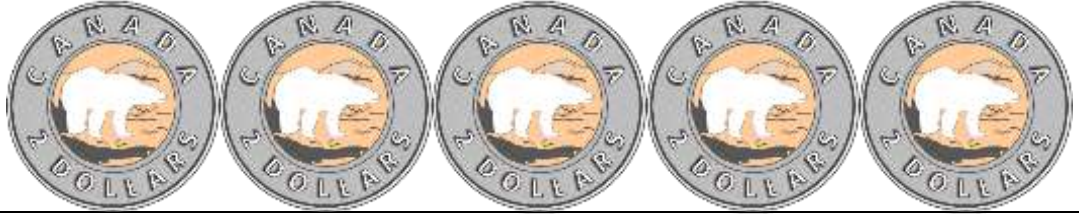	= $10
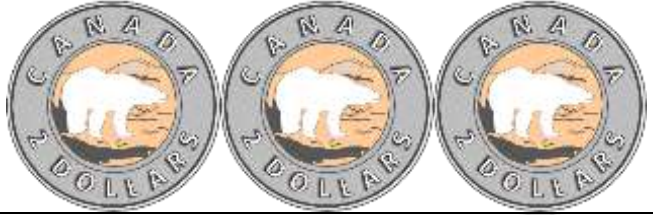	= $6
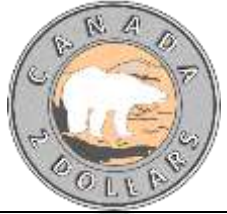	= $2
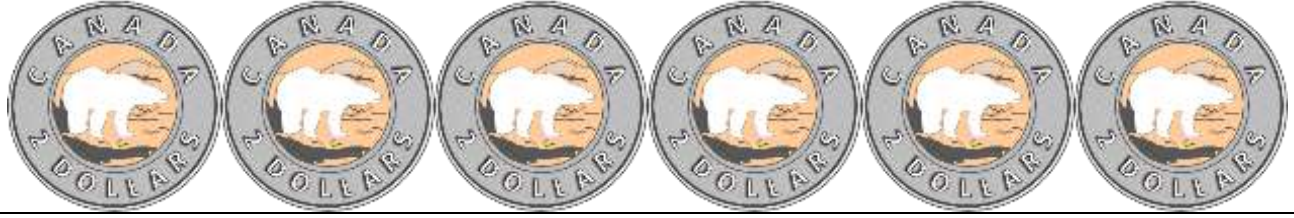	= $12

Fill in the correct amounts

4 toonies makes $8

2 toonies makes $4

5 toonies makes $10

6 toonies makes $12

Free Math Sheets, Math Games and Math Help
MATH-SALAMANDERS.COM