Name Date

COUNTING COINS TO $5 SHEET 2

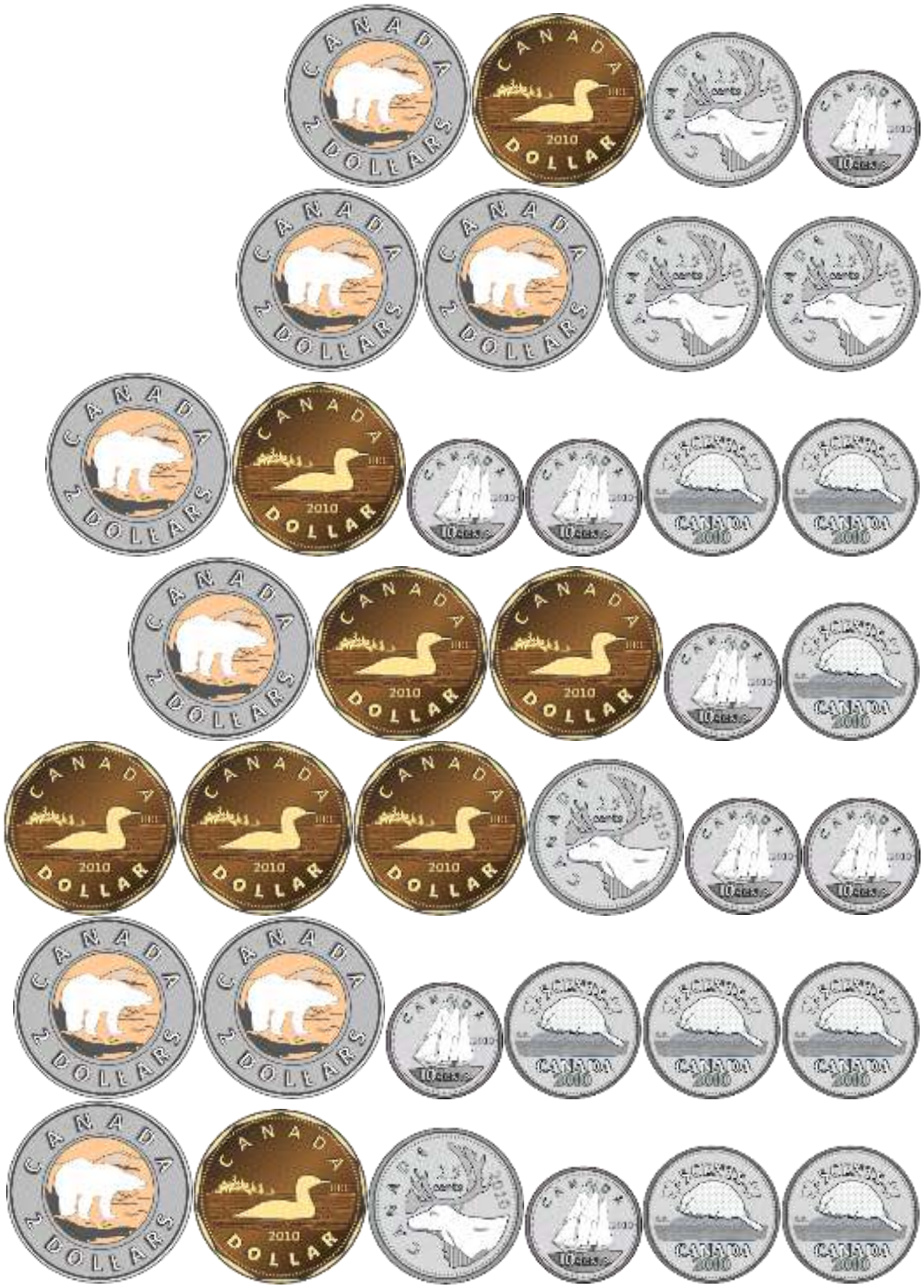

Count the coins. Work out the amounts in dollars.

$ _____

$ _____

$ _____

$ _____

$ _____

$ _____

$ _____

Free Math Sheets, Math Games and Math Help
MATH-SALAMANDERS.COM

Name Date

COUNTING COINS TO $5 SHEET 2 ANSWERS

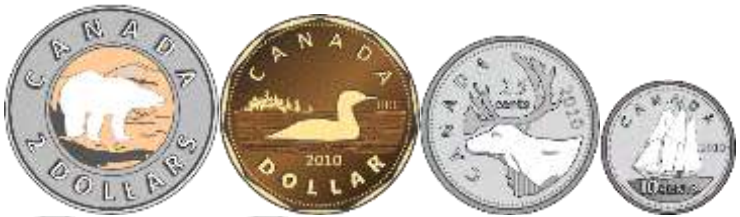

$ 3.35

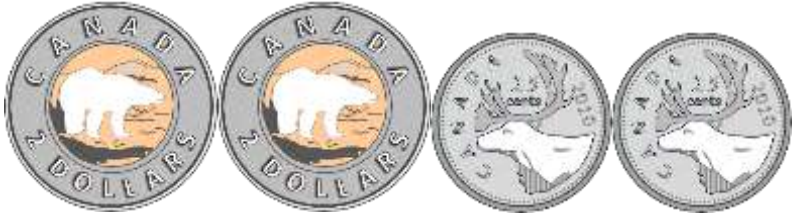

$ 4.50

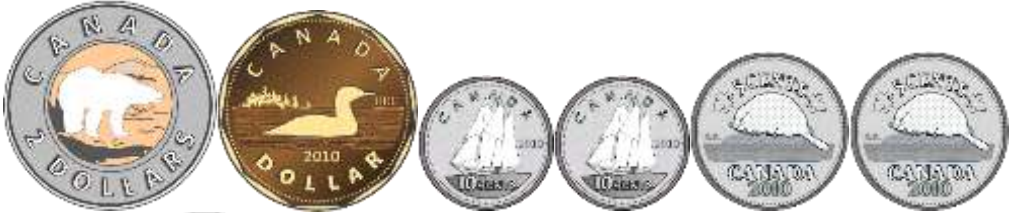

$ 3.30

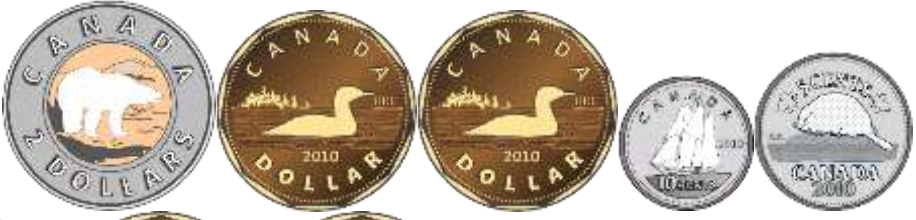

$ 4.15

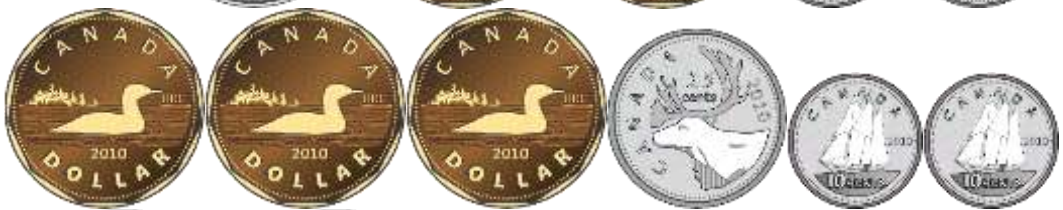

$ 3.45

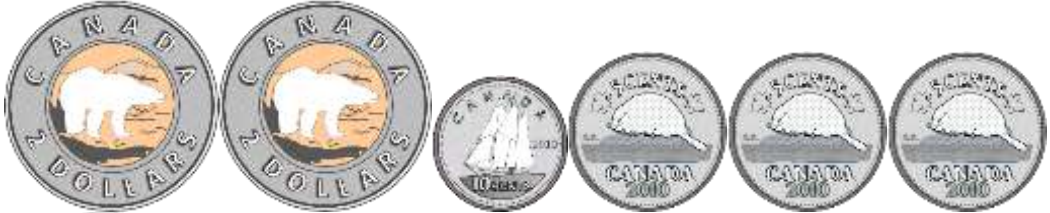

$ 4.25

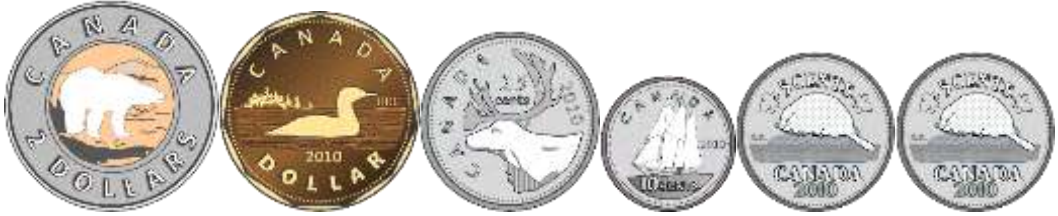

$ 3.45

Free Math Sheets, Math Games and Math Help
MATH-SALAMANDERS.COM