Name Date

COUNTING COINS TO $5 SHEET 4

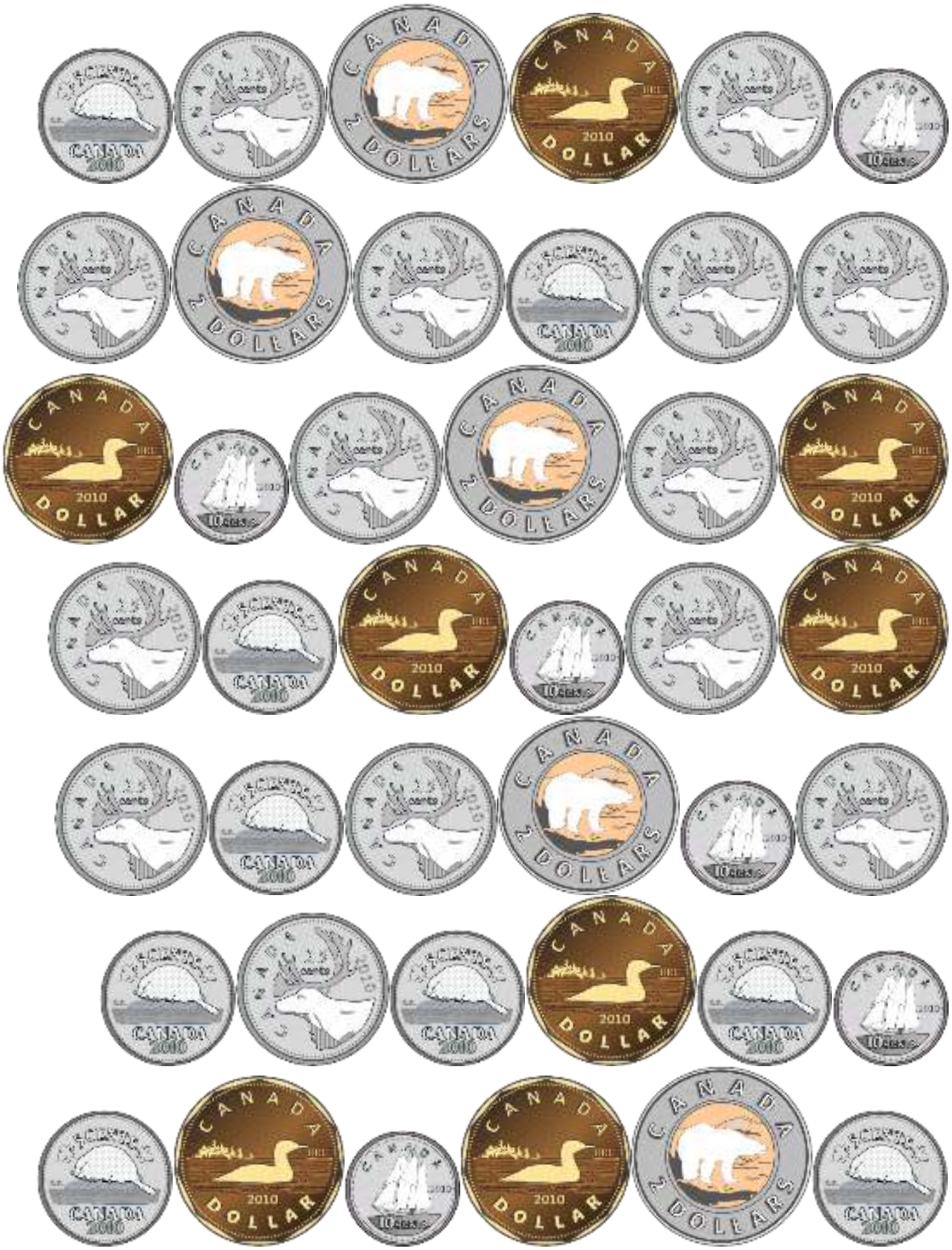

Count the coins. Work out the amounts in dollars.

$ _____

$ _____

$ _____

$ _____

$ _____

$ _____

$ _____

Free Math Sheets, Math Games and Math Help
MATH-SALAMANDERS.COM

Name Date

COUNTING COINS TO $5 SHEET 4 ANSWERS

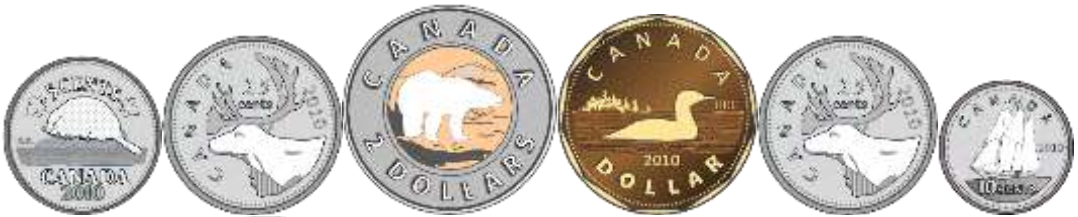

$ 3.65

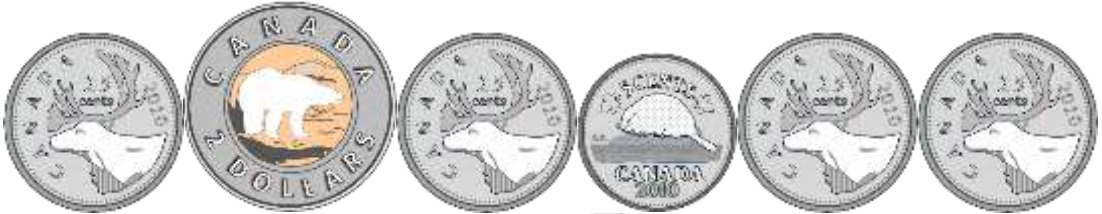

$ 3.05

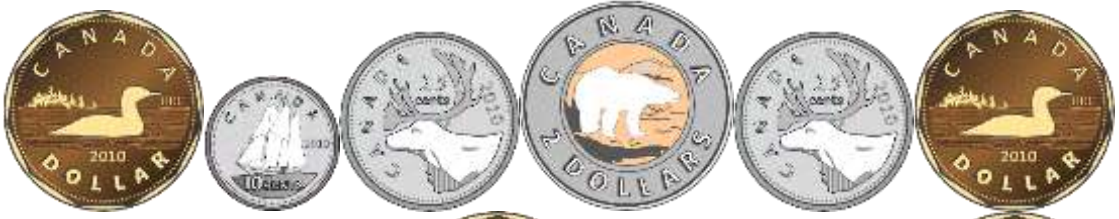

$ 4.60

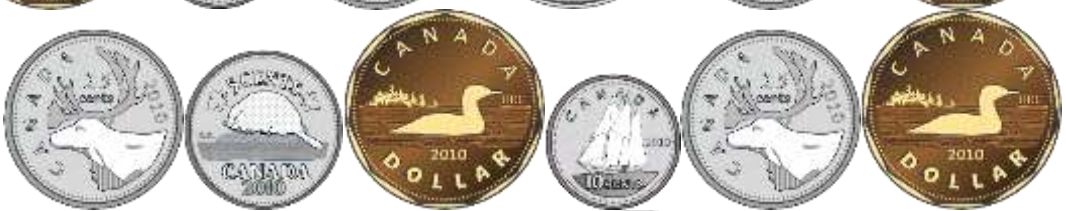

$ 2.65

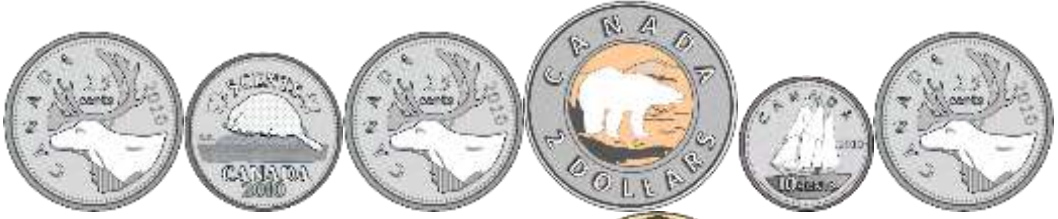

$ 2.90

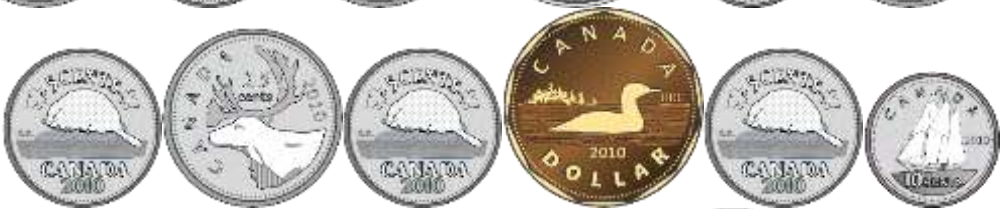

$ 1.50

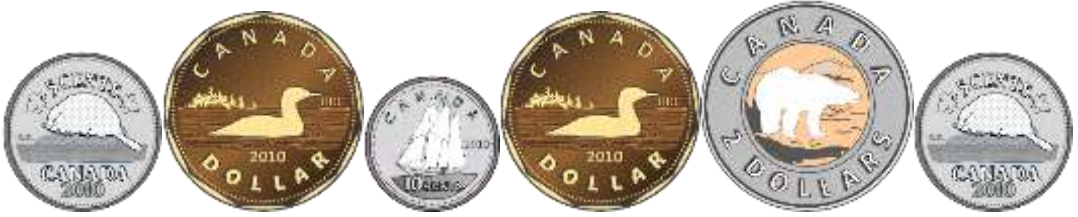

$ 4.20

Free Math Sheets, Math Games and Math Help
MATH-SALAMANDERS.COM