Name Date

COUNTING QUARTERS SHEET 1

Count the quarters. Work out the amounts in dollars and cents.

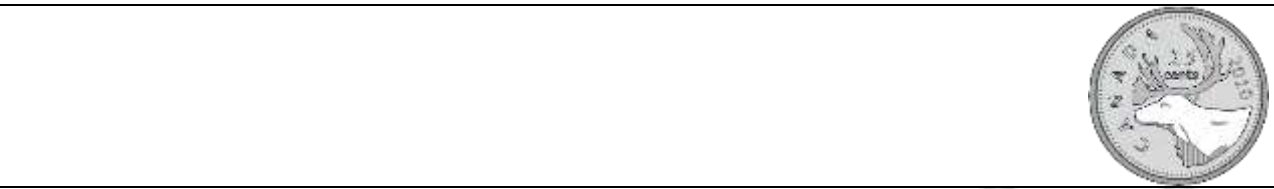	= _____¢
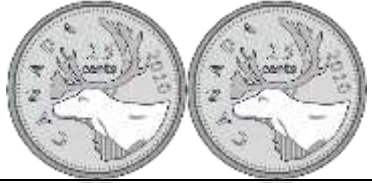	= _____¢
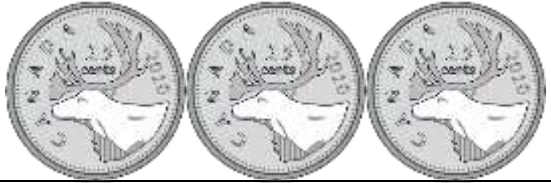	= _____¢
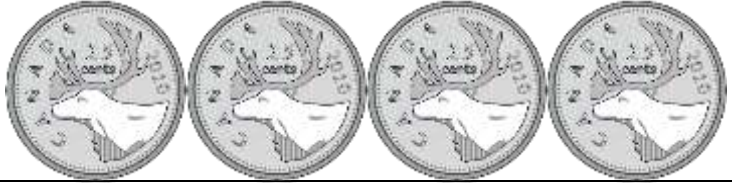	= $_____
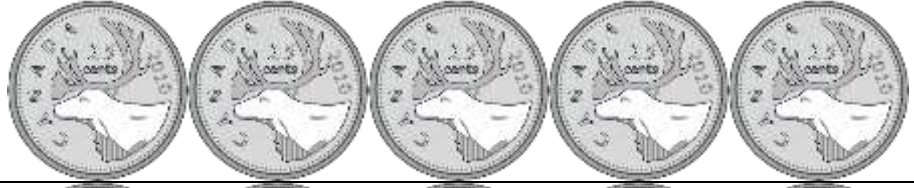	= $_____
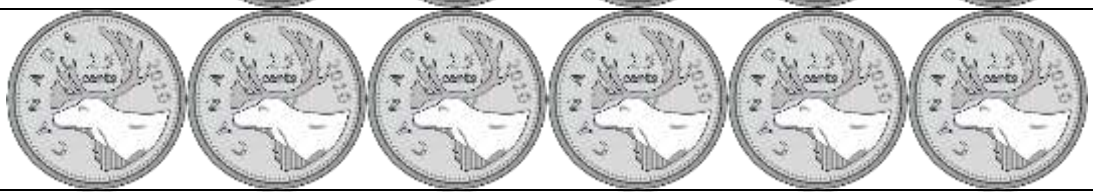	= $_____
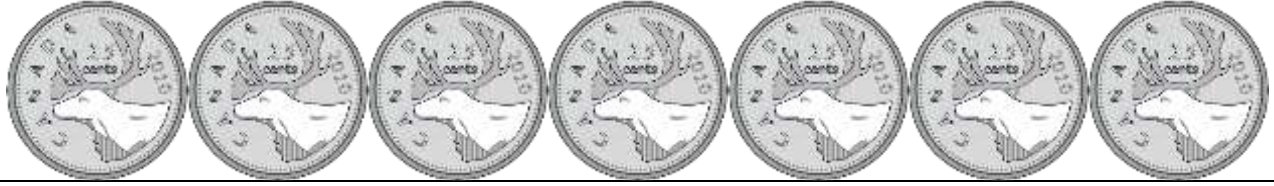	= $_____

Fill in the correct amounts

_____ quarters make 50¢ _____ quarters make $1

_____ quarters make $1.25 _____ quarters make 75¢

Free Math Sheets, Math Games and Math Help
MATH-SALAMANDERS.COM

Name Date

COUNTING QUARTERS SHEET 1 ANSWERS

Count the quarters. Work out the amounts in dollars and cents.

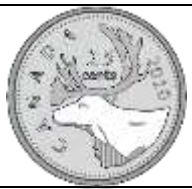	= 25¢
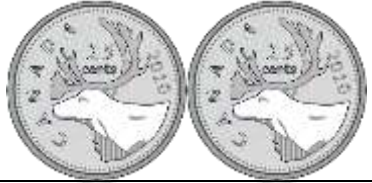	= 50¢
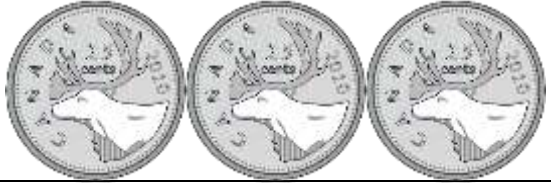	= 75¢
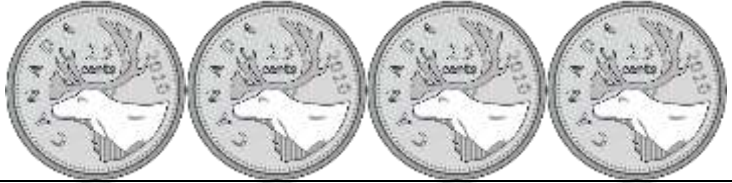	= $1
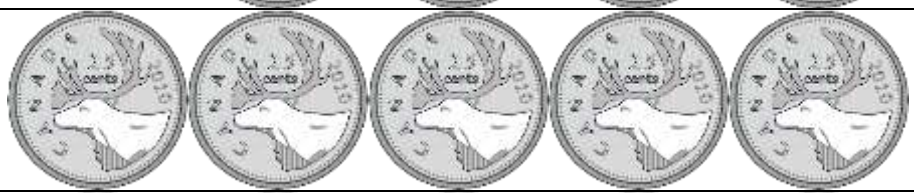	= $1.25
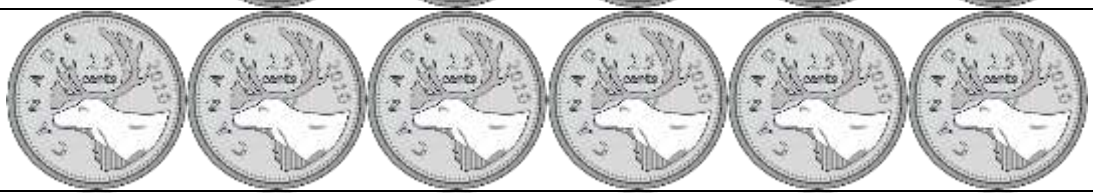	= $1.50
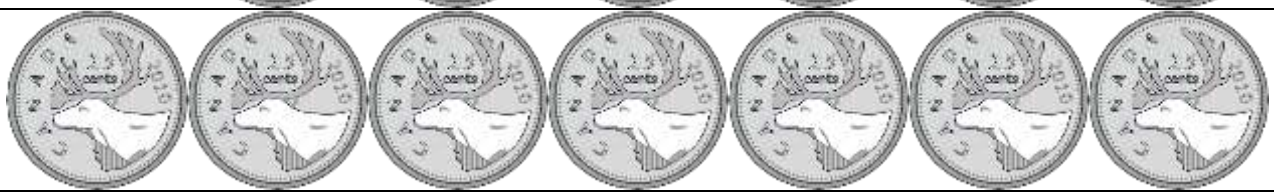	= $1.75

Fill in the correct amounts

2 quarters makes 50¢

4 quarters makes $1

5 quarters makes $1.25

3 quarters makes 75¢

Free Math Sheets, Math Games and Math Help
MATH-SALAMANDERS.COM