Name Date

IDENTIFY COINS SHEET 2

Color the coins using the table below, and then count them.

quarters red	dimes blue	nickels green	pennies orange
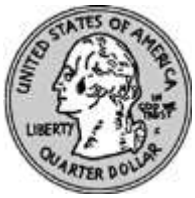	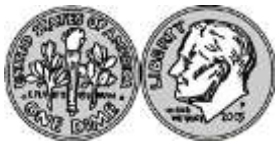	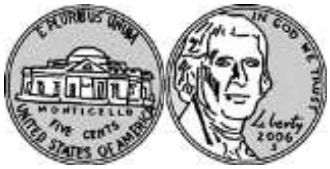	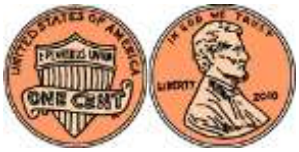
How many? _____	How many? _____	How many? _____	How many? _____

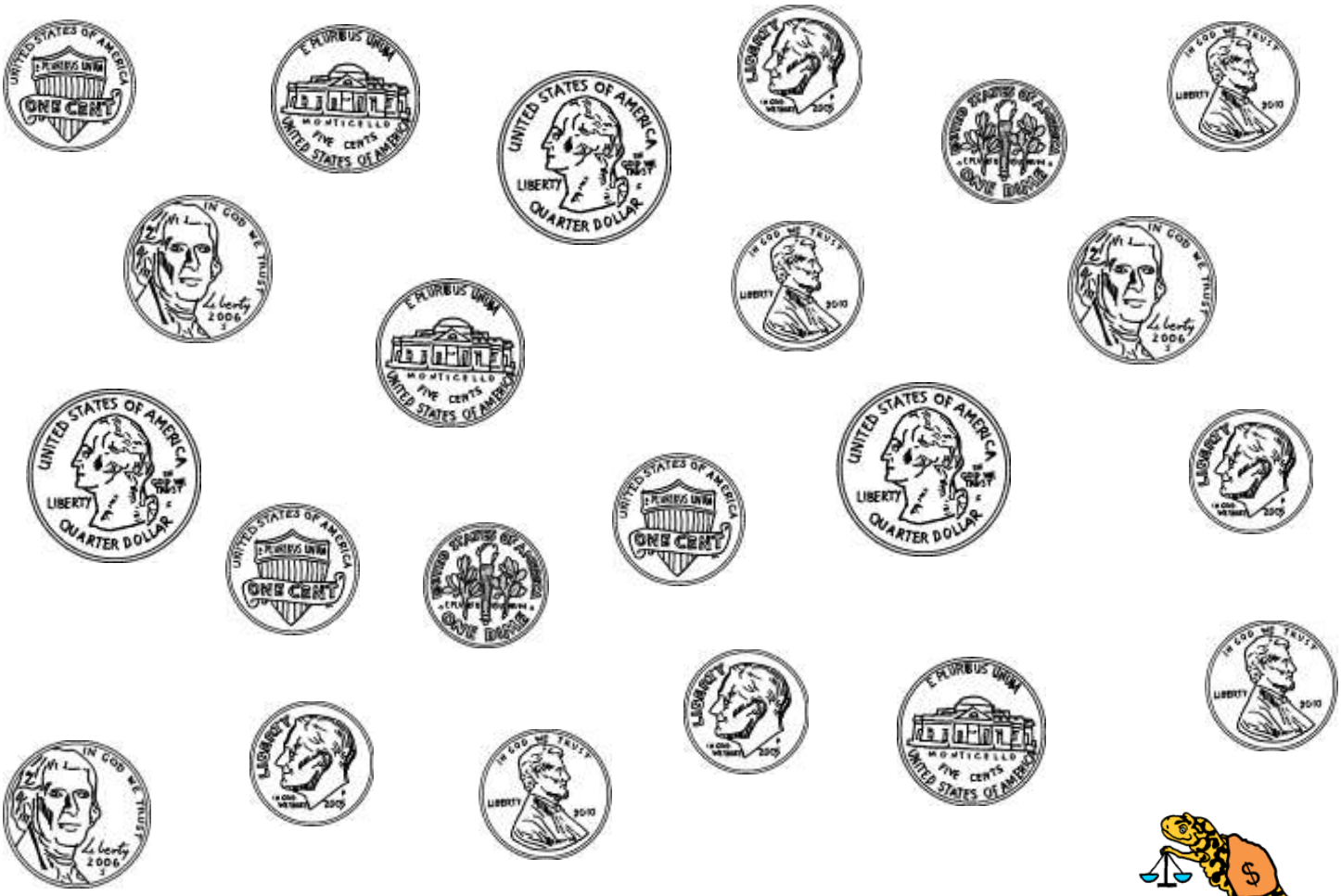

Free Math Sheets, Math Games and Math Help
MATH-SALAMANDERS.COM

Name Date

IDENTIFY COINS SHEET 2 ANSWERS

quarters red	dimes blue	nickels green	pennies orange
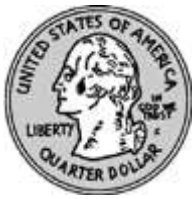	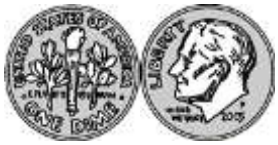	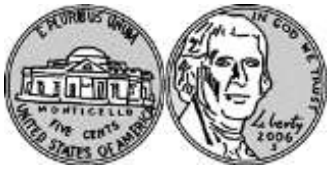	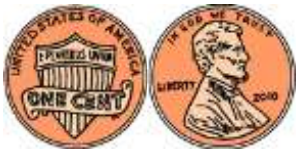
How many? 3	How many? 6	How many? 6	How many? 7

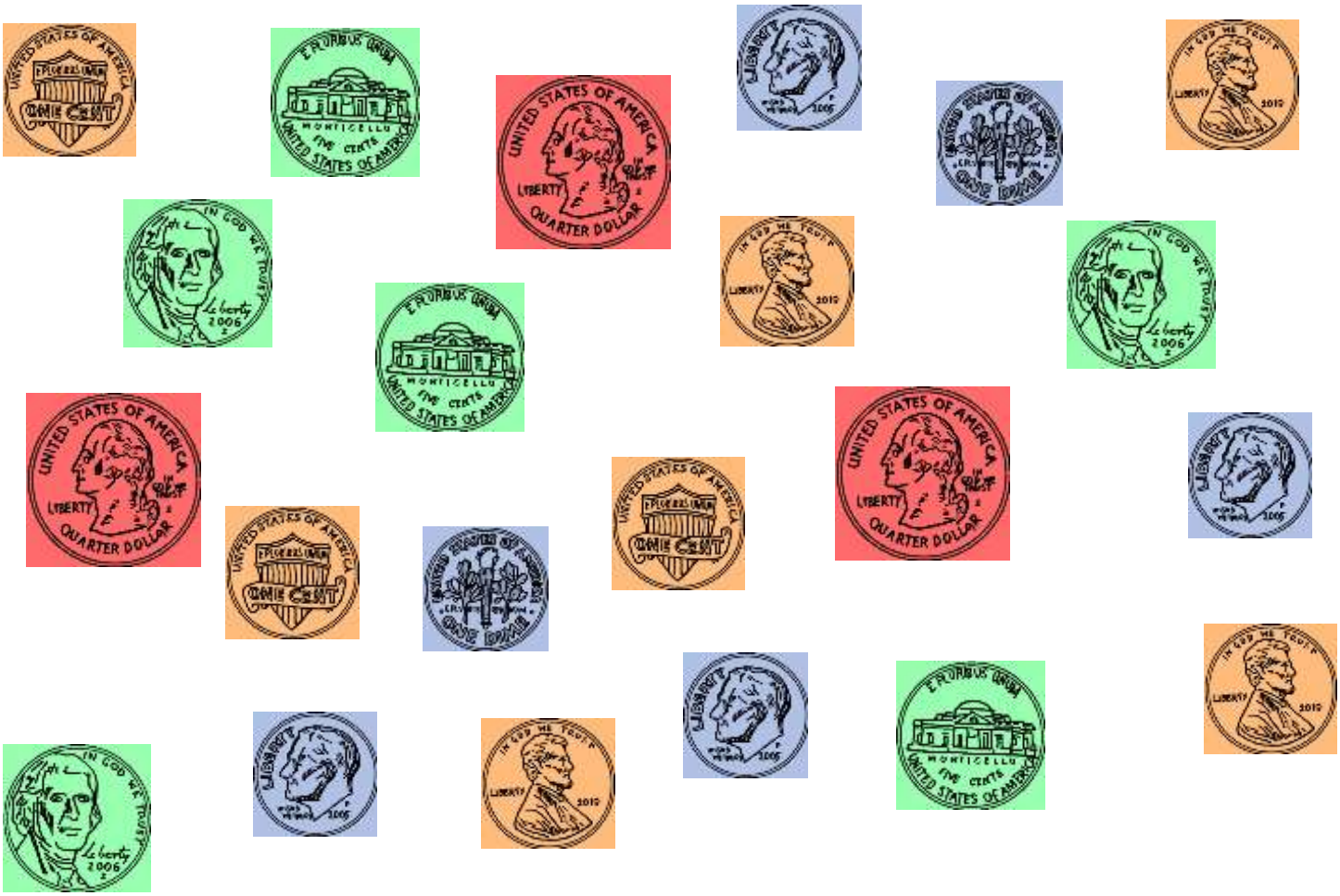

Free Math Sheets, Math Games and Math Help
MATH-SALAMANDERS.COM