Name Date

COUNTING MONEY TO £1 SHEET 3

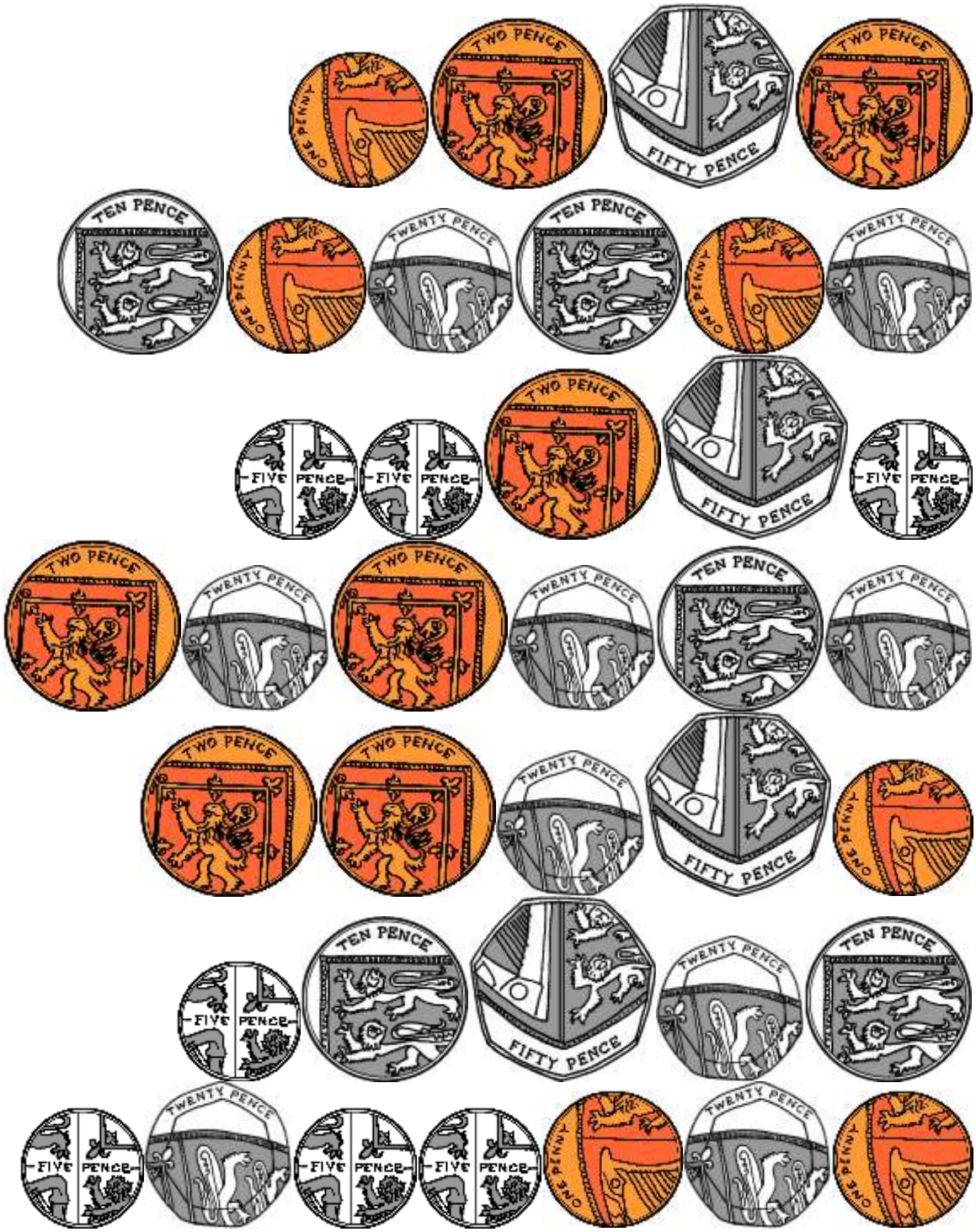

Count the money, and work out the total of all the coins!

____p

____p

____p

____p

____p

____p

____p

Free Math Sheets, Math Games and Math Help
MATH-SALAMANDERS.COM

Name Date

COUNTING MONEY TO £1 SHEET 3 ANSWERS

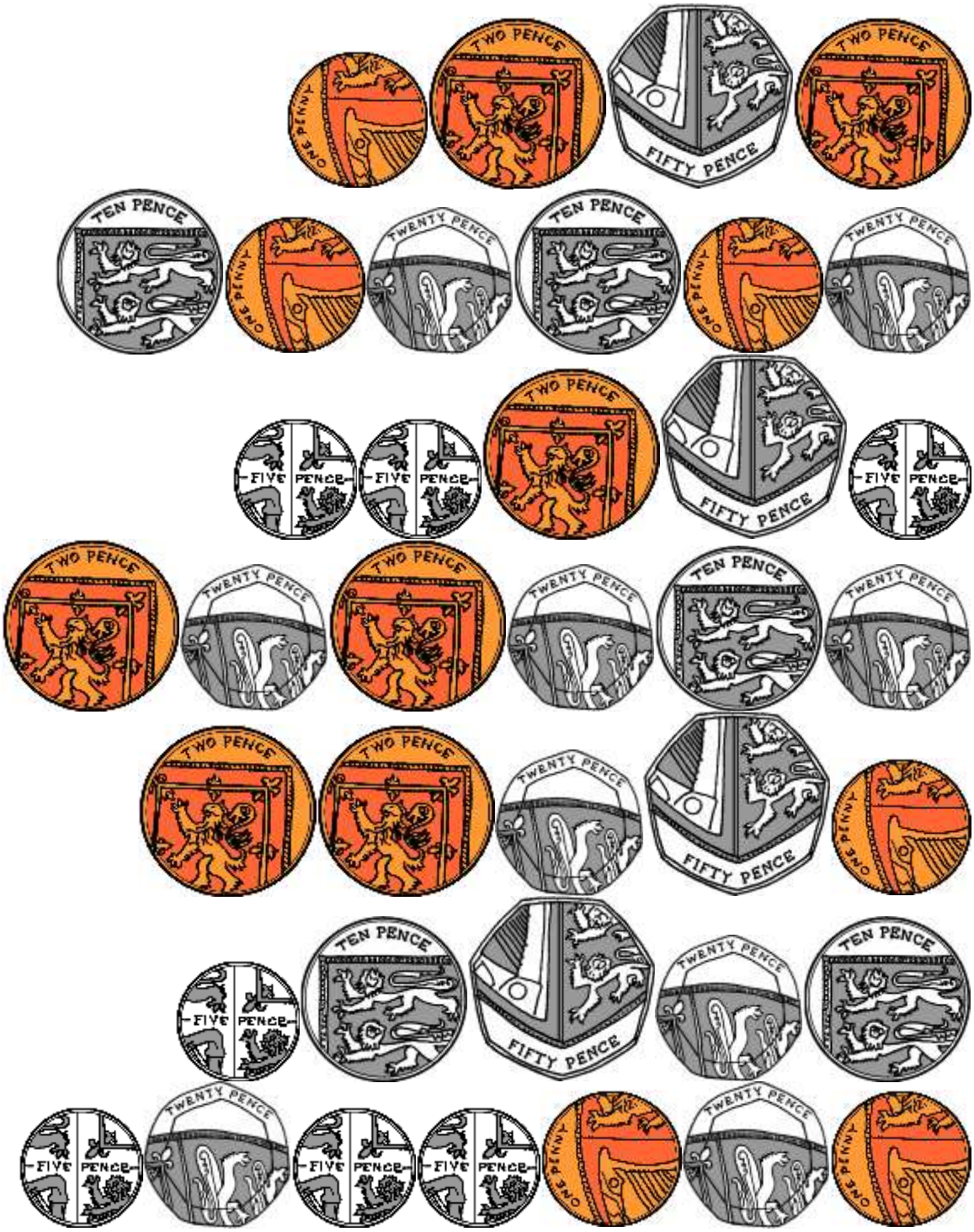

Free Math Sheets, Math Games and Math Help
MATH-SALAMANDERS.COM