Name Date

COUNT THE MONEY TO £5 SHEET 1

Write the total amount of money at the end of each row.

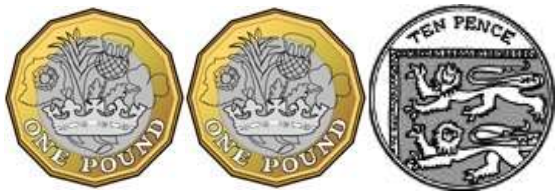	£2.10
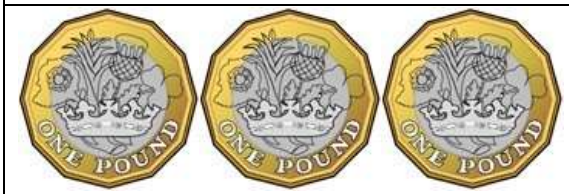	_____
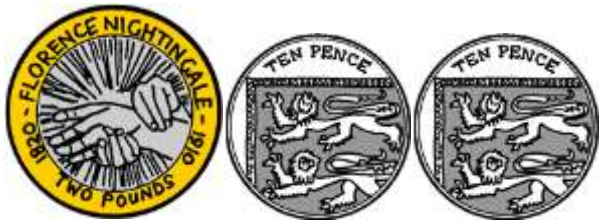	_____
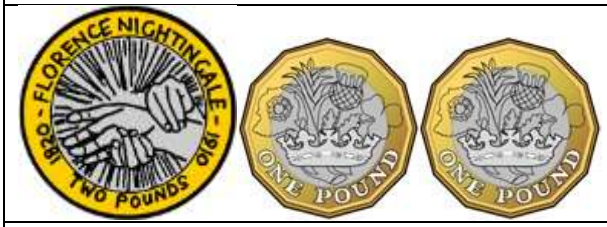	_____
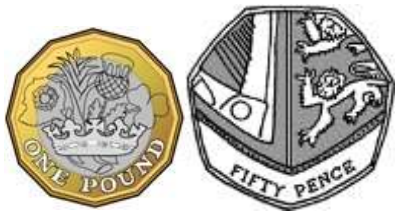	_____
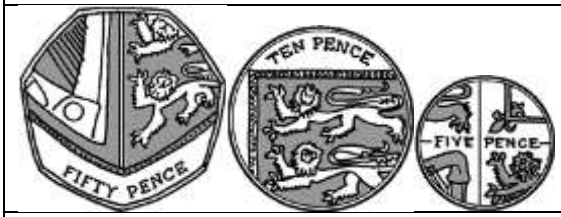	_____
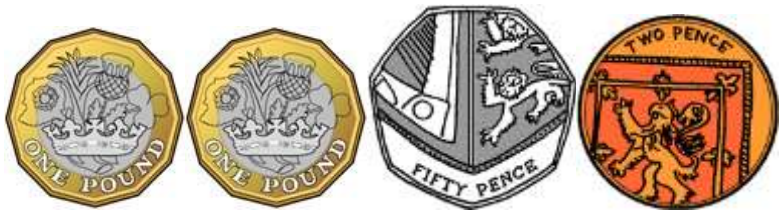	_____

Free Math sheets, Math games and Math help
MATH-SALAMANDERS.COM

Name Date

COUNT THE MONEY TO £5 SHEET 1 ANSWERS

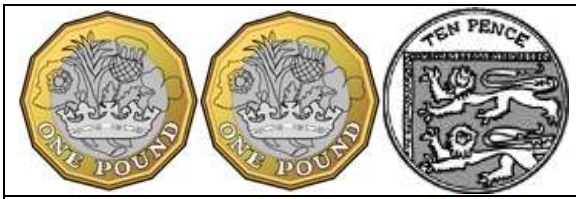	£2.10
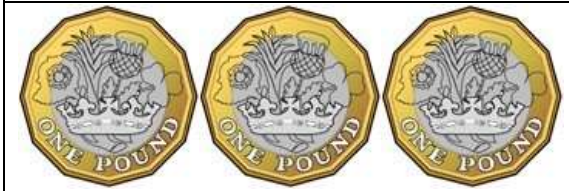	£3
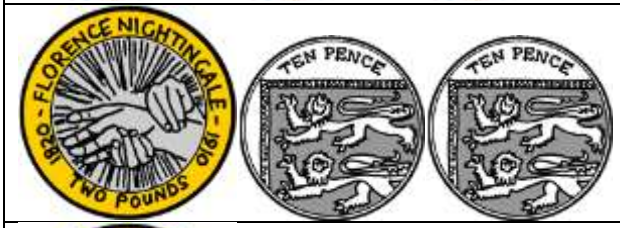	£2.20
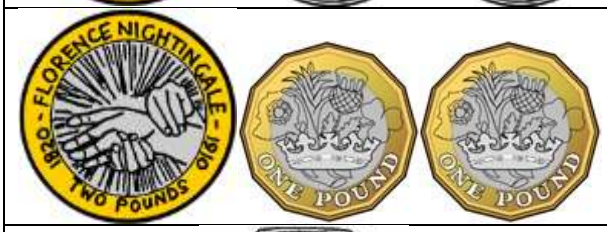	£4
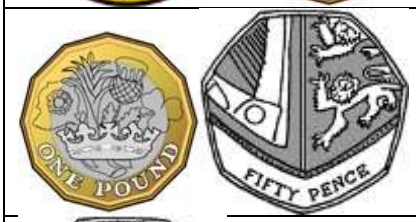	£1.50
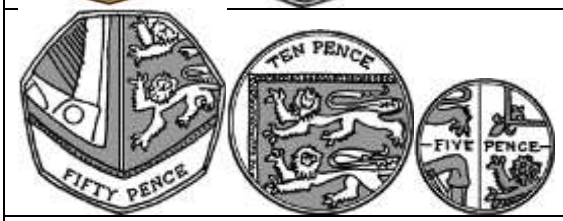	65p (or £0.65)
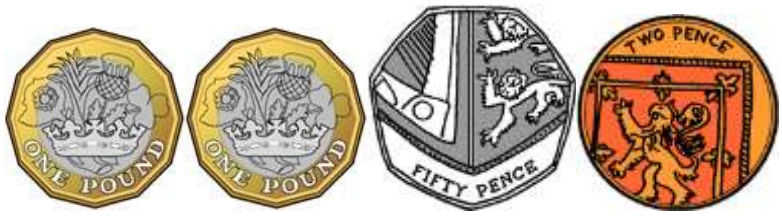	£2.52

Free Math sheets, Math games and Math help
MATH-SALAMANDERS.COM