Name Date

WHO HAS MOST? TO £5 SHEET 3

Find out how much money each Salamander has, and then work out who has the most money.

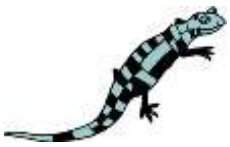 ***Frazer*** 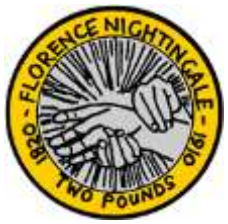 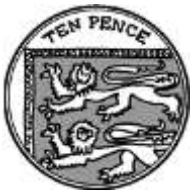 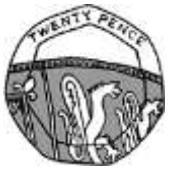 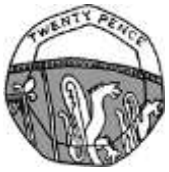 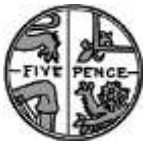 Amount _____	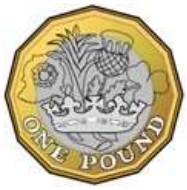 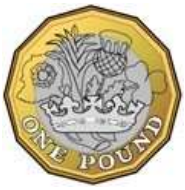 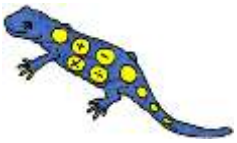 ***Quadra*** 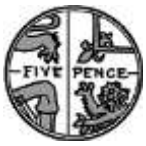 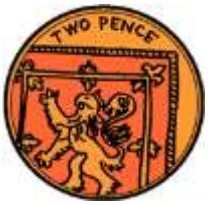 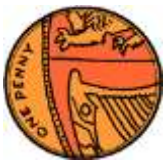 Amount _____
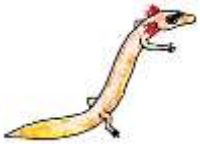 ***Captain*** 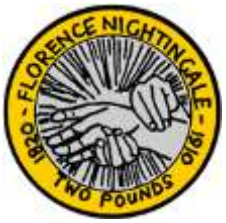 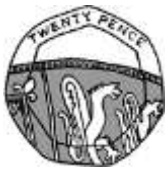 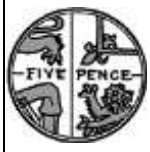 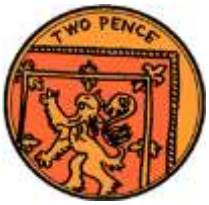 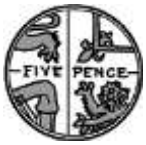 Amount _____	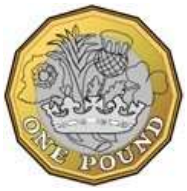 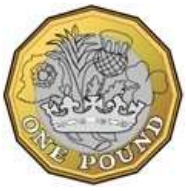 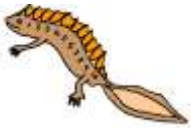 ***Newton*** 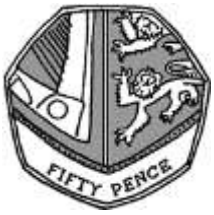 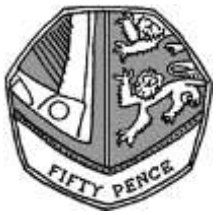 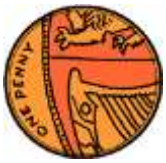 Amount _____

Who has the most money? _____

Name Date

WHO HAS MOST? TO £5 SHEET 3 ANSWERS

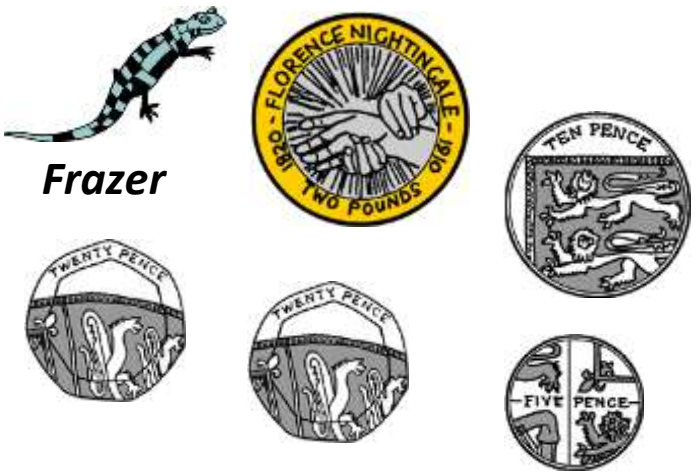

Amount £2.55

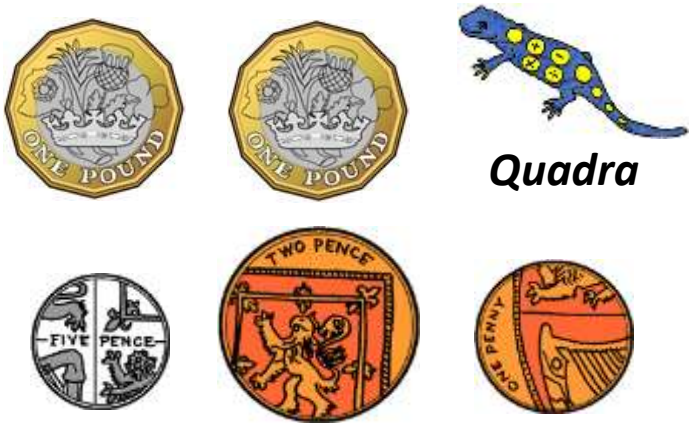

Amount £2.08

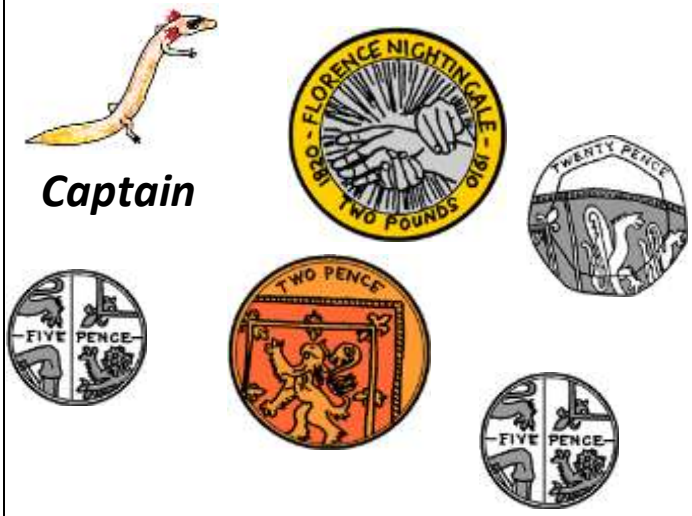

Amount £2.32

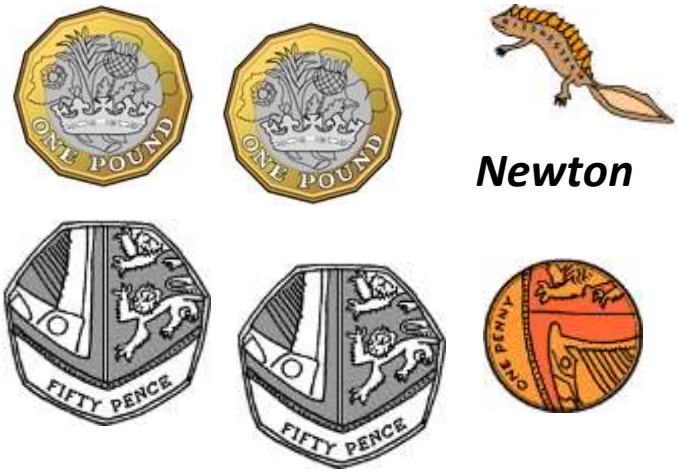

Amount £3.01

Who has the most money? **Newton**

Free Math sheets, Math games and Math help
MATH-SALAMANDERS.COM