Name Date

Tyger's Money Square Challenge 4:2

To complete this challenge, you need to use the following coins:

Coin	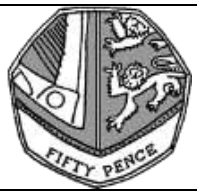	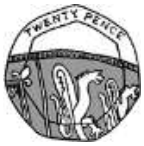	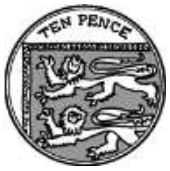	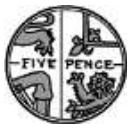
Number	4	4	4	4

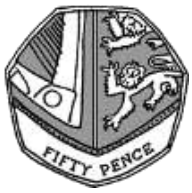				85p
				£1
				80p
				75p
£1.30	65p	60p	85p	

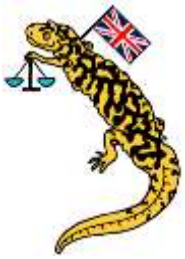

In each square you need to place a coin so that the total at the end of each row or column is correct. One coin has been placed for you.

Free Math sheets, Math games and Math help
MATH-SALAMANDERS.COM

Name Date

Tyger's Money Square Challenge 4:2 Answers

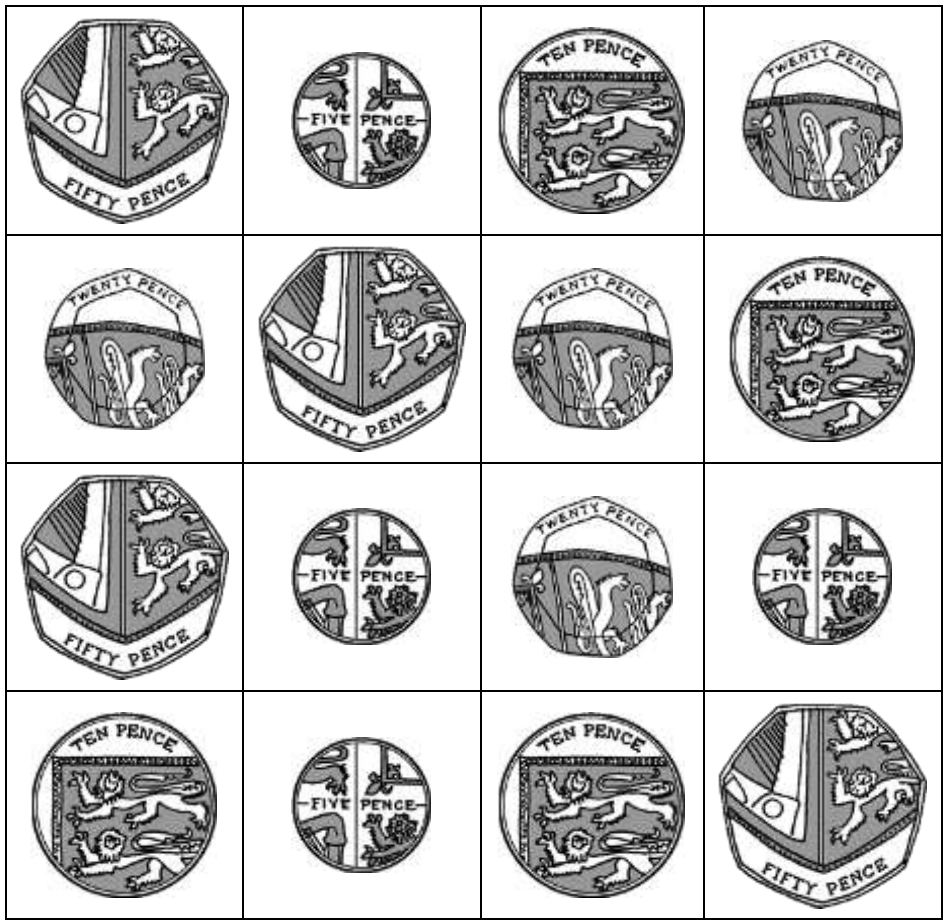

85p

£1

80p

75p

£1.30 65p 60p 85p