Name Date

WRITING THE NUMBER THIRTEEN

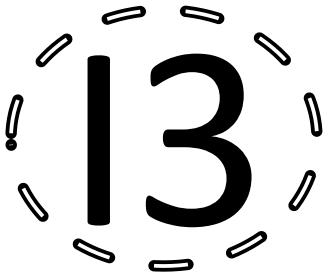

Trace the number 13.

Write the number 13 inside the dashes.

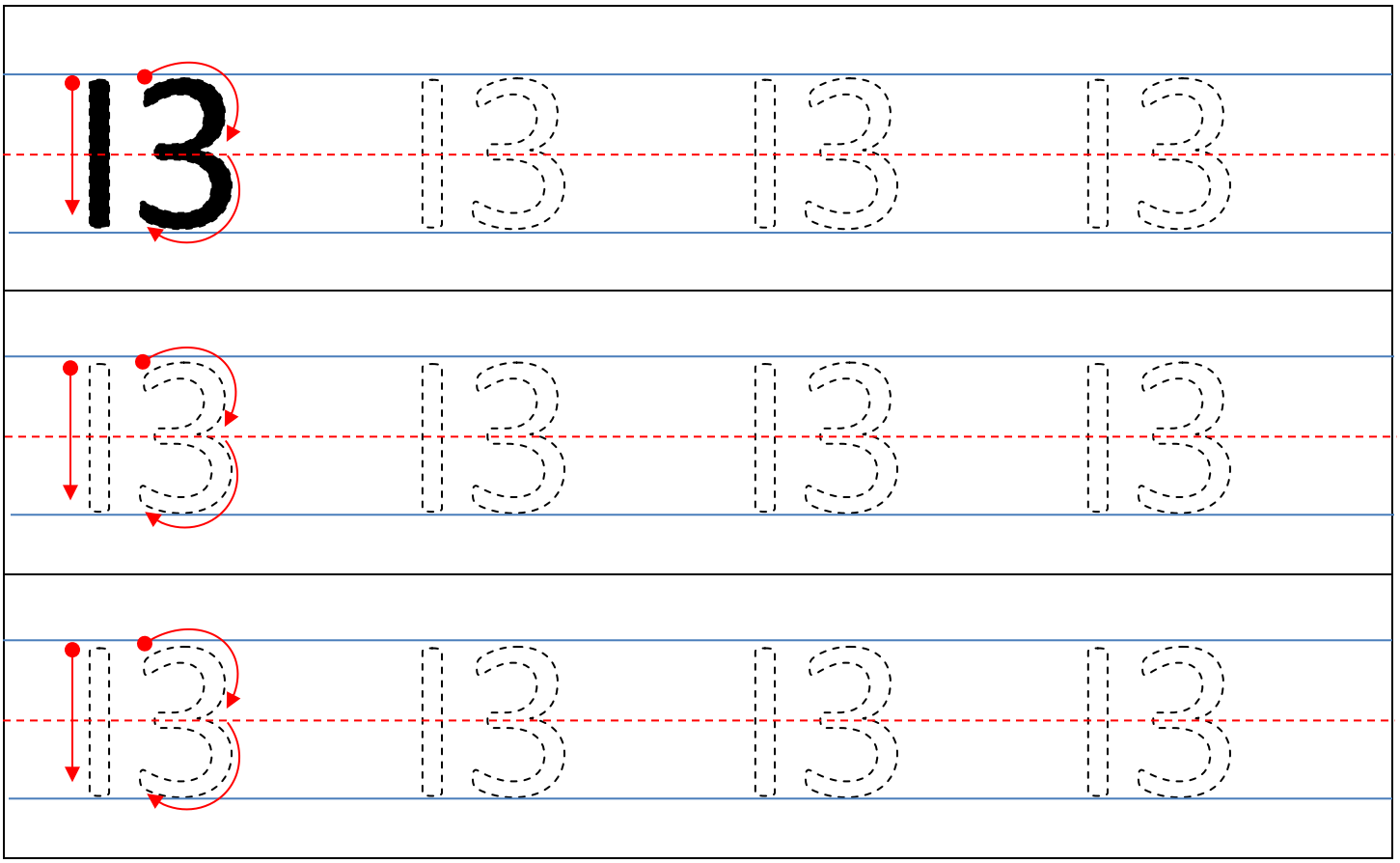

Shade in **thirteen** of the circles in the tens frames.

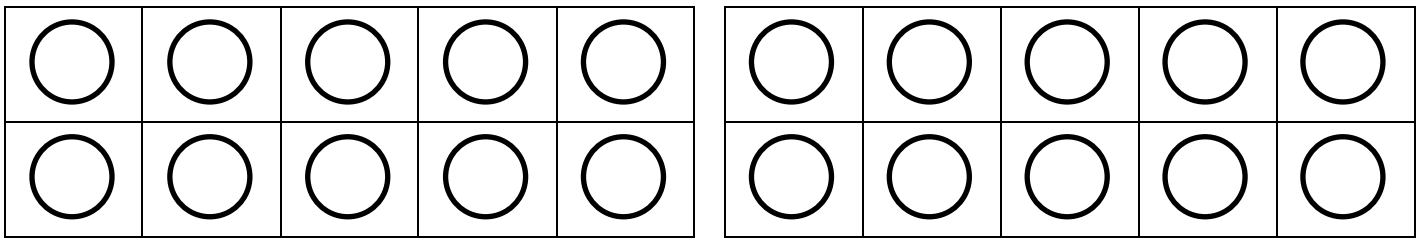

Free Math Sheets, Math Games and Math Help
MATH-SALAMANDERS.COM

Name Date

WRITING THE NUMBER THIRTEEN

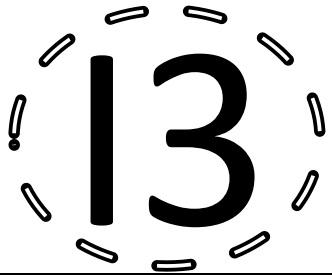

Trace the number 13.

Write the number 13.

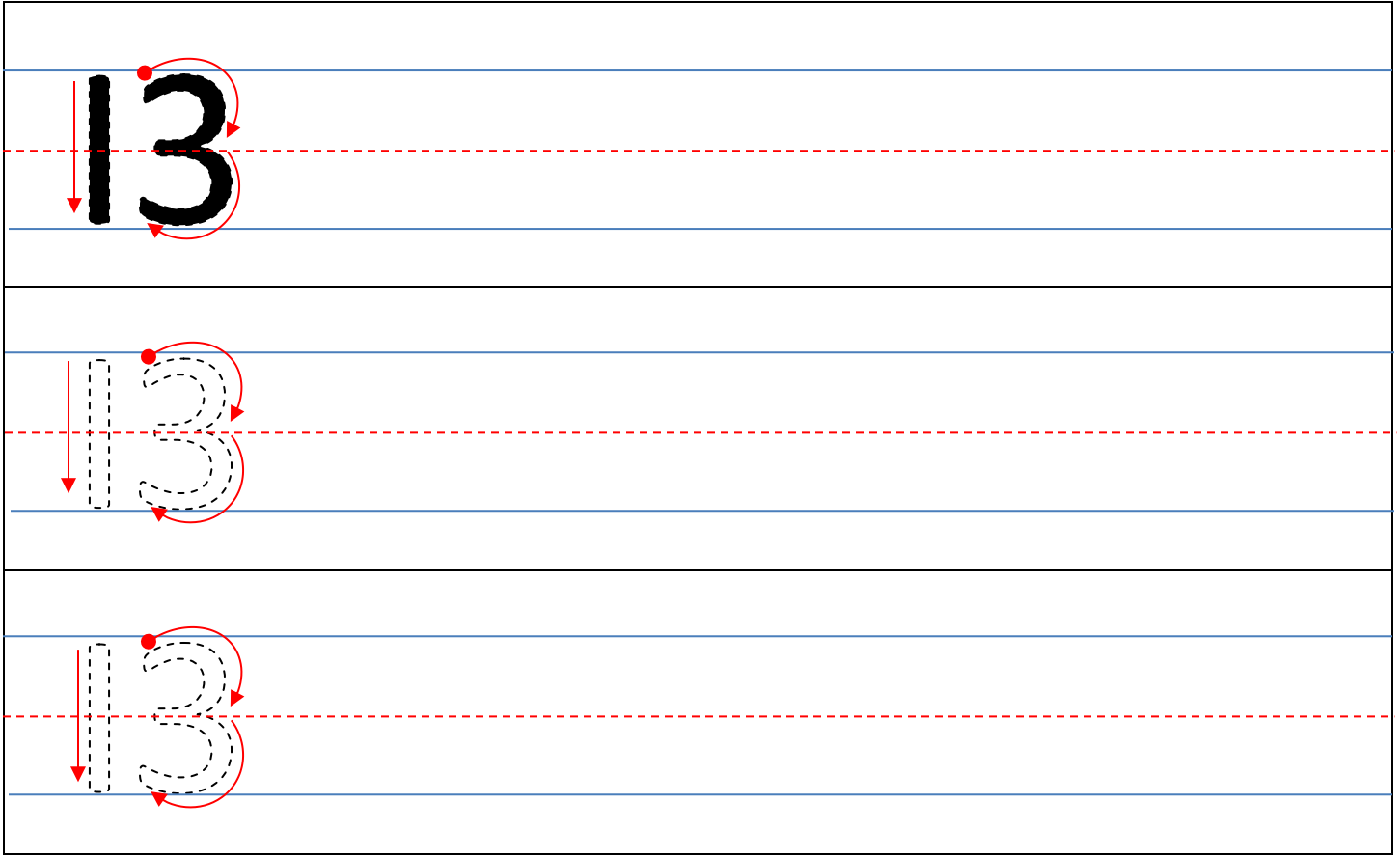

Shade in **thirteen** of the circles in the tens frames.

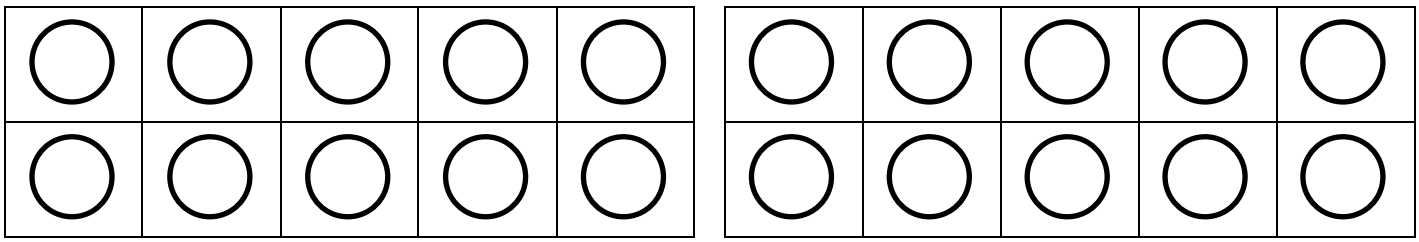

Free Math Sheets, Math Games and Math Help
MATH-SALAMANDERS.COM