Name Date

NUMBER BONDS TO 10 SHEET 3

Complete the tens frame to find the missing number to make 10.

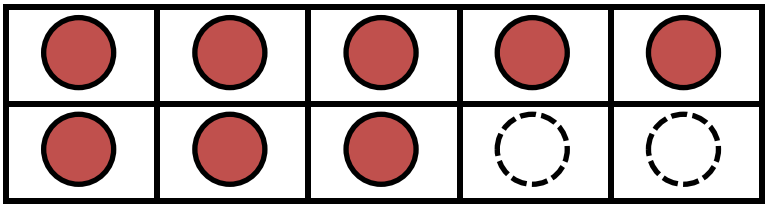

8 + 2 = 10

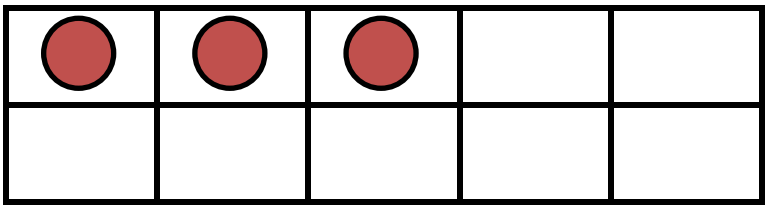

3 + ___ = 10

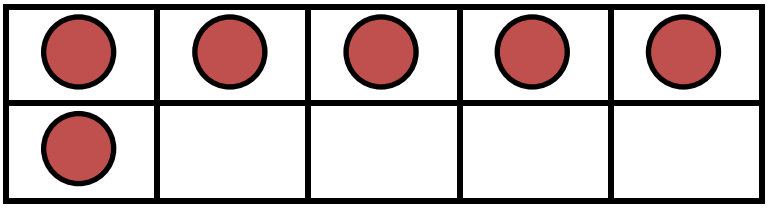

6 + ___ = 10

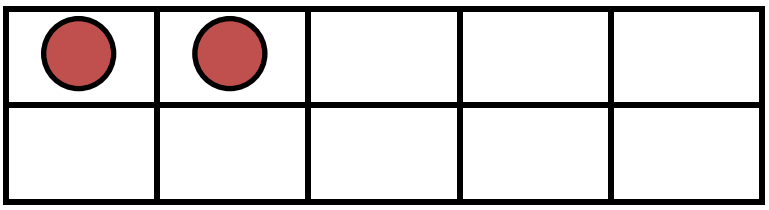

2 + ___ = 10

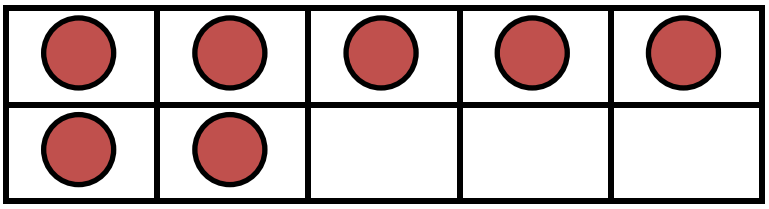

7 + ___ = 10

Free Math Sheets, Math Games and Math Help
MATH-SALAMANDERS.COM

Name Date

NUMBER BONDS TO 10 SHEET 3 ANSWERS

Complete the tens frame to find the missing number to make 10.

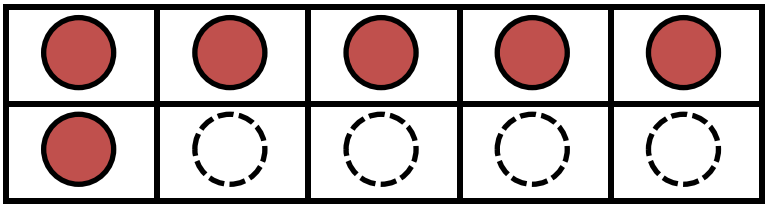

6 + 4 = 10

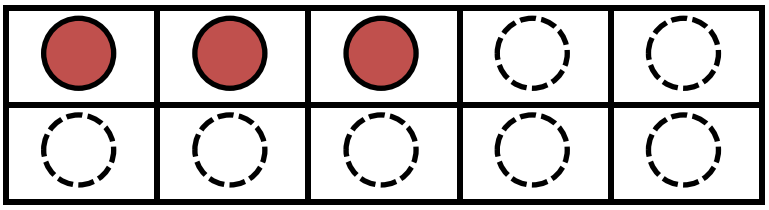

3 + 7 = 10

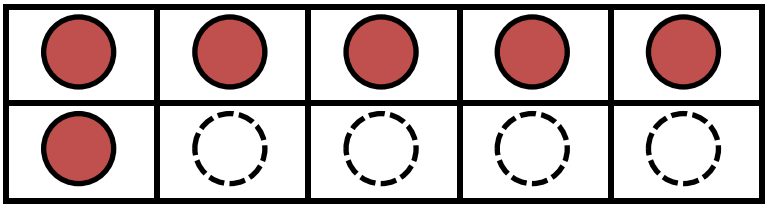

6 + 4 = 10

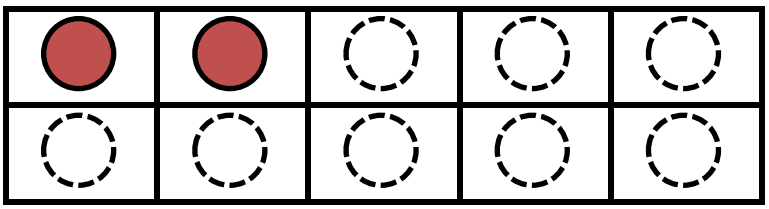

2 + 8 = 10

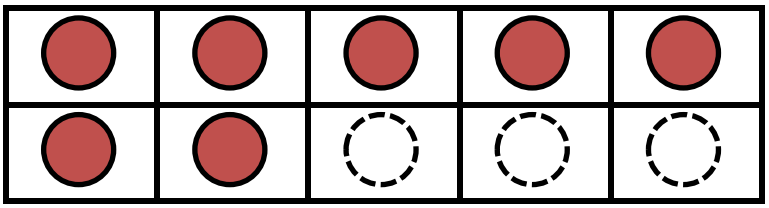

7 + 3 = 10

Free Math Sheets, Math Games and Math Help
MATH-SALAMANDERS.COM