Name Date

WHO HAS LEAST? SHEET 1

1)

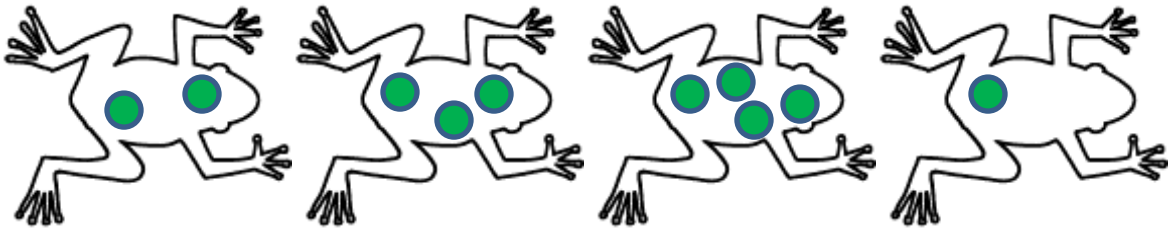

Shade the frog with the **least** spots blue.

2) Circle the **smallest** number.

3 4 2 1

3)

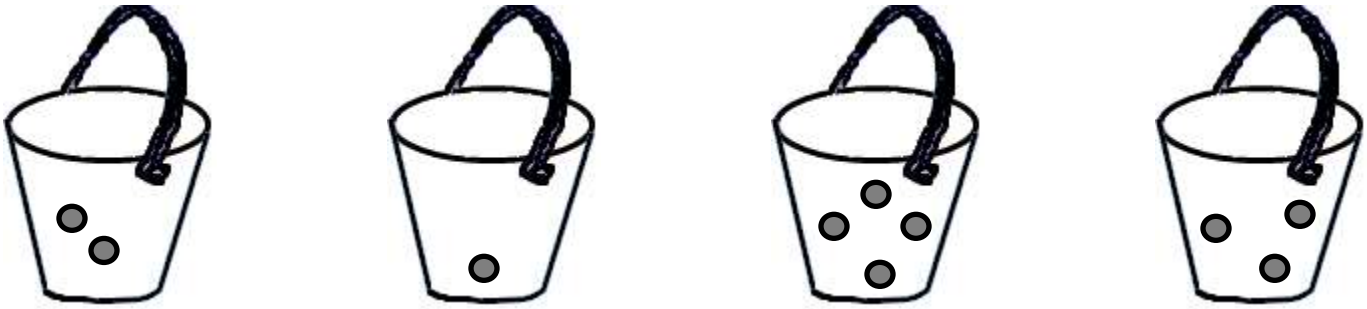

Circle the bucket with the **least** holes.

4)

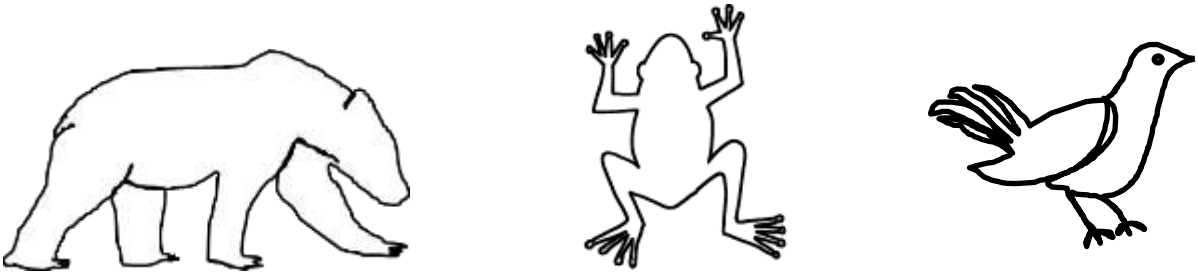

Shade the animal with the **least** legs yellow.

Free Math Sheets, Math Games and Math Help
MATH-SALAMANDERS.COM

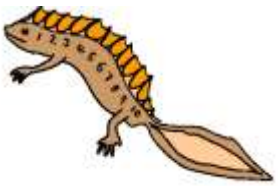

Name Date

WHO HAS LEAST? SHEET 1 ANSWERS

1)

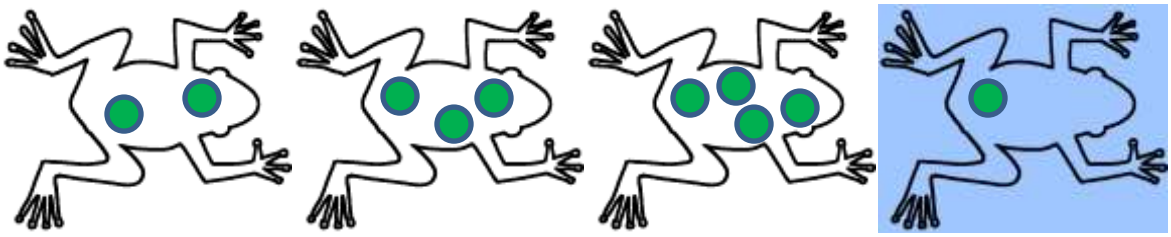

Shade the frog with the **least** spots blue.

2) Circle the **smallest** number.

3 4 2 1

3)

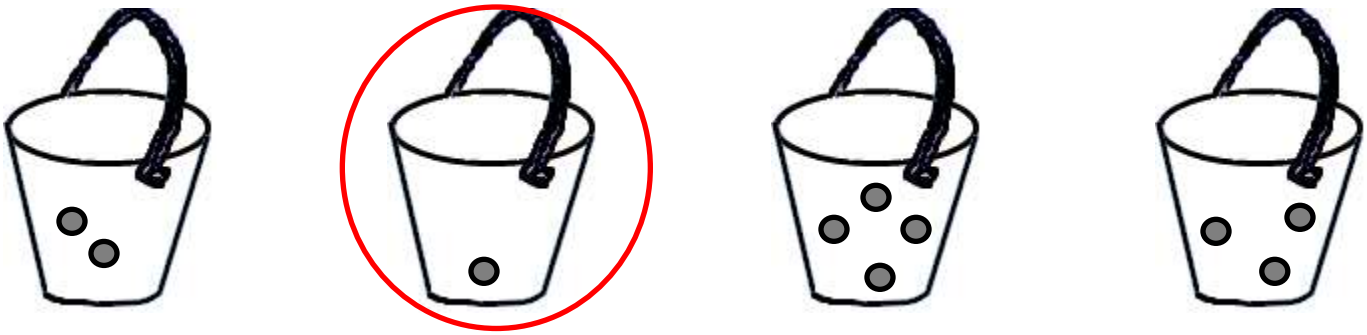

Circle the bucket with the **least** holes.

4)

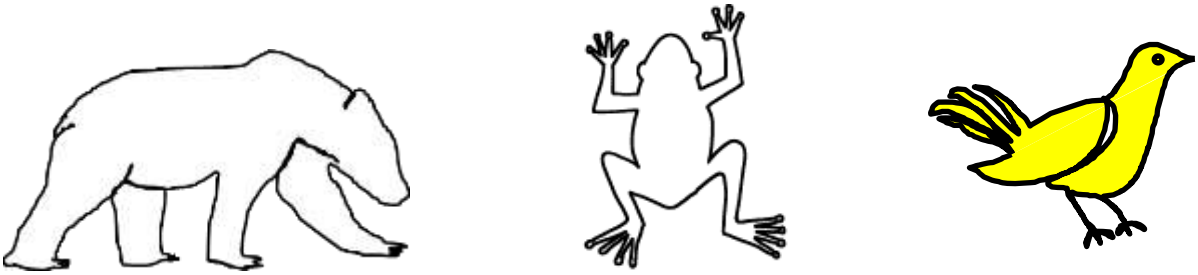

Shade the animal with the **least** legs yellow.