Name Date

WHO HAS LEAST? SHEET 2

1)

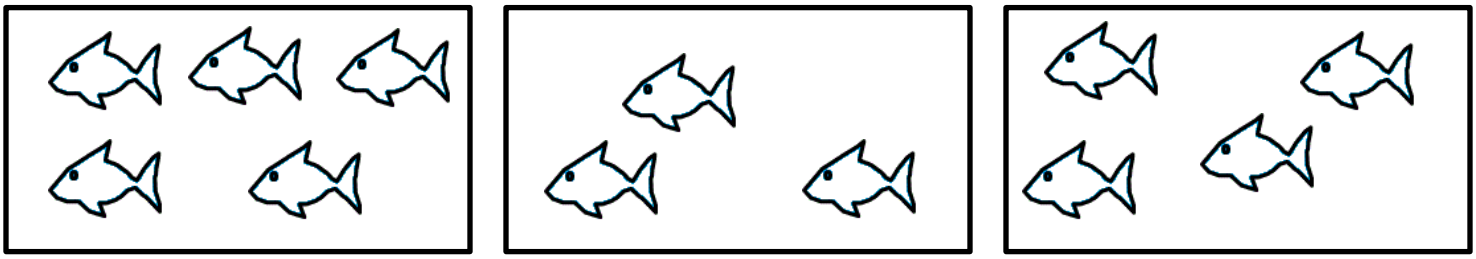

Shade the tank with the **least** fish blue.

2) Circle the **smallest** number.

3 5 2 4

3)

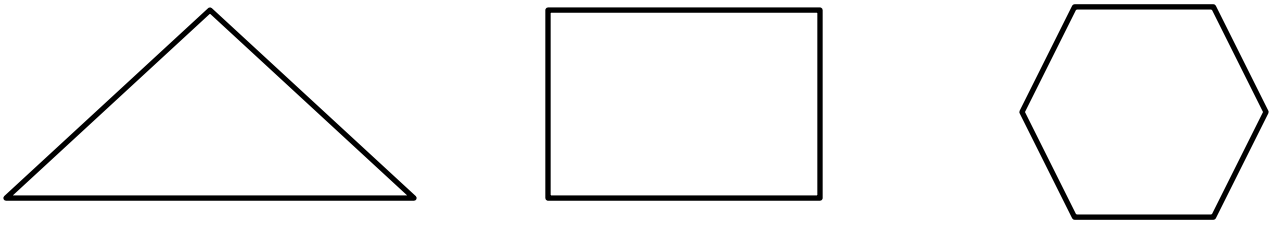

Shade the shape with the **least** sides yellow.

4)

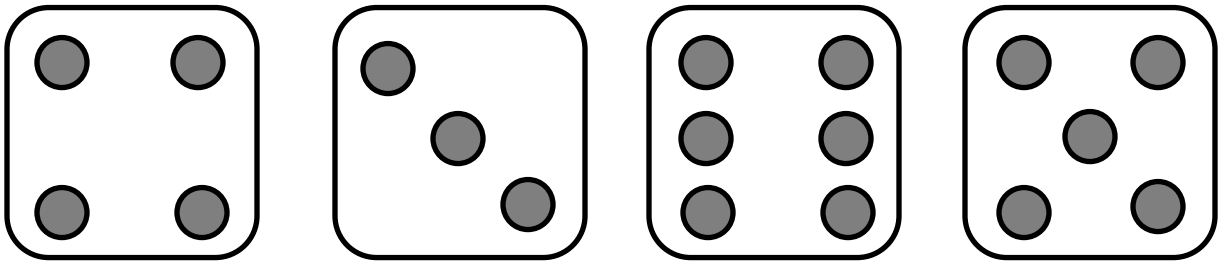

Shade the dice with the **smallest** number red.

Free Math Sheets, Math Games and Math Help
MATH-SALAMANDERS.COM

Name Date

WHO HAS LEAST? SHEET 2 ANSWERS

1)

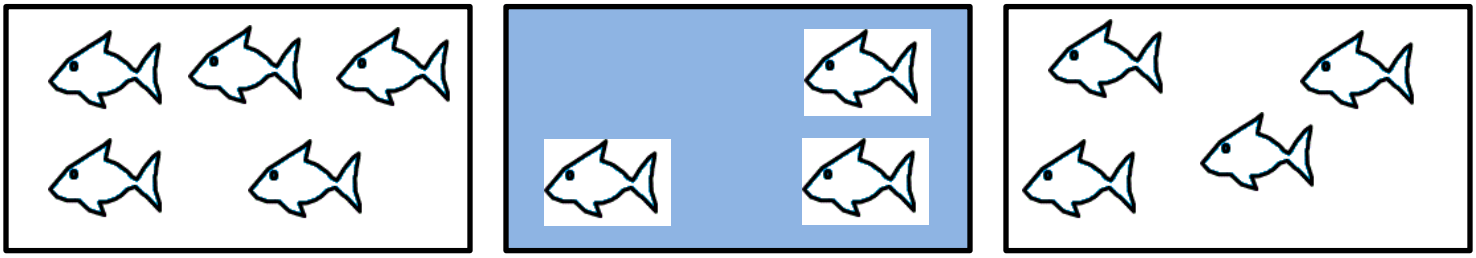

Shade the tank with the **least** fish blue.

2) Circle the **smallest** number.

3 5 2 4

3)

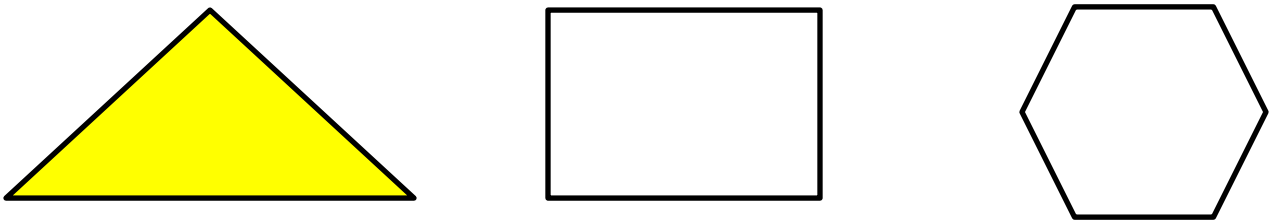

Shade the shape with the **least** sides yellow.

4)

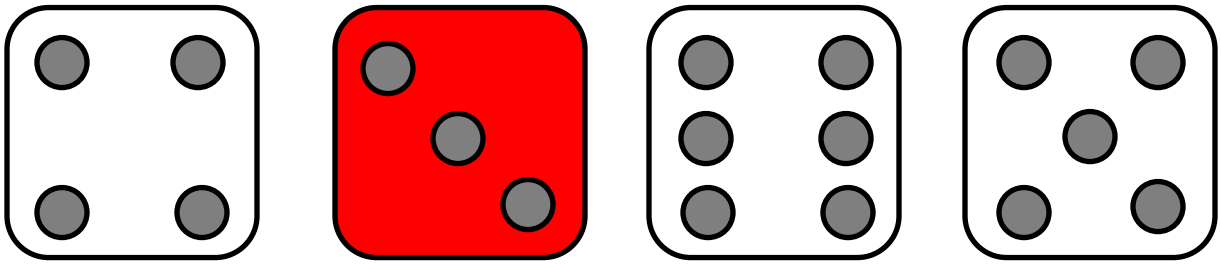

Shade the dice with the **smallest** number red.

Free Math Sheets, Math Games and Math Help
MATH-SALAMANDERS.COM